ESCOLA: _____

NOME:_____ DATA:___/___/___

DIVISÃO

REPARTA EM PARTES IGUAIS. CLIQUE E ARRASTE.

8 CENOURAS PARA 2 COELHOS.

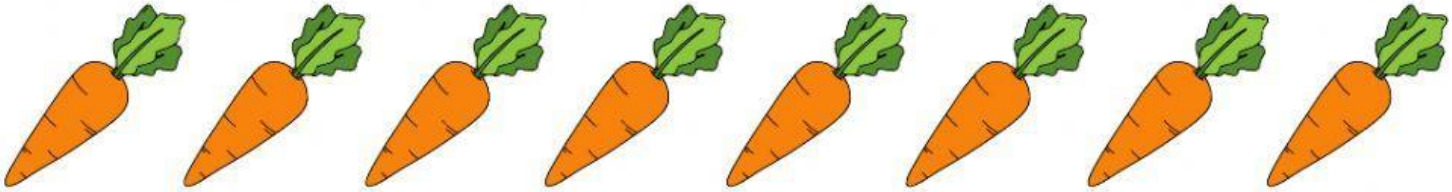

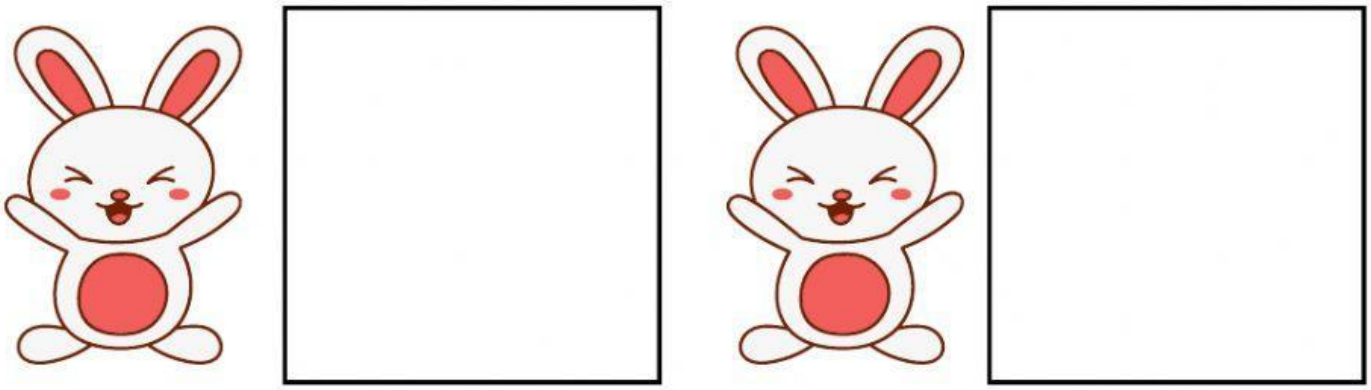

CADA COELHO FICOU COM _____ CENOURAS.

6 PEIXES EM 2 AQUÁRIOS.

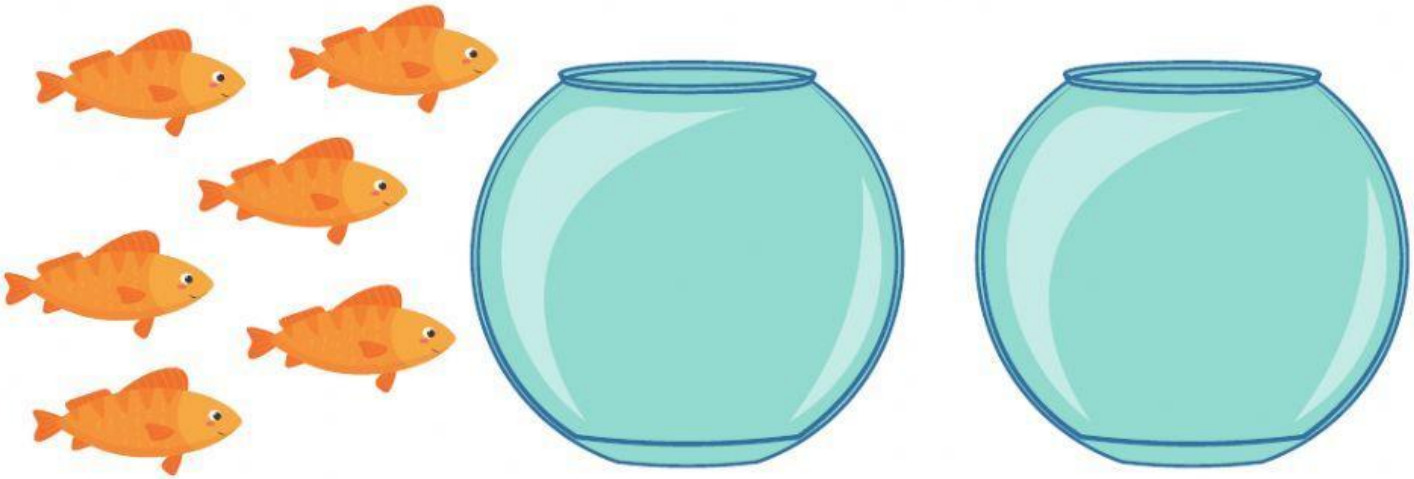

CADA AQUÁRIO FICOU COM _____ PEIXES.

LIVEWORKSHEETS

9 MAÇÃS EM 3 CESTAS.

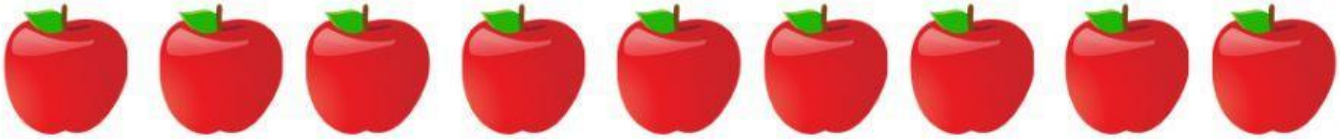

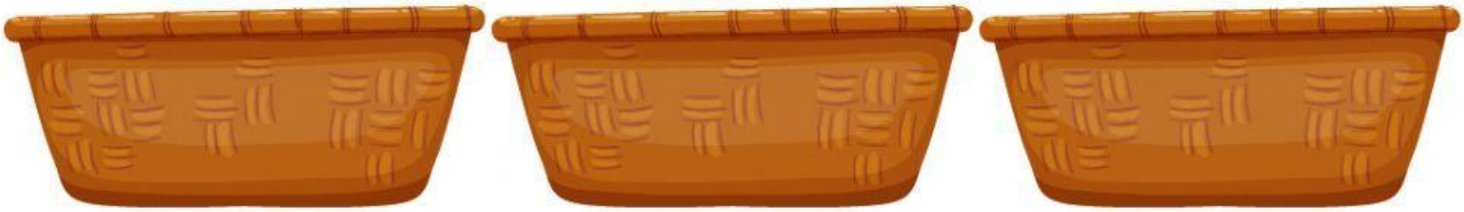

CADA CESTA FICOU COM _____ MAÇÃS.

12 BRIGADEIROS EM 4 BANDEJAS

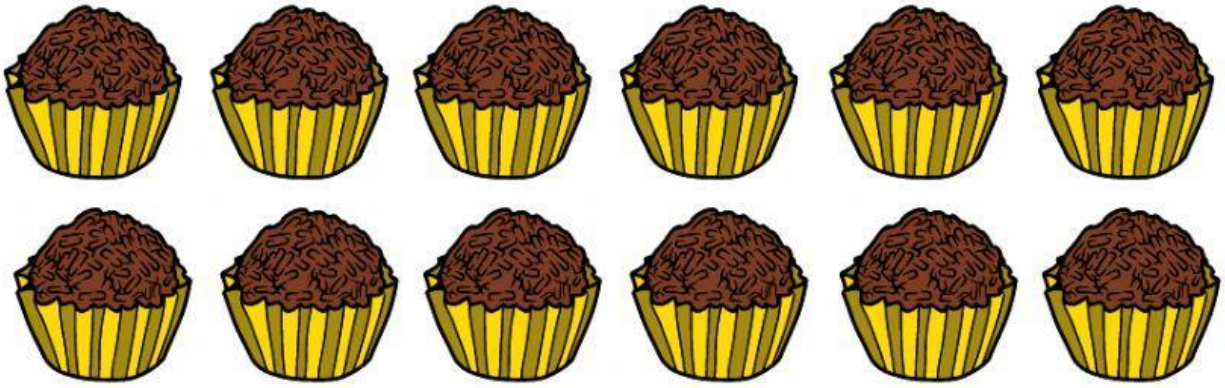

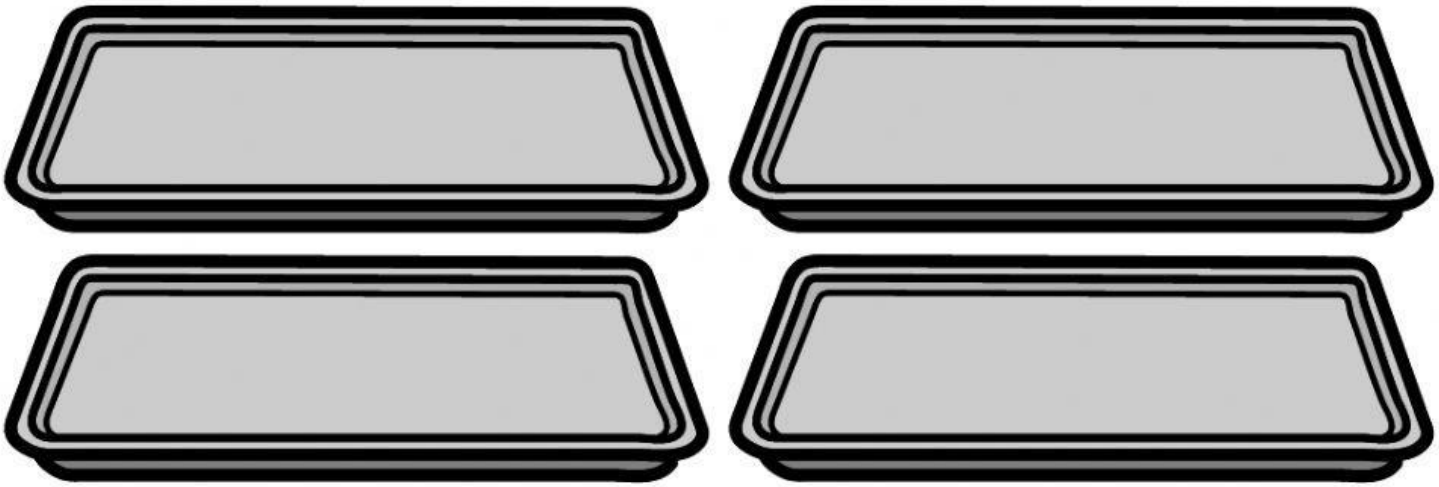

CADA BANDEJA FICOU COM _____ BRIGADEIROS.

LIVEWORKSHEETS