Karachi Public School

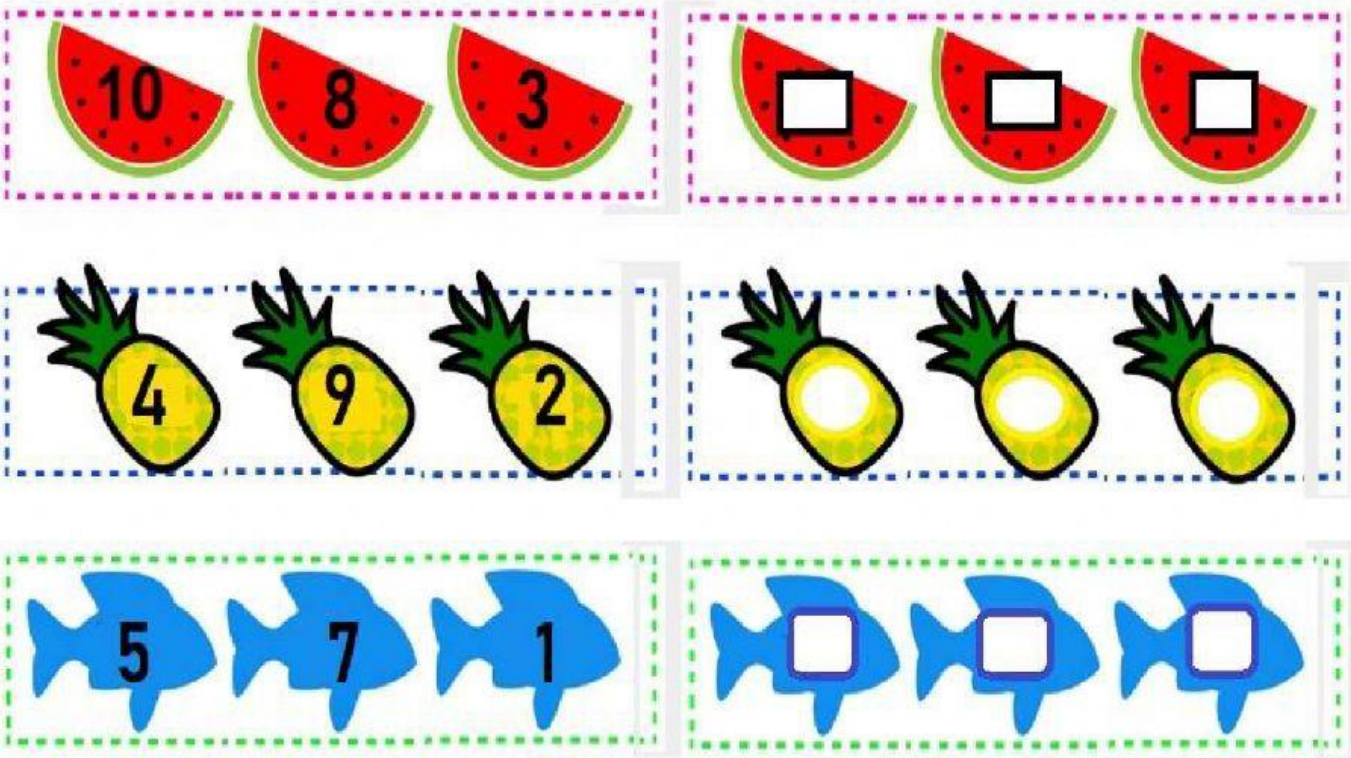

Q) Arrange the numbers from greatest to smallest.

LIVEWORKSHEETS