Find the Area of Triangle and Rectangle

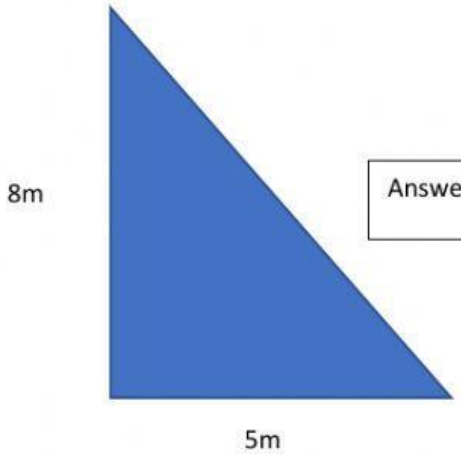

Area of triangle = $\frac{1}{2} * base * height$

Area of rectangle = $length * width$

Answer:

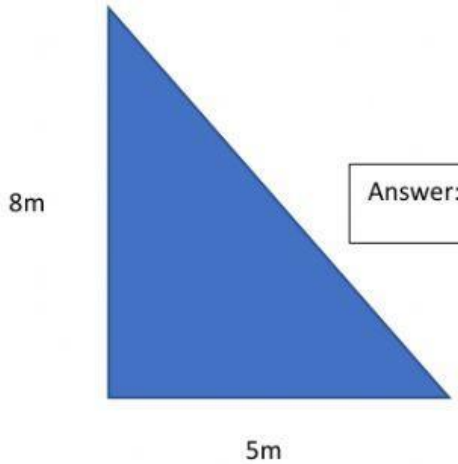

Answer:

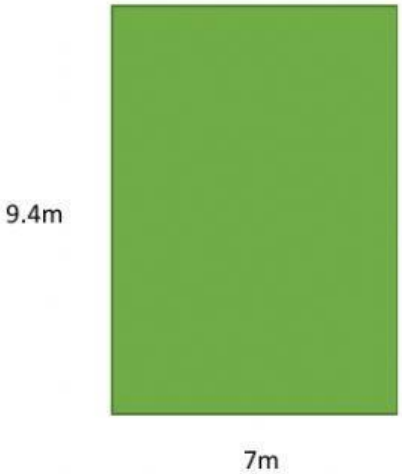

Answer:

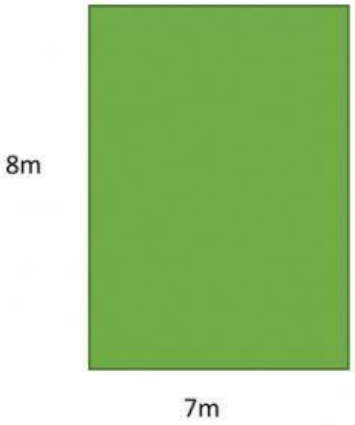

Answer:

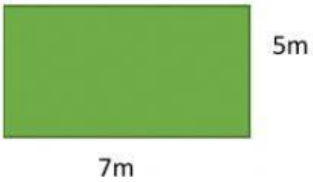

Answer:

What is the total area of the 3 rectangles and 2 triangles?

Answer:

LIVEWORKSHEETS