Mathematics – Time

Write the time on the clocks below in words and digital form.

Analogue	Words	Digital
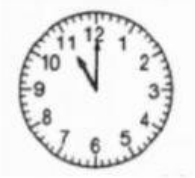	eleven o' clock	11:00
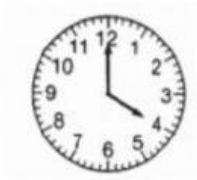		
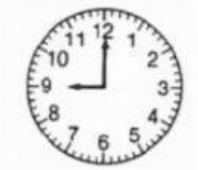		9:00
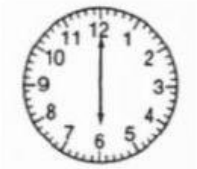		
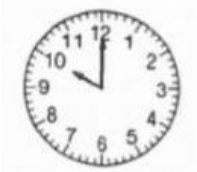		
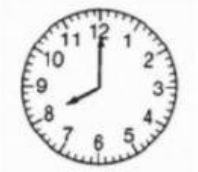	eight o' clock	
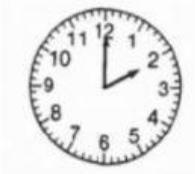		

LIVEWORKSHEETS