Cambridge Assessment International Education
Cambridge International School

Cambridge Primary Programme

CAMBRIDGE PRIMARY MATHEMATICS 1

REVISION 3

Name: _____ **Date:**_____ **Class:** _____

Part 1. Read, choose and write.

1.

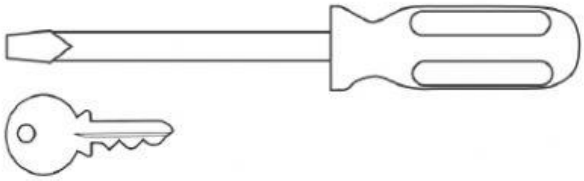

The key is _____ than the screwdriver.

heavier lighter

2. The baby is _____ than the pizza part.

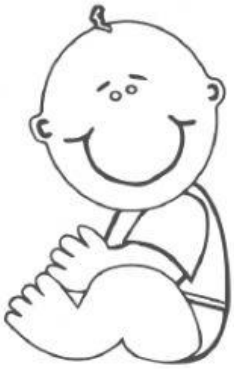

heavier lighter

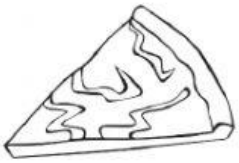

3. The feather is _____ than the ice-cream.

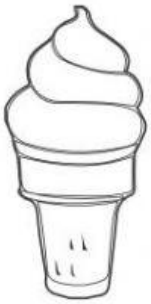

heavier lighter

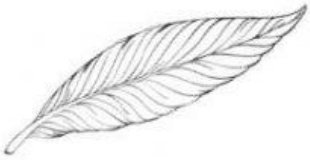

4. The car is _____ than the balloons.

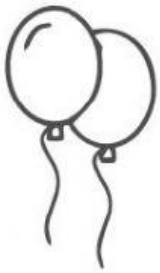

heavier lighter

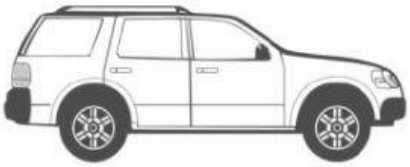

LIVEWORKSHEETS

Part 4.

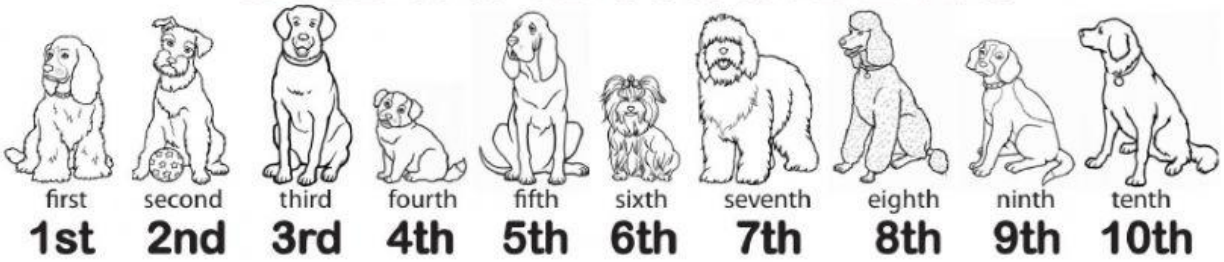

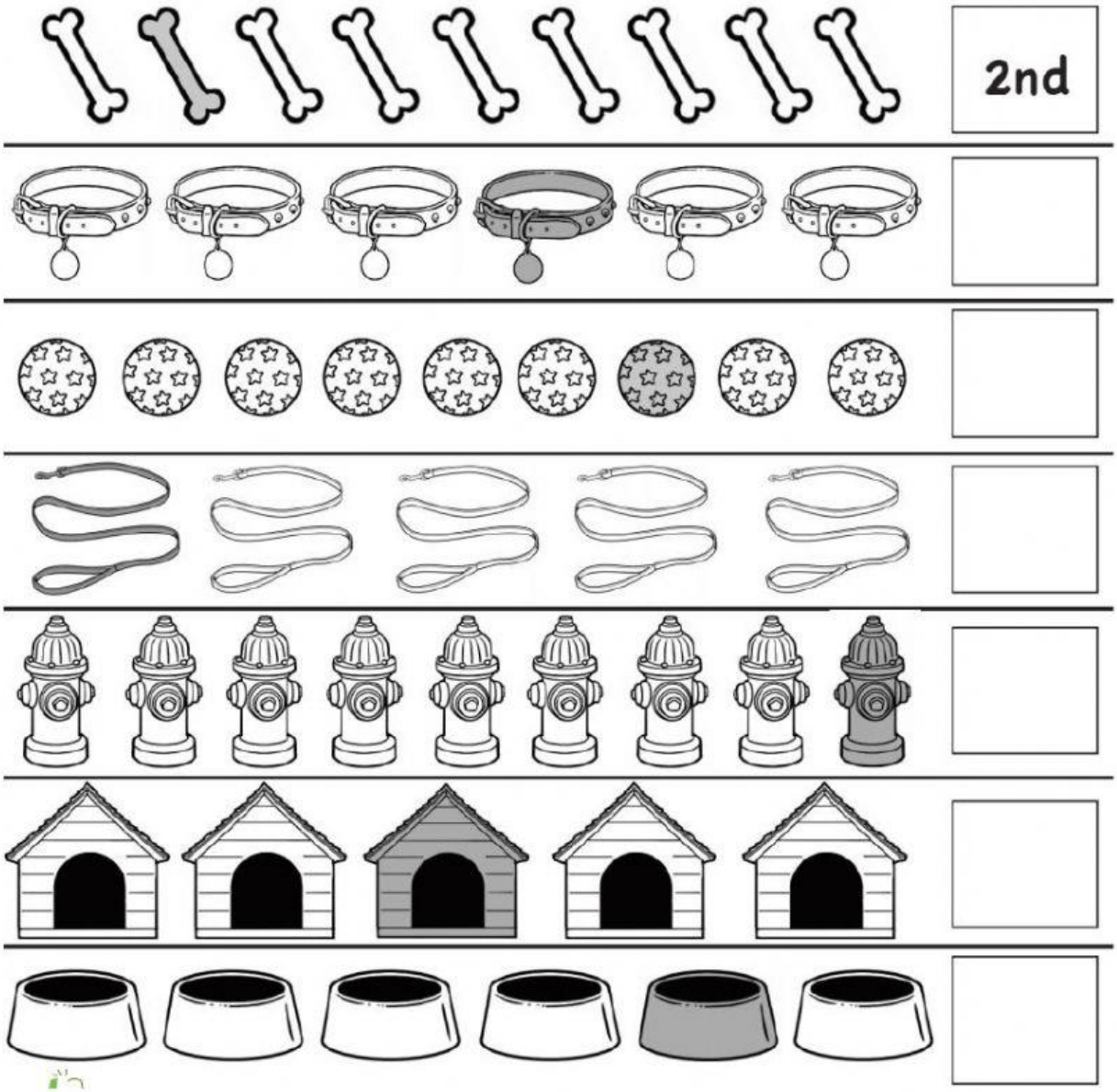

Write the ordinal number of the coloured object in each row.

ORDINAL NUMBERS

LIVEWORKSHEETS

Part 5. Count and write odd or even.

Even or Odd		
	How many?	Even or Odd
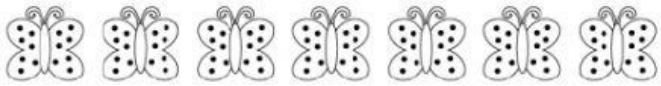	7	odd
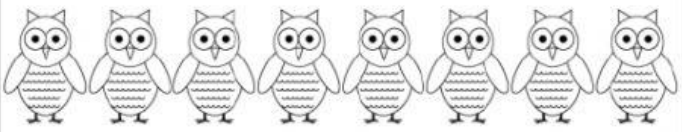		
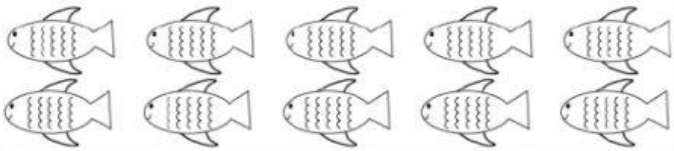		
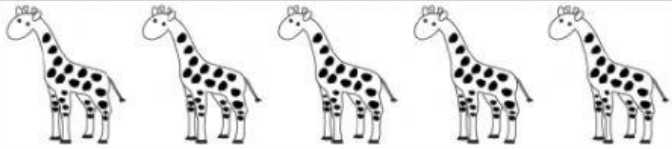		
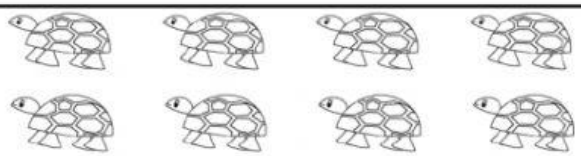		
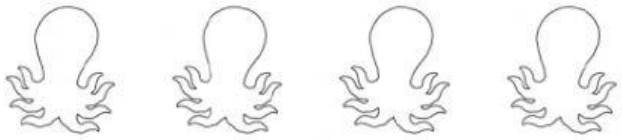		
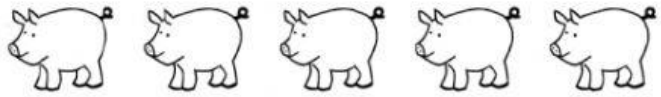		
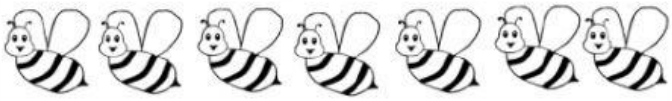		
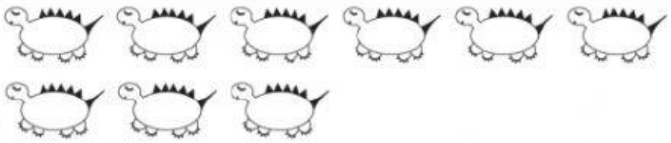		

LIVEWORKSHEETS

Part 6.

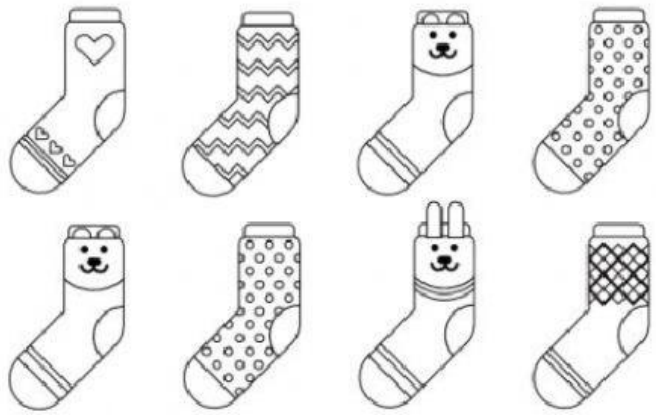

How many pairs of socks? Draw lines and write the correct answer.

There are …… pairs.

Part 7. To balance the scales you need the same mass on both sides.

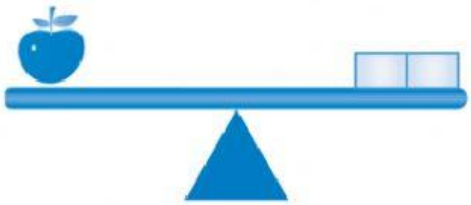

These scales balance.

1 apple has the same mass as 2 blocks.

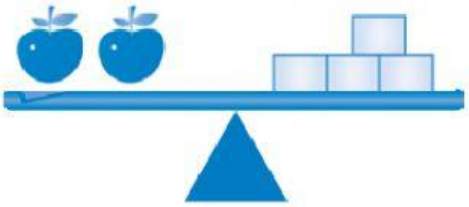

These scales balance.

2 apples have the same mass as 4 blocks.

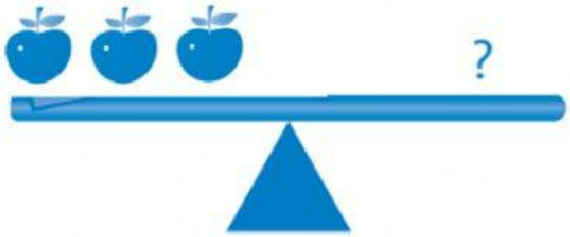

How many blocks will balance 3 apples?

LIVEWORKSHEETS