I.E. 1112 “VAB” 1º grado.

Elige el número correcto para hallar la suma de las siguientes adiciones

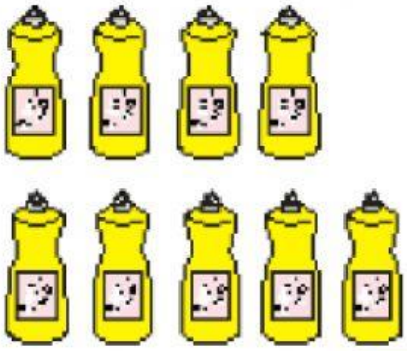 4 + 5 =	7 9 8
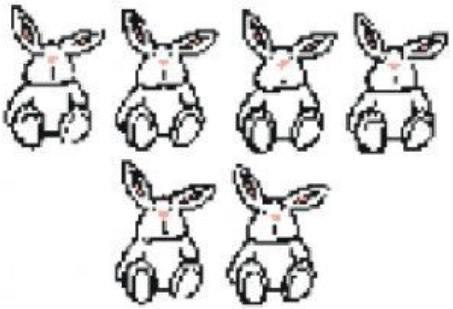 4 + 2 =	5 6 8
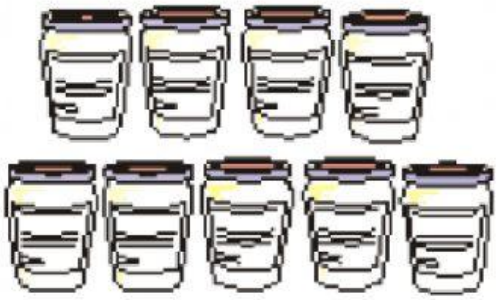 4 + 5 =	4 8 9

LIVEWORKSHEETS