FICHA DE MATES

01. Calcula su área

a)

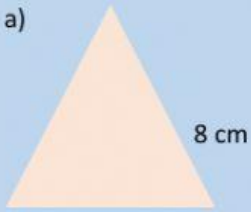

b)

c)

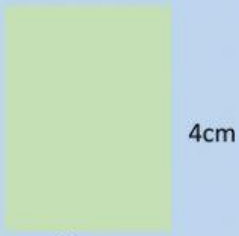

02. Calcula su perímetro

a)

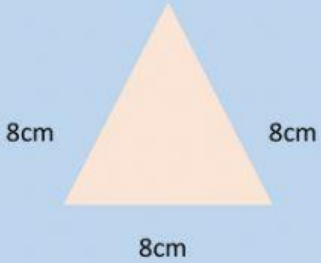

b)

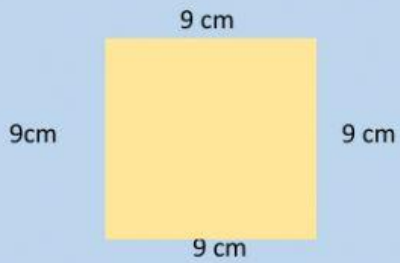

c)

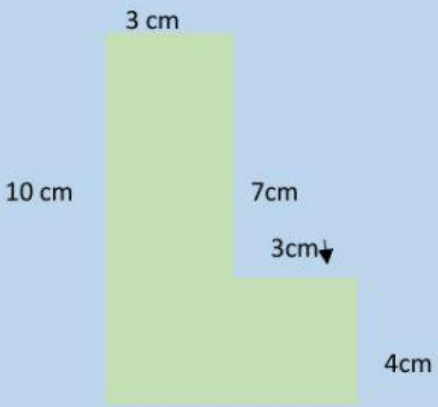

LIVEWORKSHEETS