Name: _____ Date: _____

Venn Diagram

1 Here are some numbers.

1	2	3	4	5	6	7	8	9	10
11	12	13	14	15	16	17	18	19	20

Write the numbers in the correct place on each Venn diagram.
You need not use all the numbers.

(a)

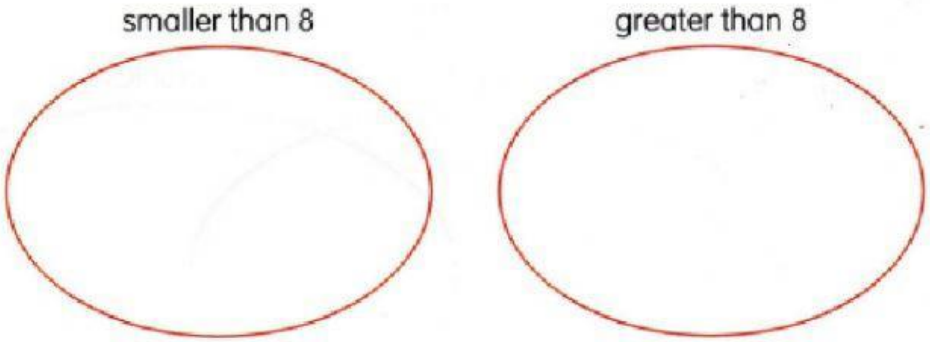

(b)

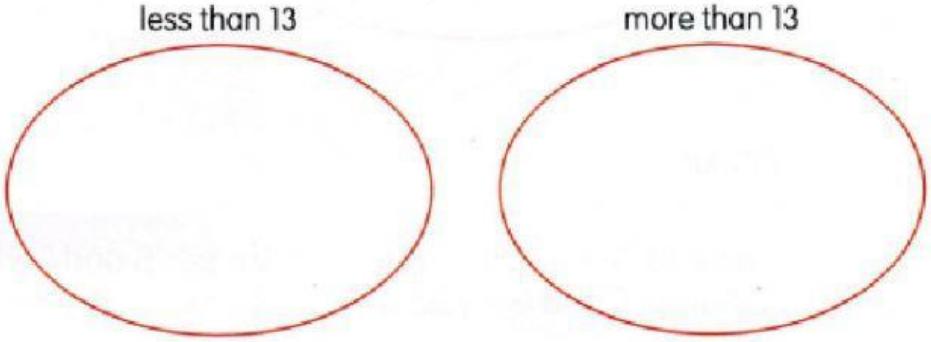

(c)

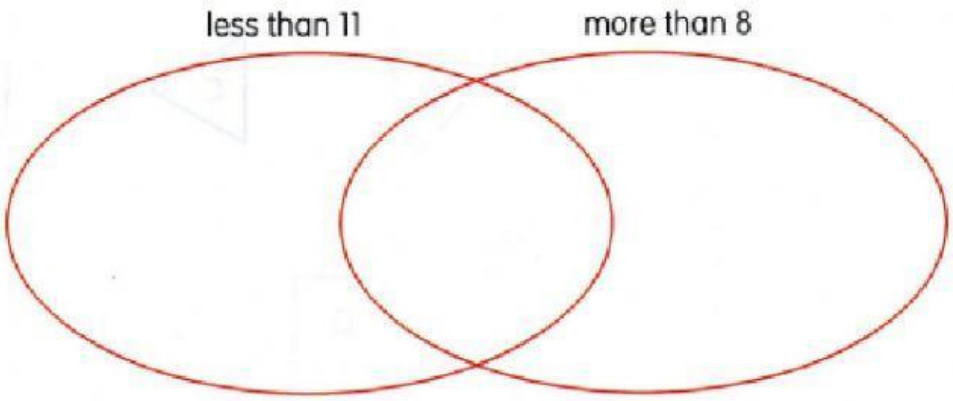

LIVEWORKSHEETS

(d)

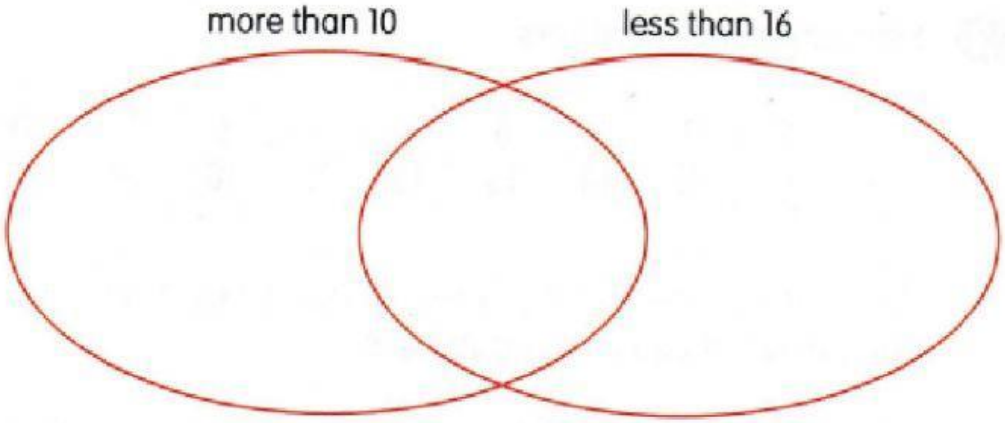

★ (e)

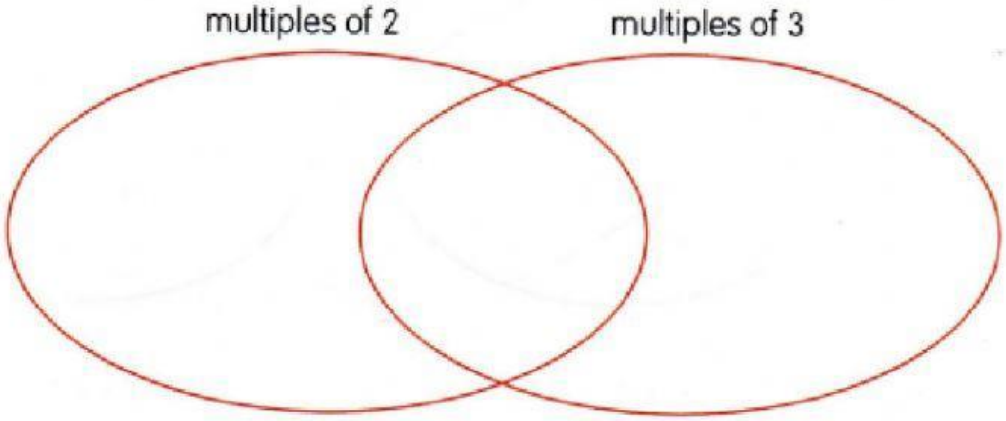

How do you do your worksheet? **(write A, B, or C)**

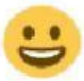

A. I can do the worksheet by myself

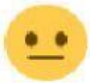

B. I need a little help

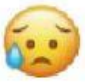

C. I need a lot of help

LIVEWORKSHEETS