Practice 5 Fraction of a Set

1.

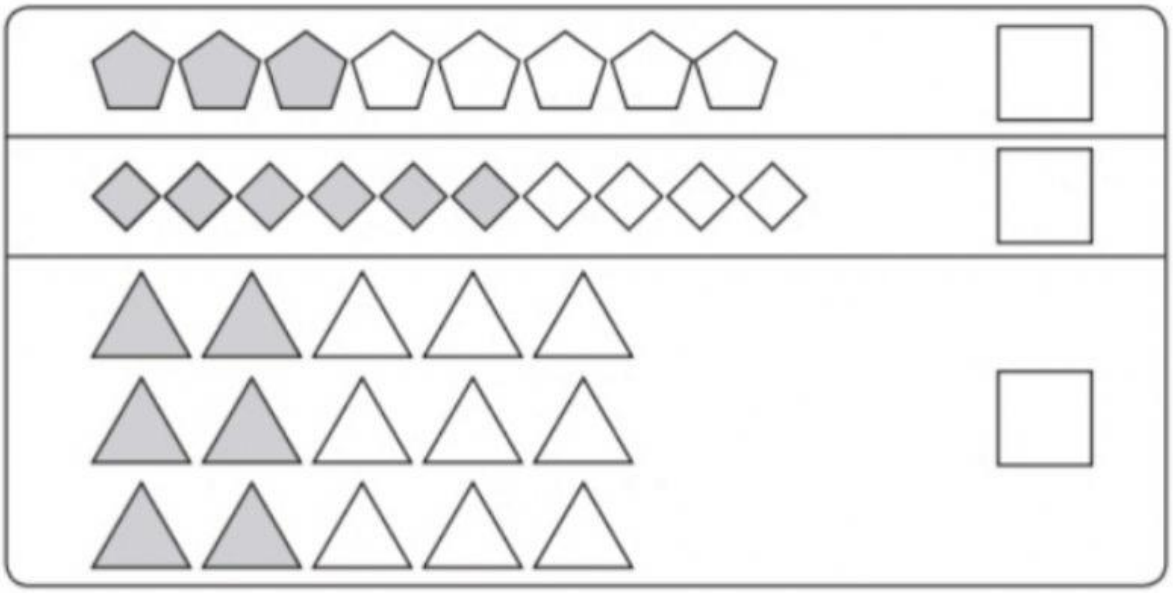

Tick to show which of the following shows $\frac{3}{5}$ of a set shaded.

2. What fraction of each set of shapes is shaded?
Give your answer in the simplest form.

(a)

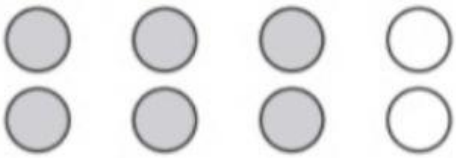

_____

(b)

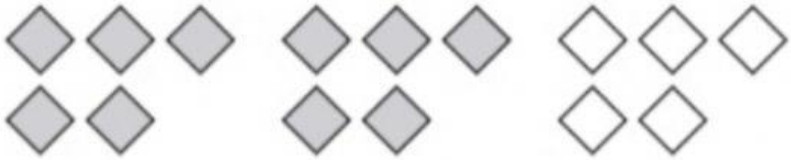

_____

(c)

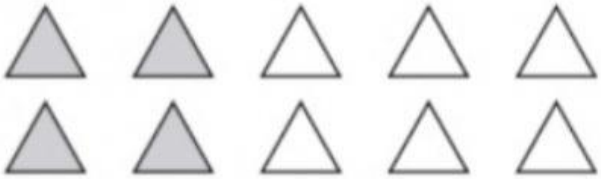

_____

LIVEWORKSHEETS