Name -			
Phase 1– Foundation Numeracy **Class Worksheet -20**			
Stage-	Proficient	Grade-	3
Conceptual Area -	Geometry	Topic-	Spacial understanding of 2 D and 3 D shapes

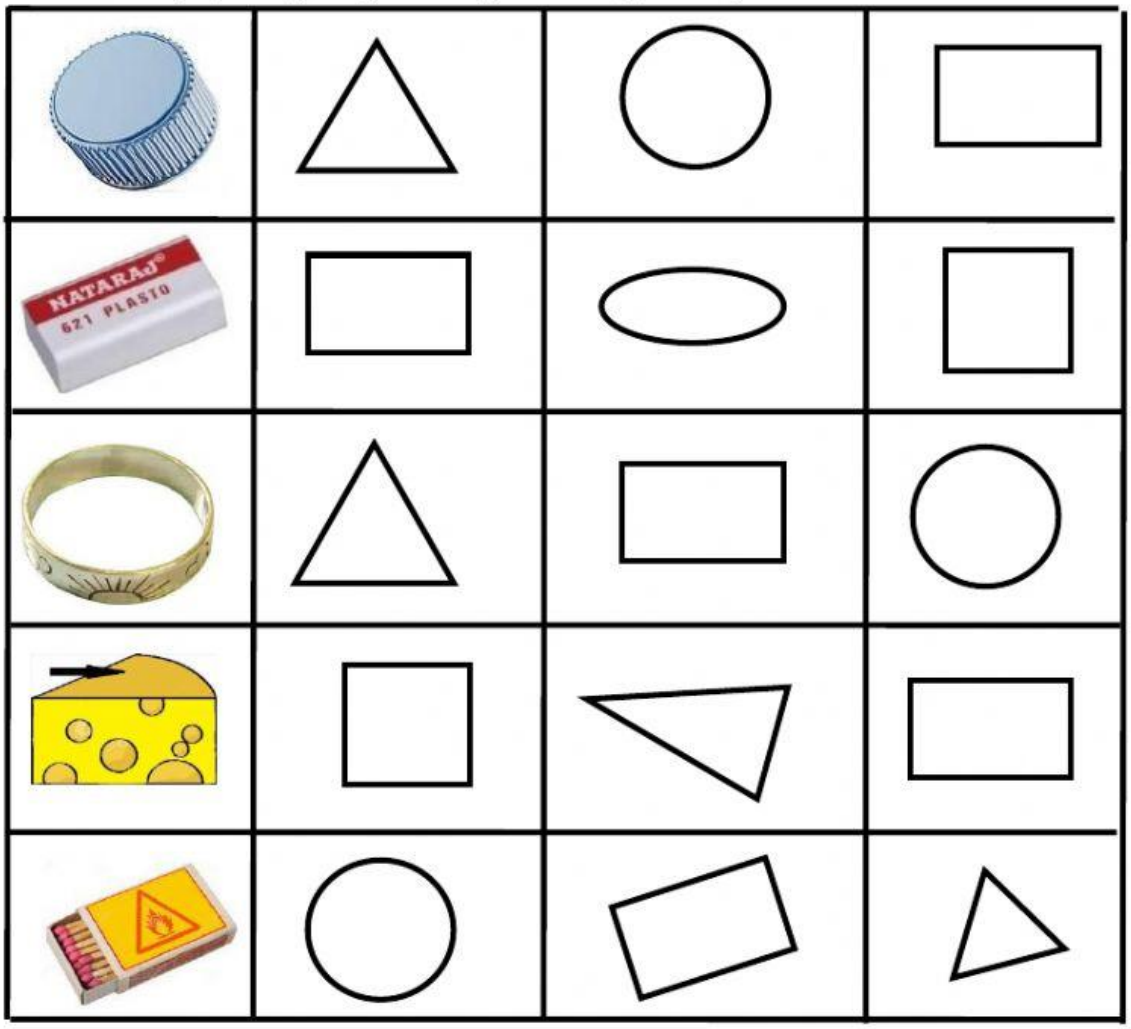

A. Circle the shape you'll get if you stamp with the given objects.

LIVEWORKSHEETS

LEARNING LINKS
FOUNDATION

WORKSHEET

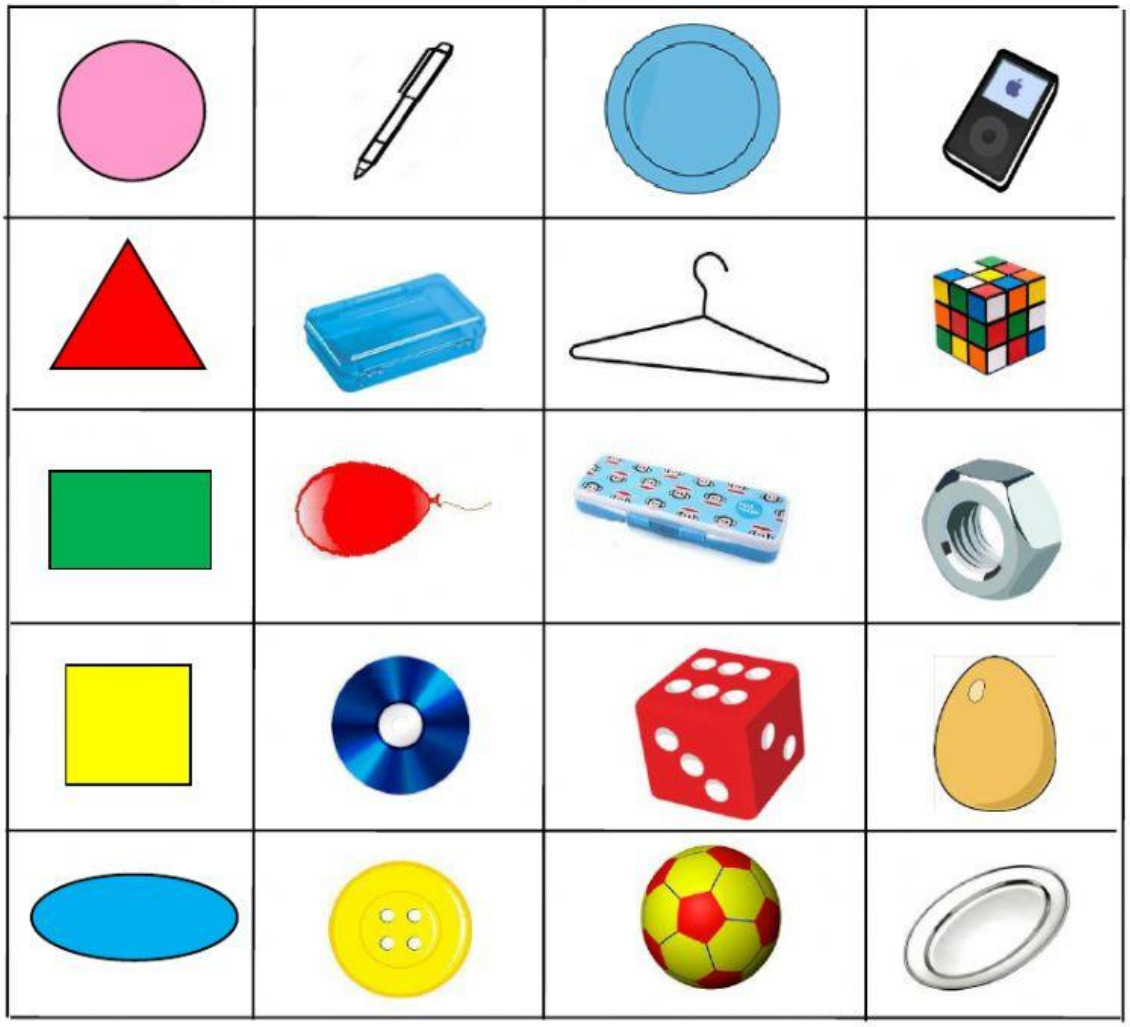

B. Circle the object you can use to draw the shape on the left.

 ©Learning Links Foundation

LIVEWORKSHEETS