Q.1 Fill in the following table.

Shape	Name	Number of Faces	Number of Edges	Number of Vertices
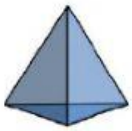				
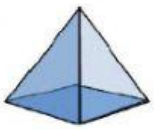				
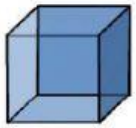				
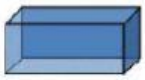				
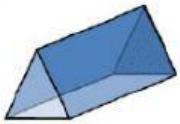				
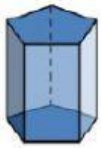				

LIVEWORKSHEETS
LIVEWORKSHEETS

Q.2

1. Which figure forms a net for a cube? 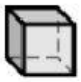

a. 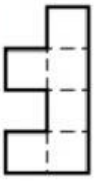

b. 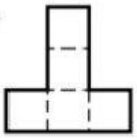

c. 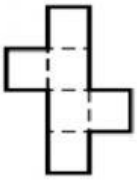

d. 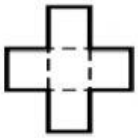

2. Which figure forms a net for a rectangular pyramid? 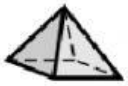

a. 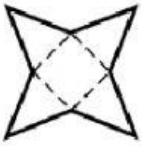

b. 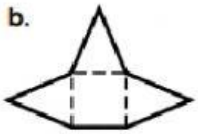

c. 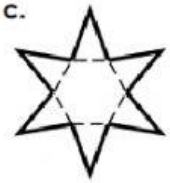

d. 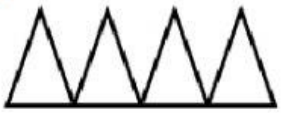

3.

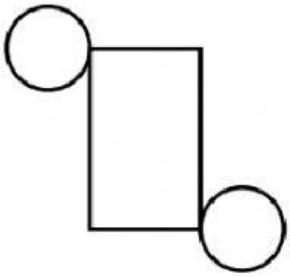

Which solid shape is made by the net pictured below?

a. 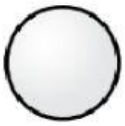
sphere

b. 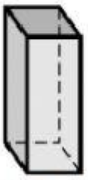
rectangle prism

c. 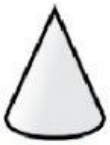
cone

d. 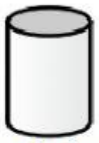
cylinder

4.

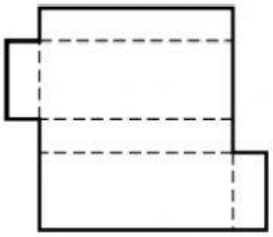

Which solid shape is made by the net pictured below?

a. 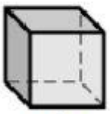
cube

b. 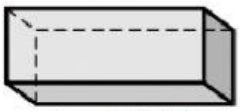
rectangular prism

c. 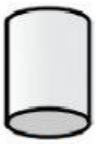
cylinder

d. 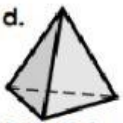
triangular pyramid

LIVEWORKSHEETS
LIVEWORKSHEETS