St Stephen's Anglican Primary School

Easter Term Test Second Year Carter Mathematics

Name:

You are required to answer ALL questions on this paper.

No.	Questions	Marks
1.	How many cars in the picture? 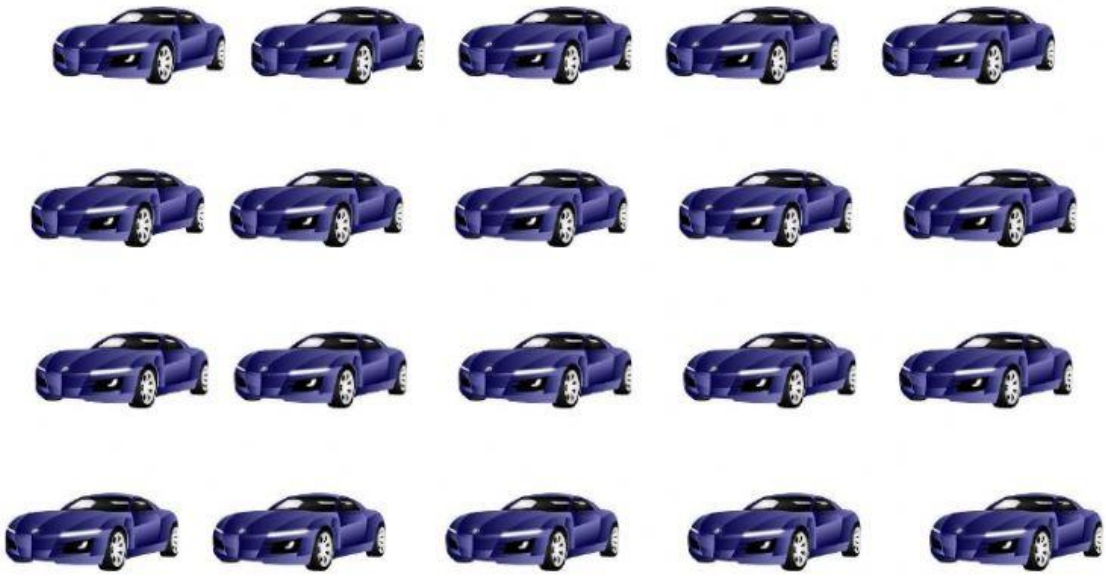 Answer	1 mrk

LIVEWORKSHEETS

2.	Write word names for the numbers below. 15 13 17 18	4 mrks
3.	Write the numbers for the following word names below. Eleven Twelve Twenty	3 mrks
4.	Put the shapes in correct order to complete the pattern below. 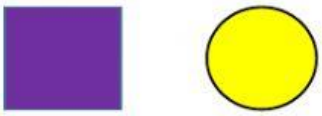 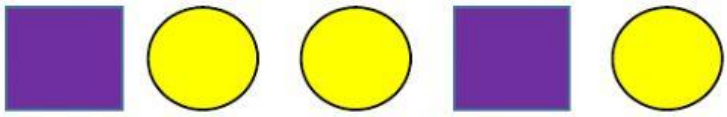	1 mrk

LIVEWORKSHEETS

5.	Select the object which is the **longest**. 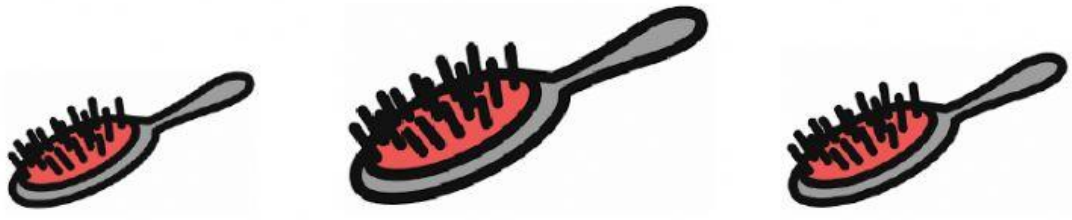	1 mrk
6.	Select which object is **taller**. 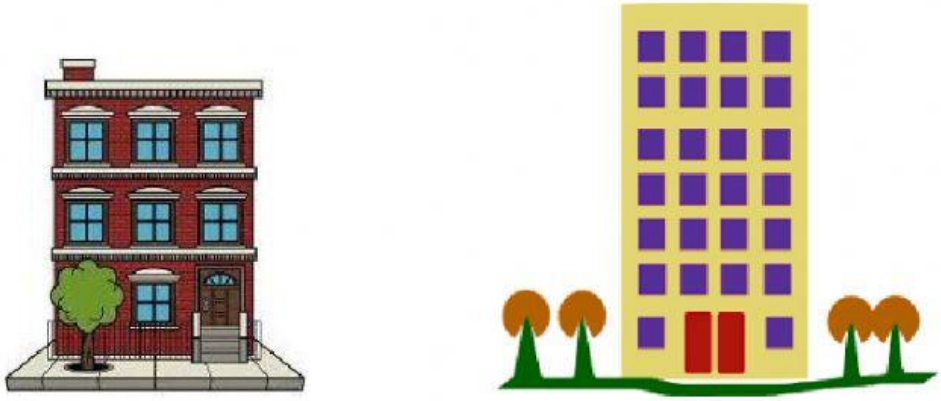	1 mrk
7.	How many more balls are needed on side B to balance the scale? 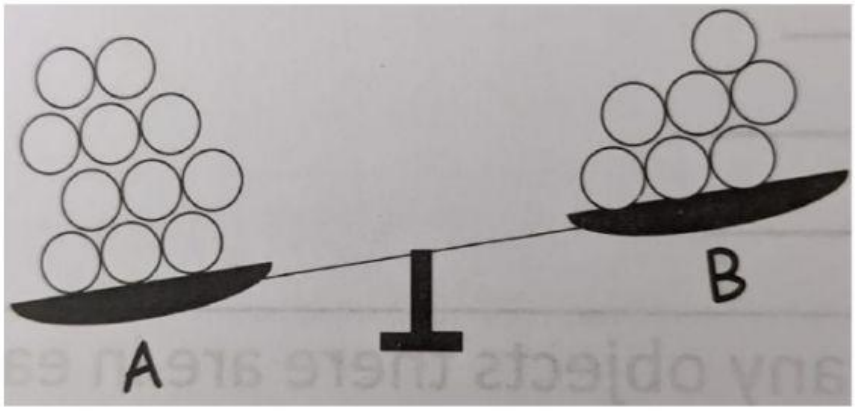 Answer	1 mrk

LIVEWORKSHEETS

8.	Write in the missing numbers. 2 | | 6 | | 10 | | | 16 | | 20	1 mrk
9.	Complete the statements by putting the answers in the box. a) 9 + = 13 b) - 9 = 5 c)20 - = 10 d) 13 add equals 20 e) 14 cakes take away 6 cakes equals cakes	5 mrks
10.	Match the plane shapes with their names below. **Square Cuboid Rectangle Cube Triangle** **Circle Sphere** 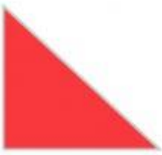 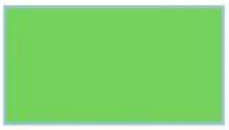	

LIVEWORKSHEETS

	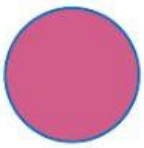 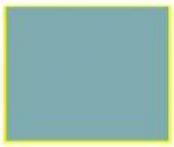	4 mrks
11.	Tom wants to buy a pie for 25 cents. Select the coins he will need. 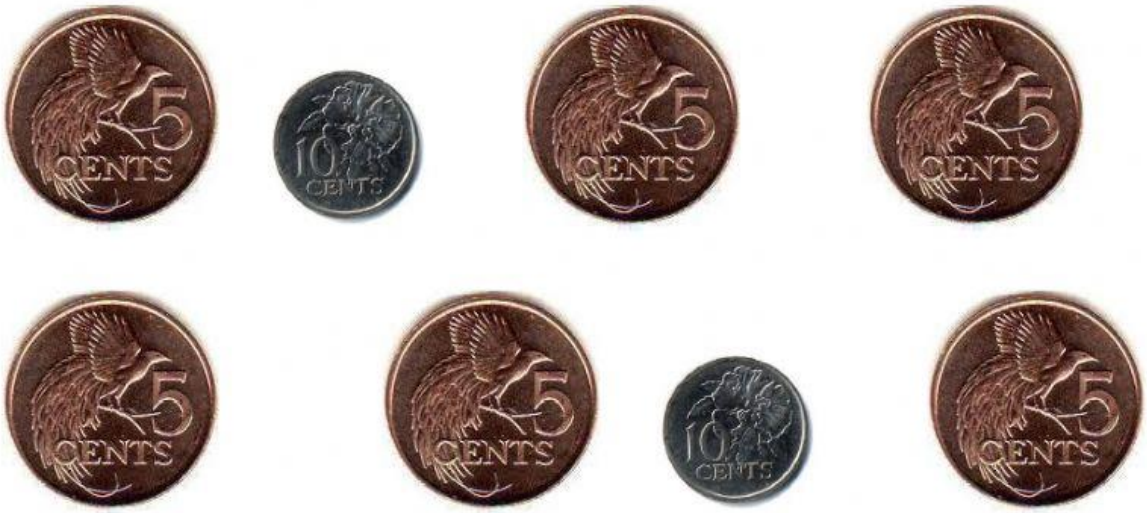	1 mrk
12.	Select the object below that is the **heaviest.** 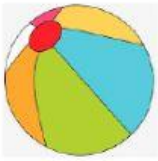 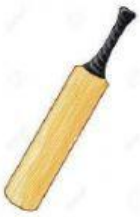 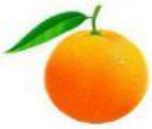	1 mrk

LIVEWORKSHEETS

13.

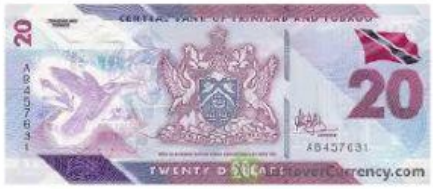

Select the bills on the right that are equivalent to the bill on the left:

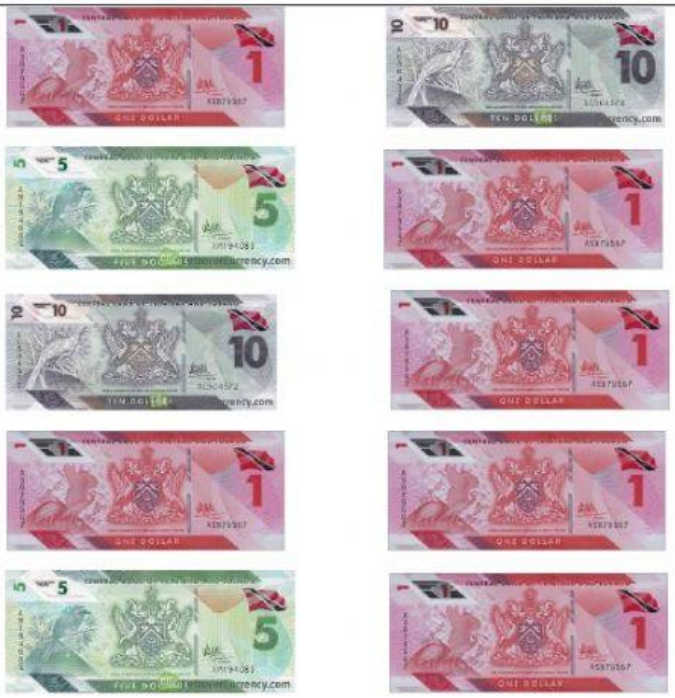

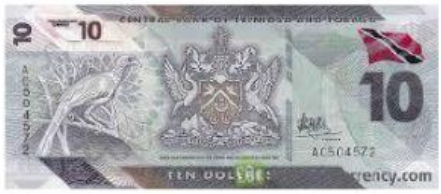

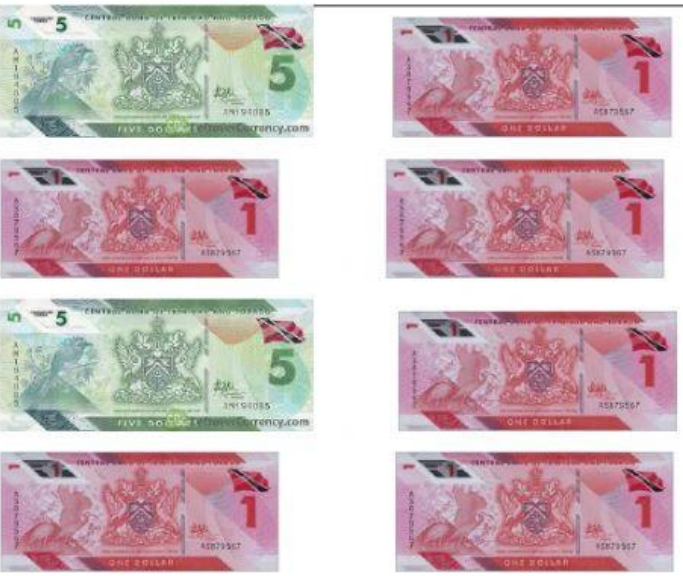

2 mrks

LIVEWORKSHEETS

14.	Match the solid shapes below with their names. **Cube Cuboid Cone Cylinder Sphere** 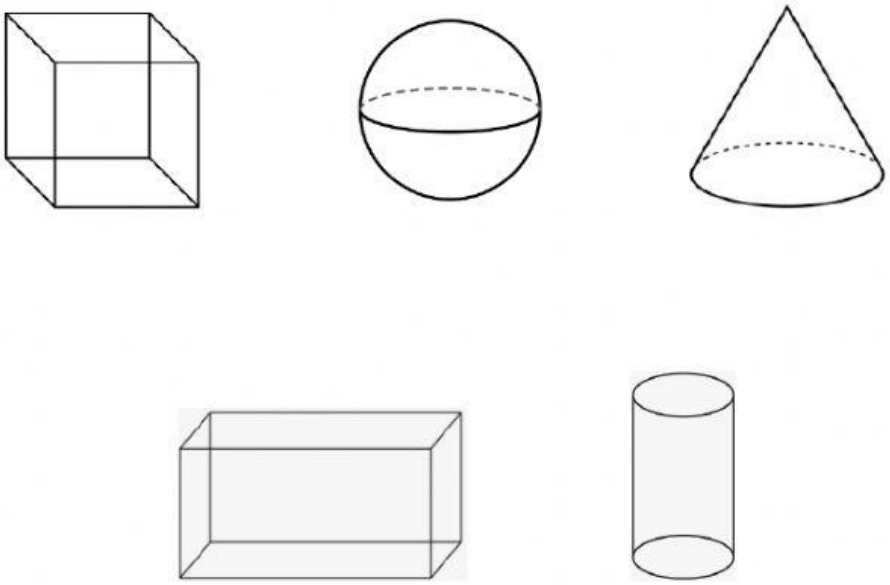	5 mrks
15.	Select the object that is **lighter**. 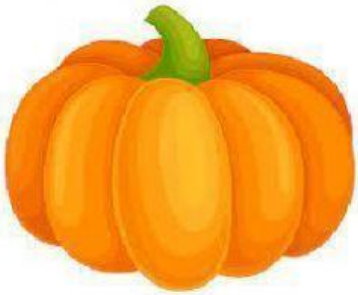 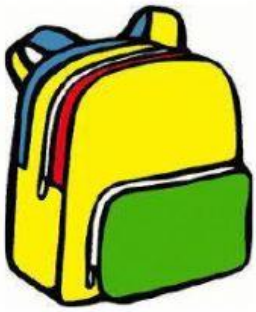	1 mrk

LIVEWORKSHEETS

16.	Select the object below that can **roll only**. 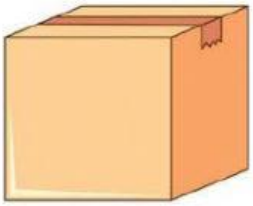 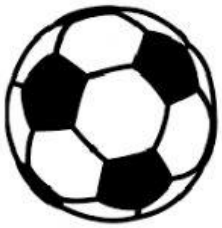 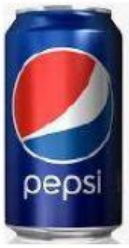	1 mrk
17.	Fill in the blanks below.	4 mrks

Shape	Face	Edge	Vertices
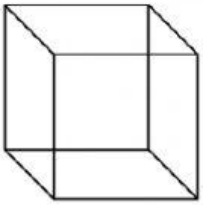			8
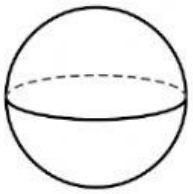			0

LIVEWORKSHEETS

18.	a) Complete the number line below by filling in the numbers. Drag and drop. 0 10 9 8 1 2 3 20 19 18 5 6 7 13 11 12 4 15 14 16 17 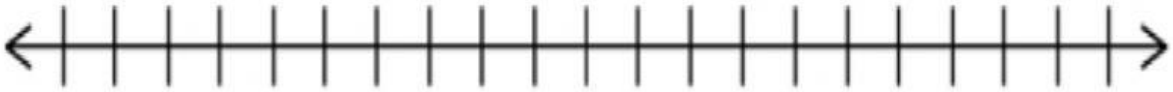 b) Using the number line above answer the question below. Tim has **8 mangoes** and his brother Jim has **8 mangoes** as well. How many do they have **altogether**? Answer	3mrk
19.	Ben has **15 toy cars**. He **gave away** some. Now he has **7 cars left**. How many toy cars did he give away? **Fill in the number line below and select your numbers as you move down the number line to show your answer.** 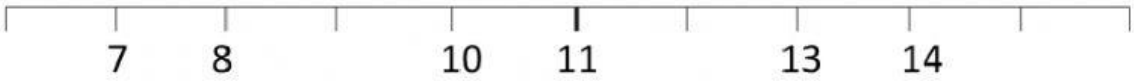 	2 mrk

LIVEWORKSHEETS