Shapes Shapes Shapes

What solid shape can these flat shapes make? Choose from the box.

cylinder cone

cube cuboid

1.	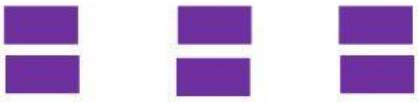	_____
2.		_____
3.	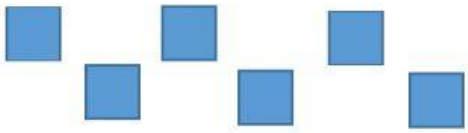	_____
4.	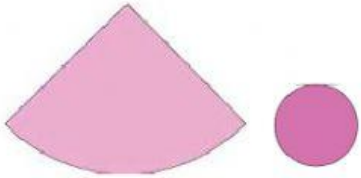	_____

LIVEWORKSHEETS