NAME : SECTION : ROLL No.

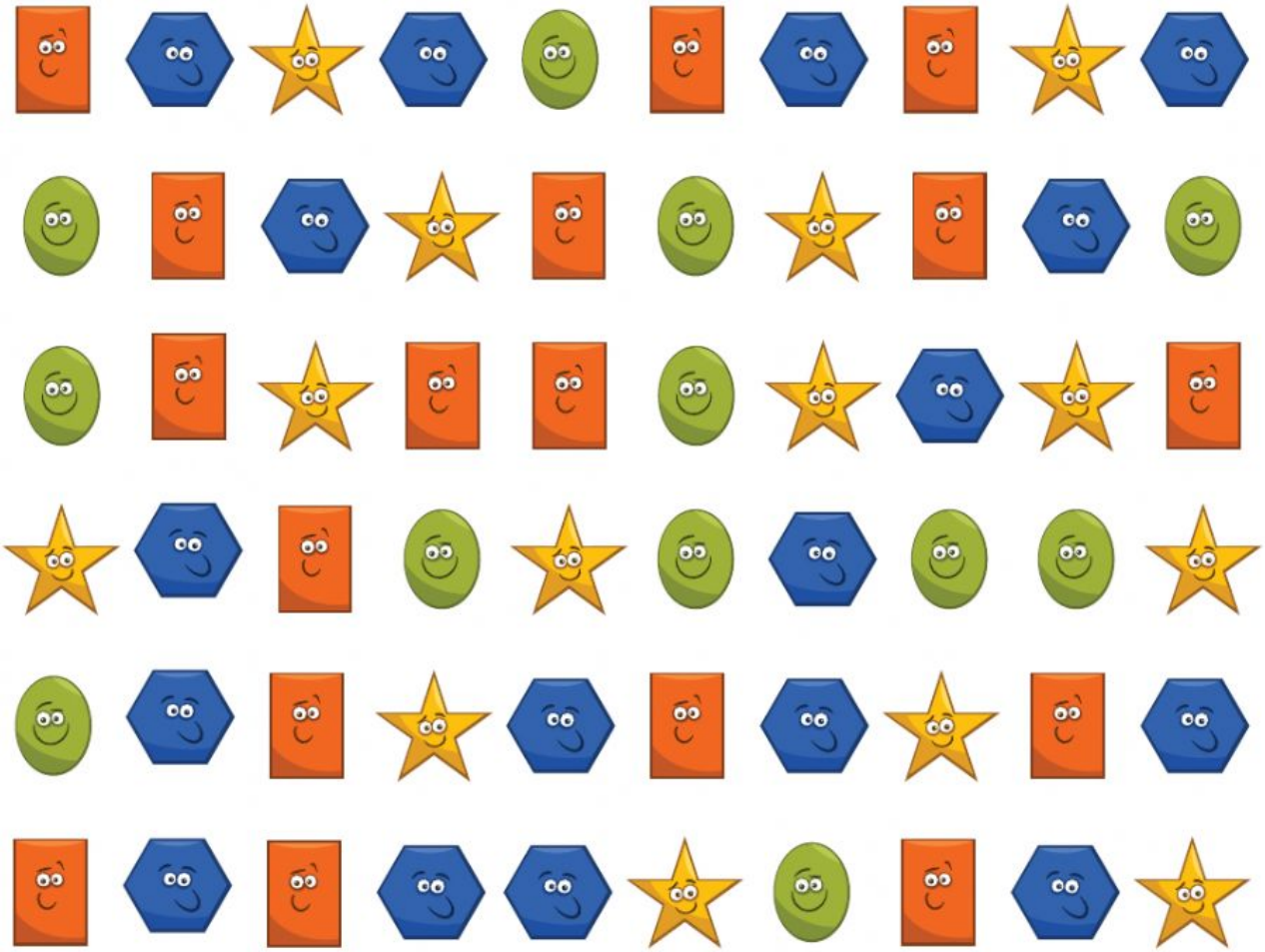

Look at the following shapes:

Count and write the number of shapes below:

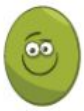 = ◯

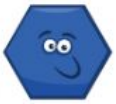 = ◯

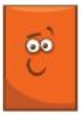 = ◯

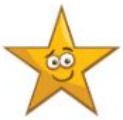 = ◯

www.kv.school
LIVEWORKSHEETS

NAME : SECTION : ROLL No.

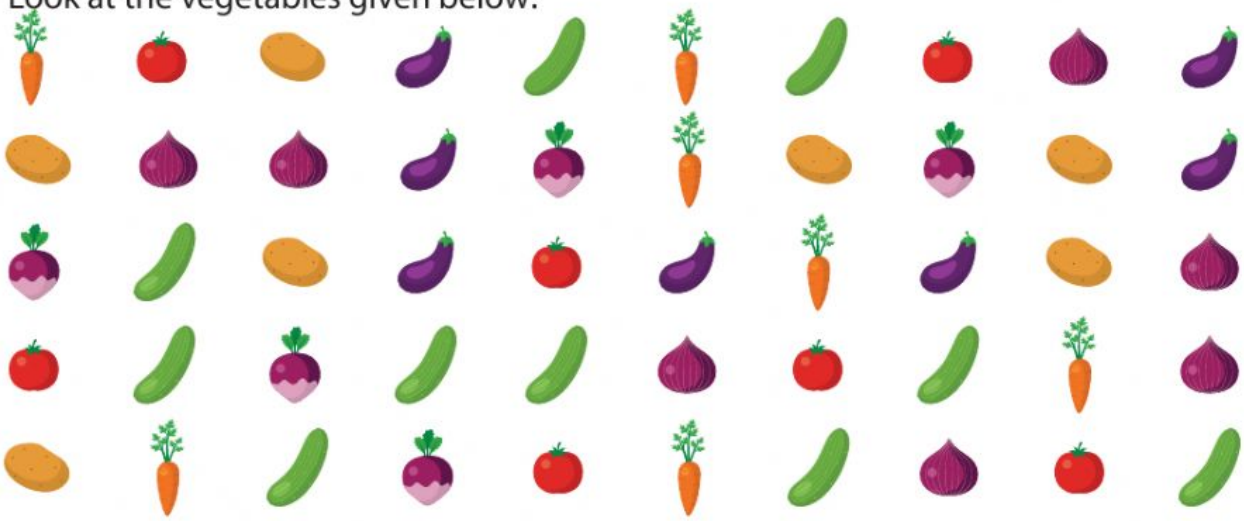

Look at the vegetables given below:

Count and write the number of the vegetables below:

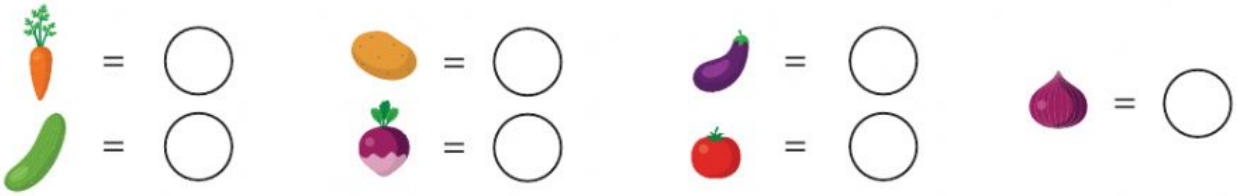

Look at the fruits given below:

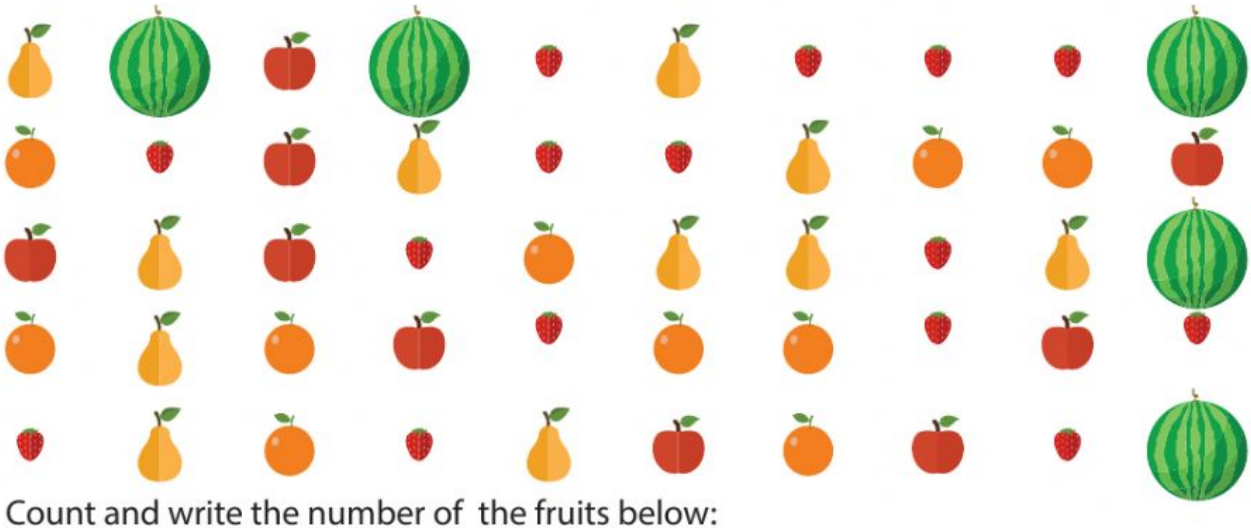

Count and write the number of the fruits below:

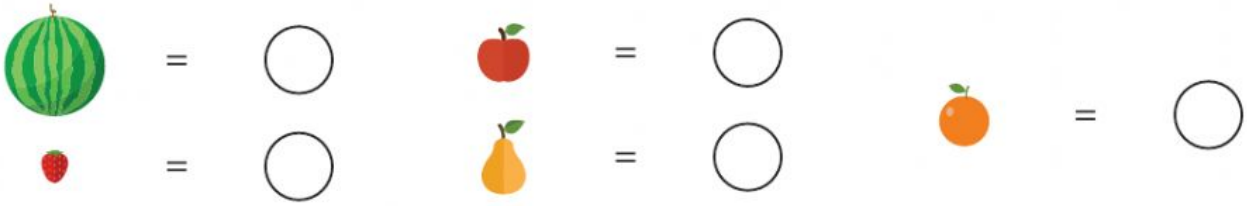

LIVEWORKSHEETS

NAME : SECTION : ROLL No.

Here are the names of some children.
Count the number of letters in each name-word

T A R U N	
A R U N	
T A N I Y A	
J O S E P H	
P O O R V I	
V A N S H I K A	
A N I T A	
Y A S H	
G E E T A	
M A D H A V	

Now , give the answers of the questions below:

(a) How many names have 4 letters ?

(b) How many names have more than 5 letters ?

(c) How many names have more than 4 letters ?

(d) How many times 'A' comes in all the names together ?

(e) How many times 'E' comes in all the names together ?

www.kv.school
LIVEWORKSHEETS

NAME : SECTION : ROLL No.

Babita found a fruit basket in her home. She drew a chart of numbers of each fruit she got :

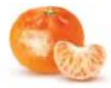	𝍸 𝍸 II
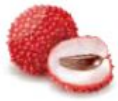	𝍸 III
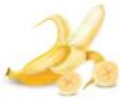	𝍸 𝍸 𝍸 𝍸 II
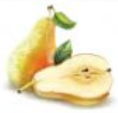	𝍸 IIII
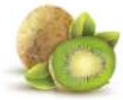	III
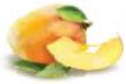	𝍸 𝍸 𝍸 I
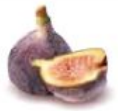	𝍸 𝍸 𝍸 IIII

Now , give the answers of the questions below:

(a) How many figs she got ? ( )

(b) How many bananas she got ? ( )

(c) How many more mangoes than figs she got ? ( )

(d) Which fruit is maximum in number? ( )

(e) How many fruits she got altogether ? ( )

LIVEWORKSHEETS

NAME : SECTION : ROLL No.

The following vegetables are bought from different people by a vegetable vendor.

Savitri	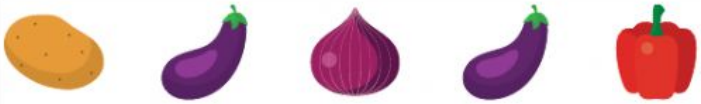
Sunita	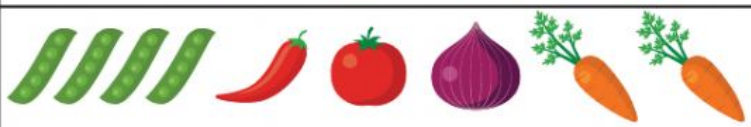
Mona	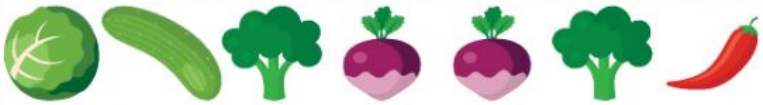
Raghav	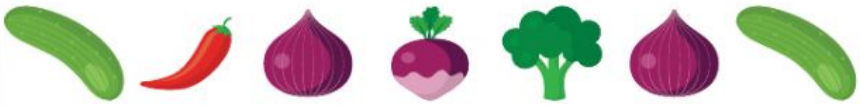
Arav	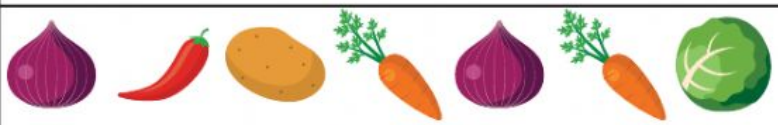
Rohit	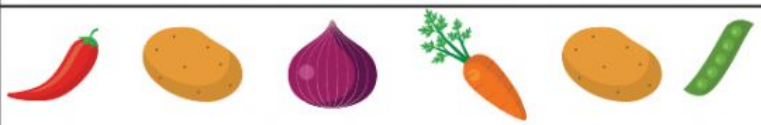
Varsha	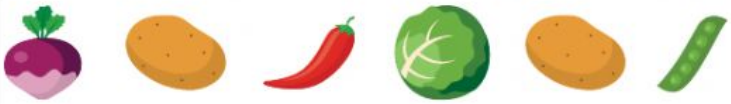

No. of people who bought :

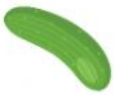 = ( ) **people**

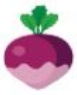 = ( ) **people**

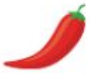 = ( ) **people**

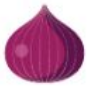 = ( ) **people**

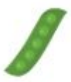 = ( ) **people**

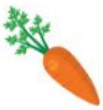 = ( ) **people**

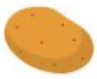 = ( ) **people**

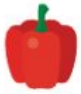 = ( ) **people**

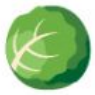 = ( ) **people**

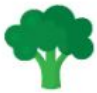 = ( ) **people**

www.kv.school
LIVEWORKSHEETS