BÀI TẬP TUẦN 22

1.

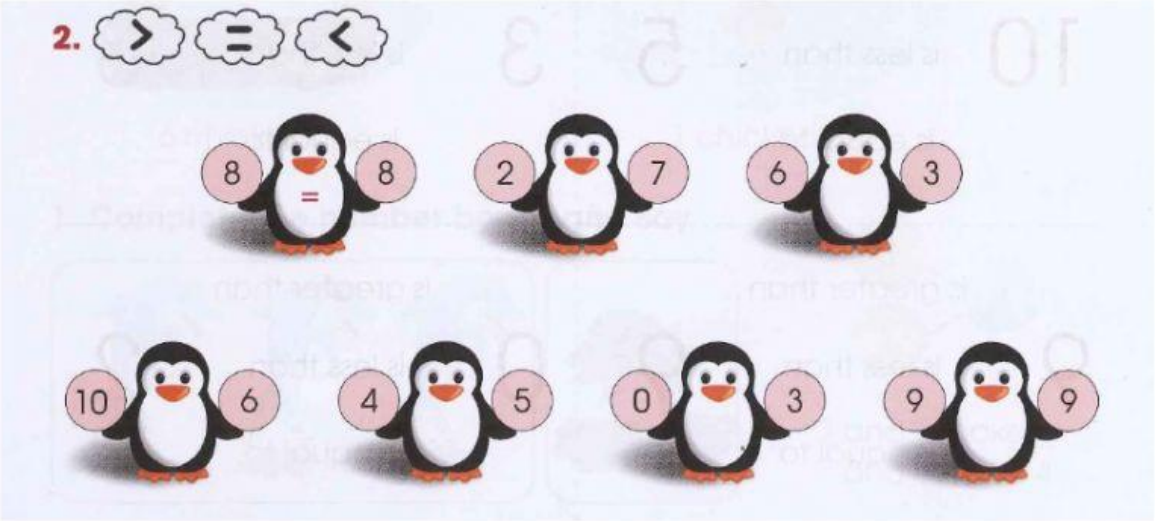

Điền dấu >, <, =

2. **Chọn đáp án đúng cho các phép tính sau**

6	**is greater than** **is less than** **is equal to**	**9**
7	**is greater than** **is less than** **is equal to**	**4**
9	**is greater than** **is less than** **is equal to**	**9**
0	**is greater than** **is less than** **is equal to**	**8**
10	**is greater than** **is less than** **is equal to**	**2**

LIVEWORKSHEETS

3.

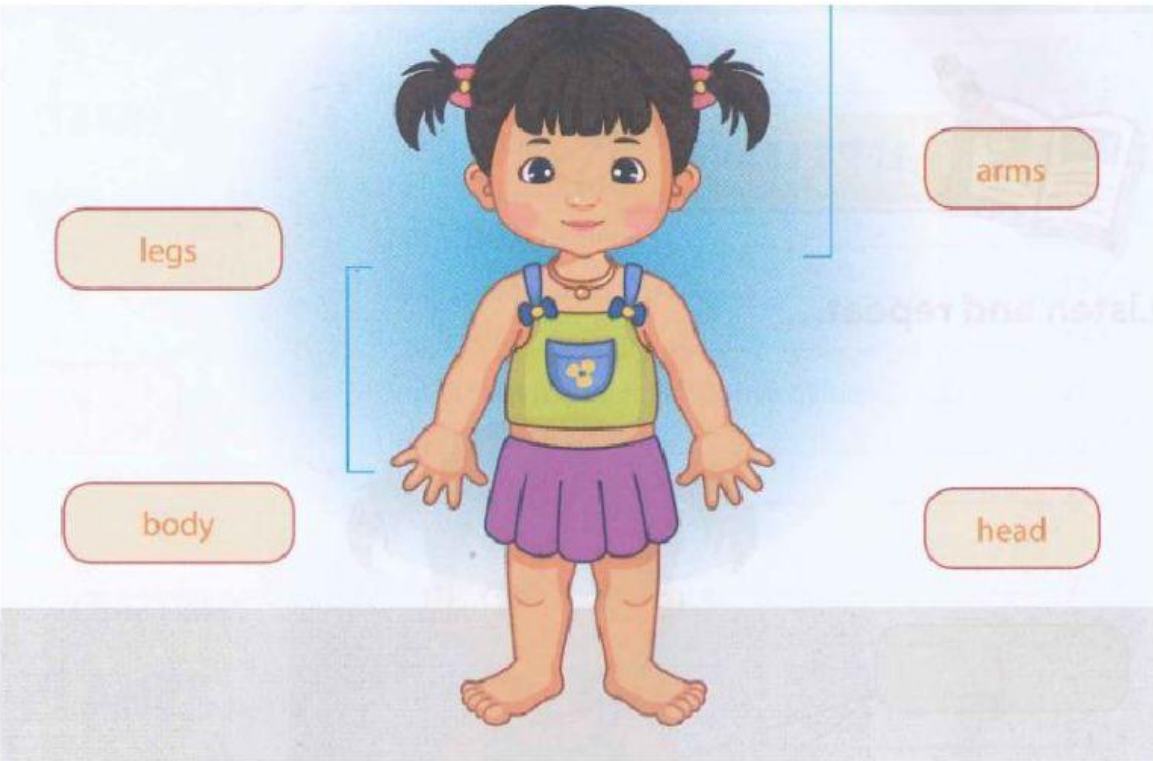

Nối tên bộ phận cơ thể người

4. Quan sát và điền tên gọi đúng của các con vật dưới đây

tigers	birds	crocodiles
hippos	bears	horses.

a

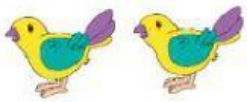

What are they ?

They're.....

b

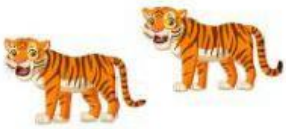

What are they ?

They're.....

c

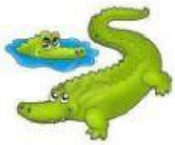

What are they ?

They're.....

d

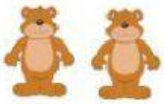

What are they ?

They're.....

e

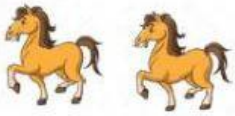

What are they ?

They're.....

f

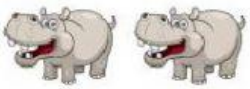

What are they ?

They're.....

LIVEWORKSHEETS

5.

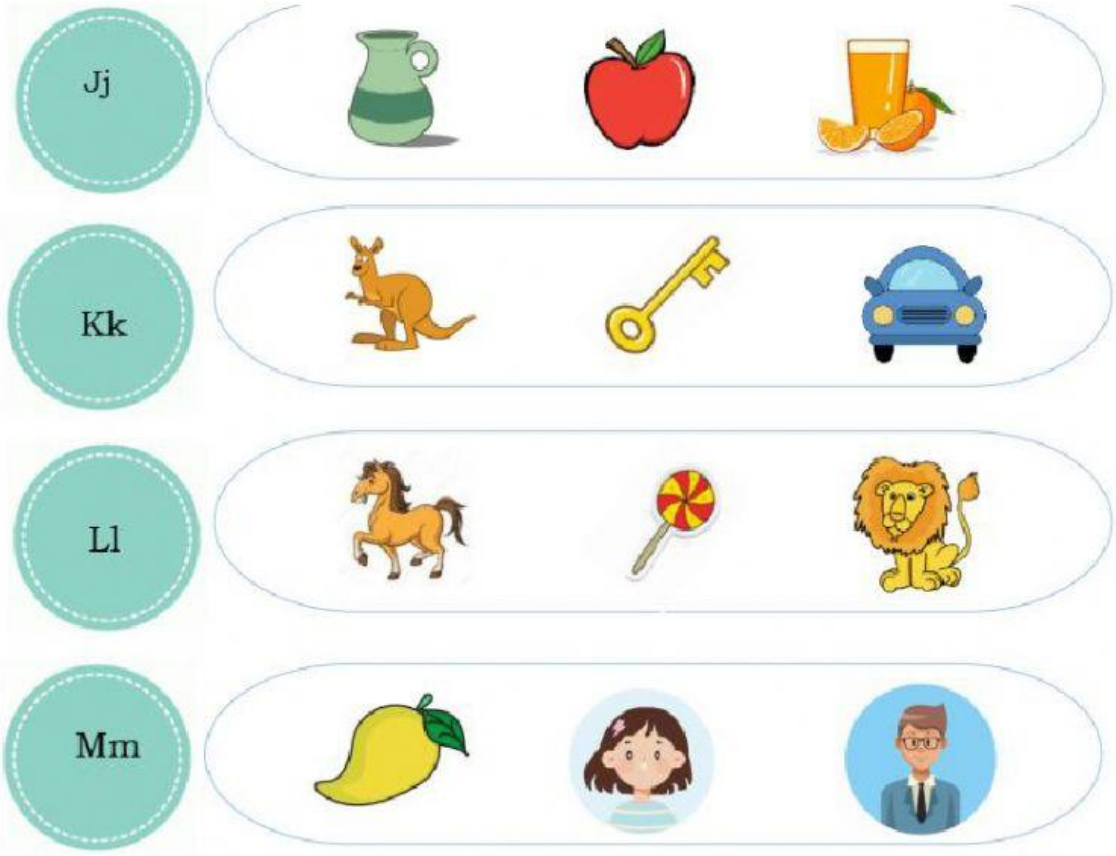

Chọn đáp án đúng

6.

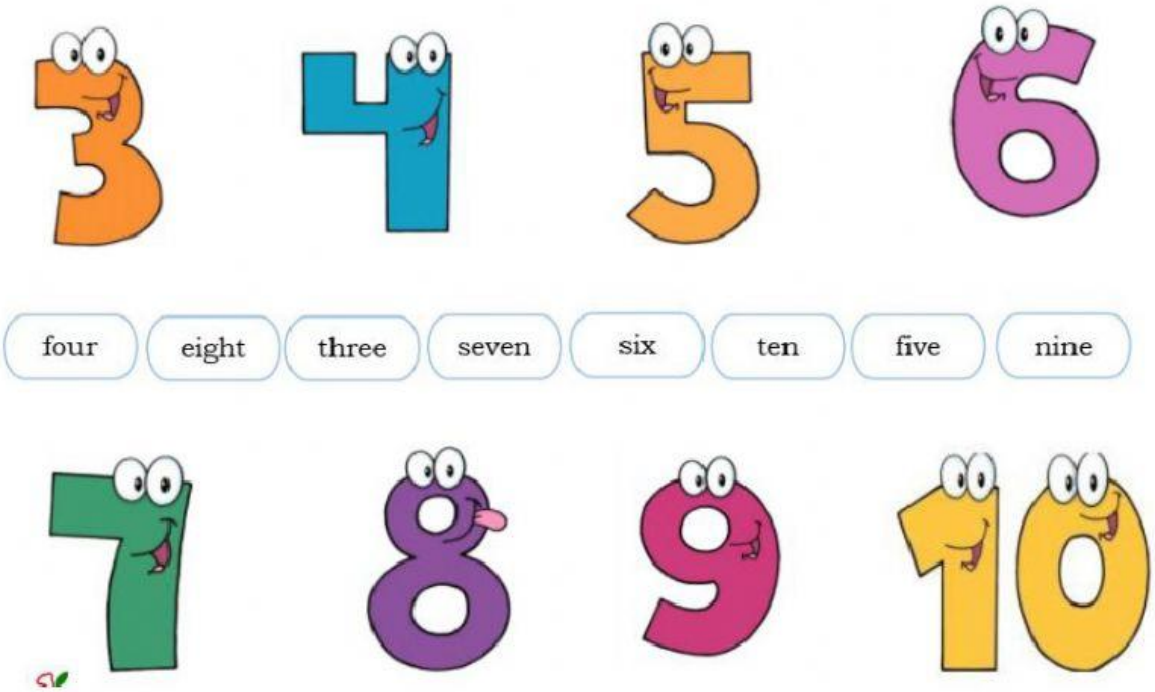

Nối số đúng vị trí

four | eight | three | seven | six | ten | five | nine

LIVEWORKSHEETS