Worksheet for Tens and Ones

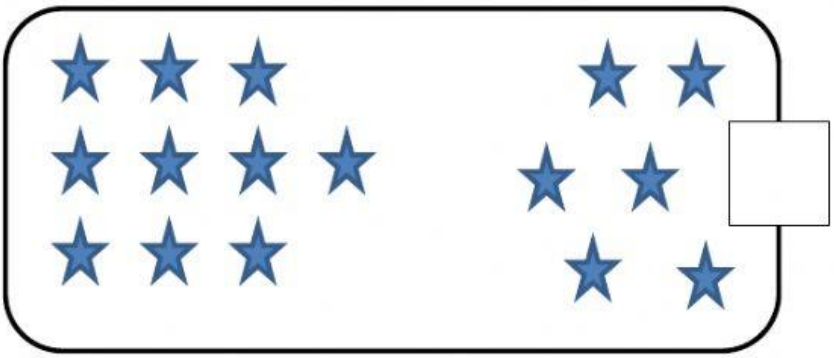

Count and tell how many Tens and Ones?

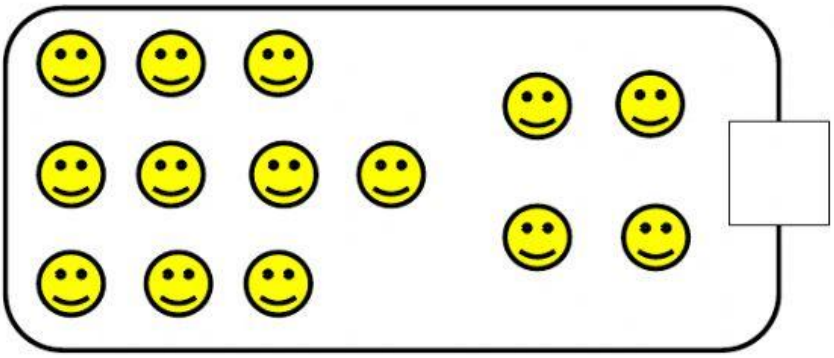

is the same as

_____ tens and

_____ ones

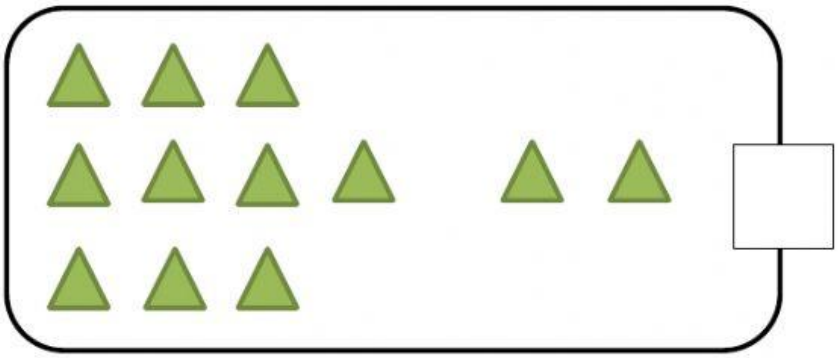

is the same as

_____ tens and

_____ ones

is the same as

_____ tens and

_____ ones

LIVEWORKSHEETS