School name……

Student Name……Student No……Class ……

REF02004 Determine the basic operating conditions of domestic air conditioning systems

Match between the figure suitable name to it:

Figure	Name
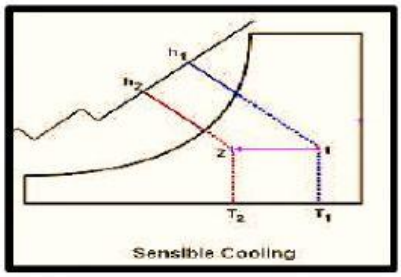	Humidification
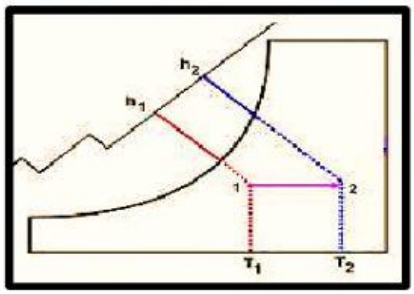	Heating and humidification
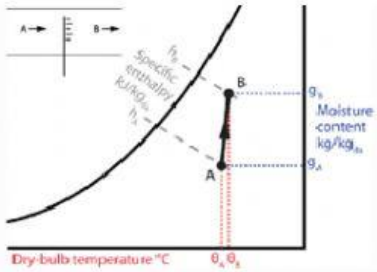	Cooling and dehumidification
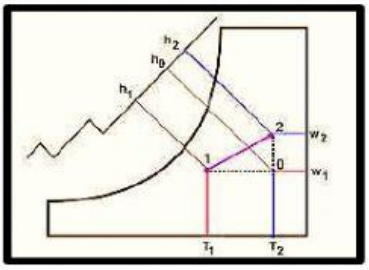	Sensible heating
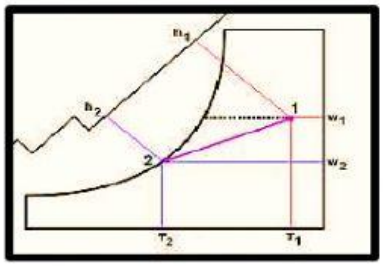	Sensible cooling

LIVEWORKSHEETS