3 Addition within 10

Practice 1 Ways to Add: Adding by Putting Together

1. Add.

Example

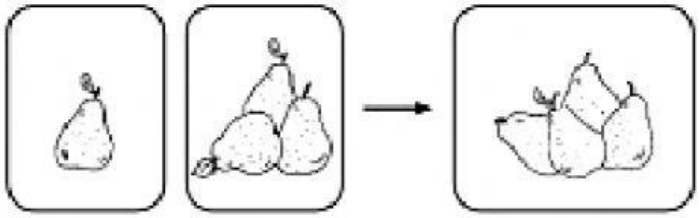

1 + 3 = 4

(a)

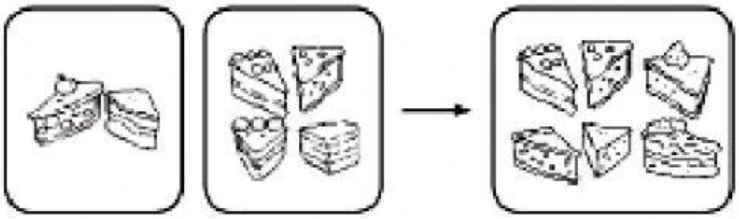

2 + 4 = ☐

(b)

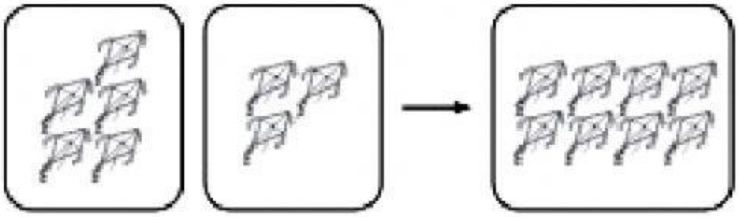

5 + 3 = ☐

(c)

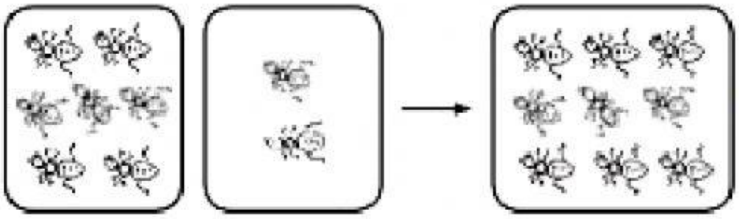

7 + 2 = ☐

LIVEWORKSHEETS

2.

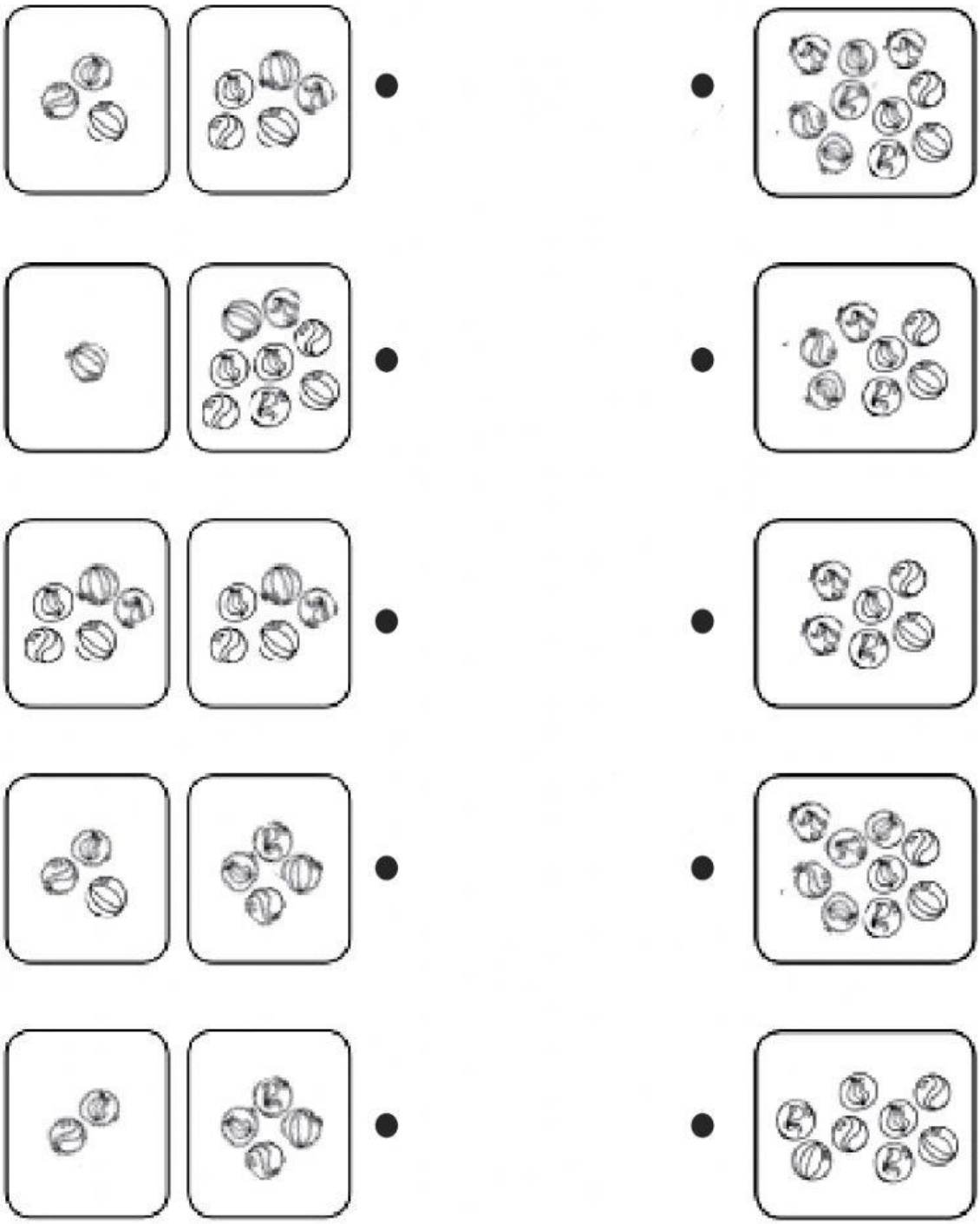

Match.

LIVEWORKSHEETS

3. Add.

Example

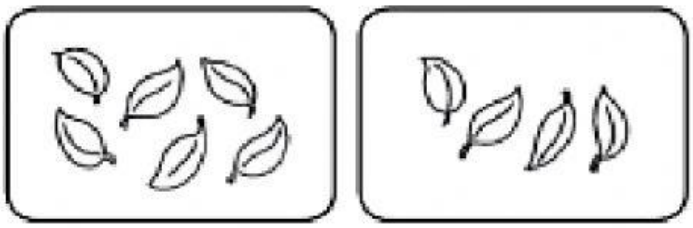

6 + 4 = 10

(a)

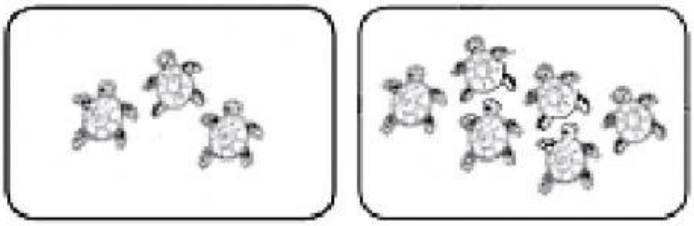

3 + 6 = ☐

(b)

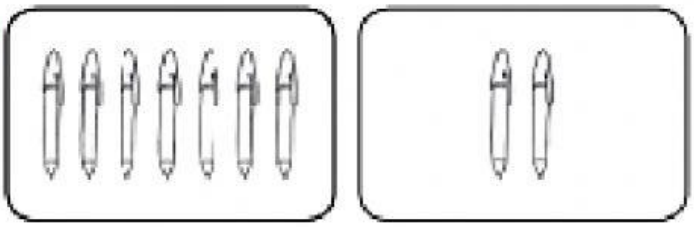

7 + 2 = ☐

(c)

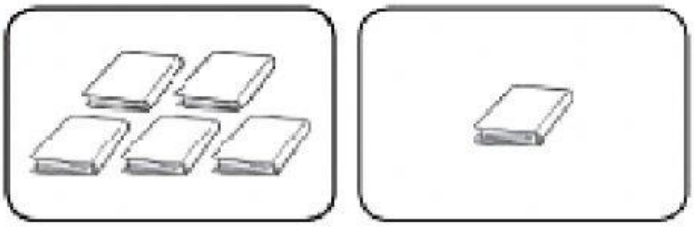

5 + 1 = ☐

(d)

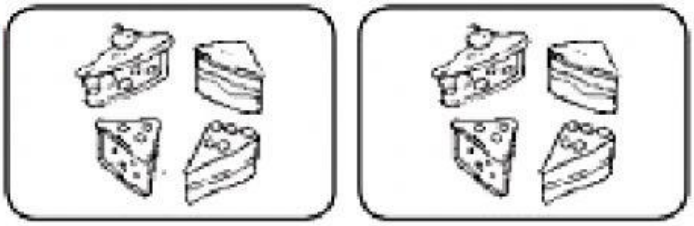

4 + 4 = ☐

(e)

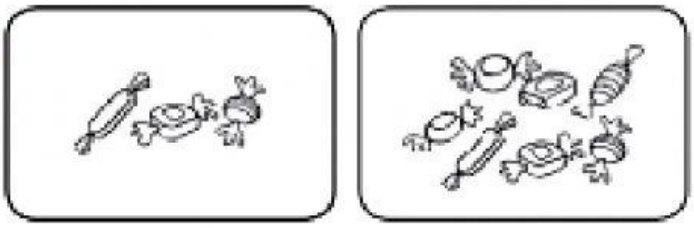

3 + 7 = ☐

LIVEWORKSHEETS