Sarasas Witaed Chonburi School

Bilingual Programme - Term 2/ 2022

Week 15 – February 7 to 11, 2022

Name: _____ **KG 3 /** _____

Subject: **Mathematics** **Student Number:** _____

ODD AND EVEN NUMBERS

Direction: Write **even** if it is an even number and **odd** if it is an odd number.

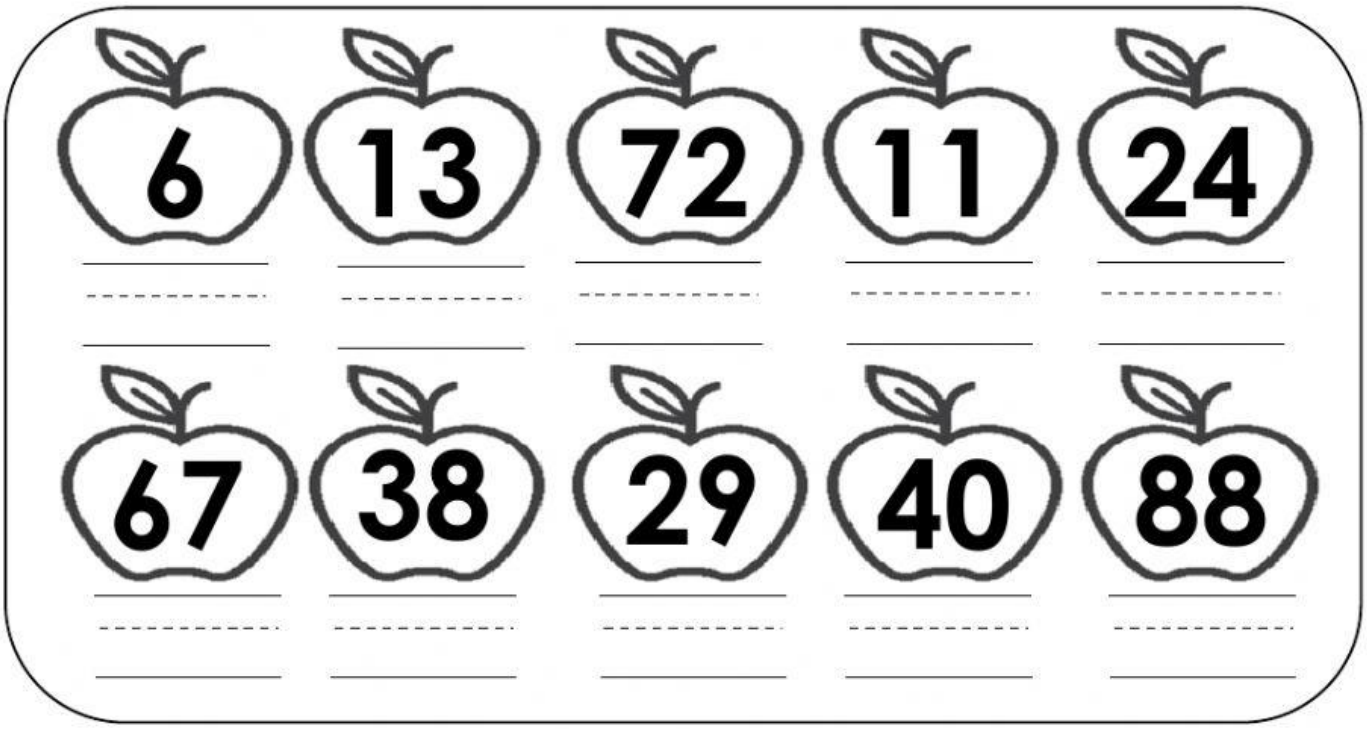

Direction: Tick the **EVEN** numbers.

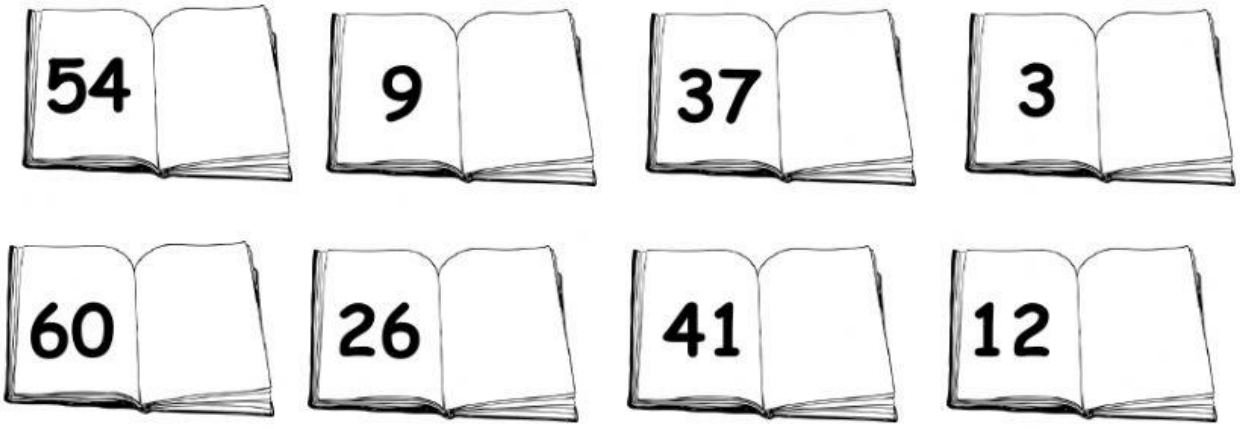

LIVEWORKSHEETS

EXPANDING NUMBERS UP TO 100

Directions: Write the number of tens and ones.

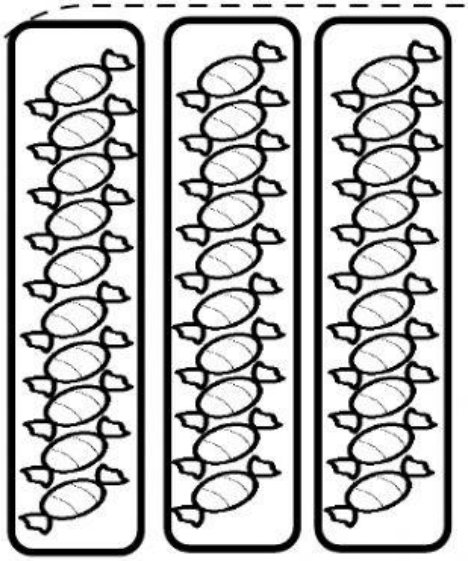

tens and ones =

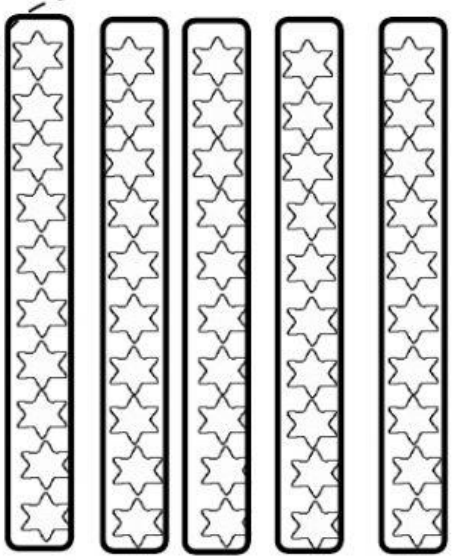

tens and ones =

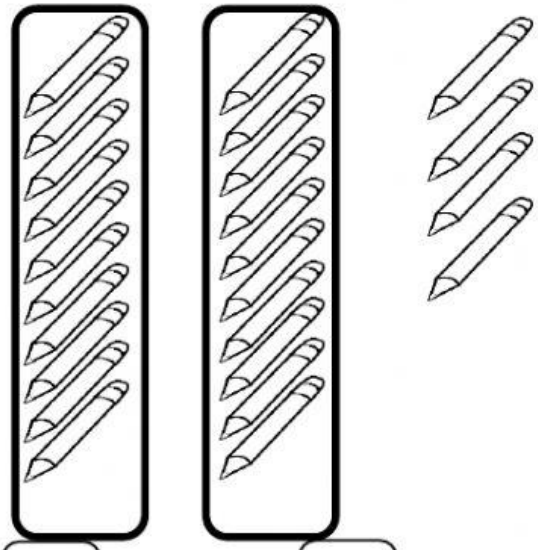

tens and ones =

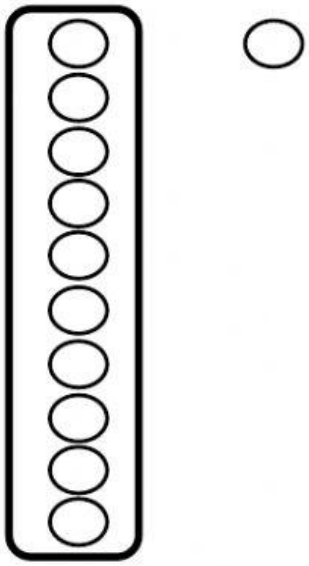

tens and ones =

LIVEWORKSHEETS