Name: _____

Adding

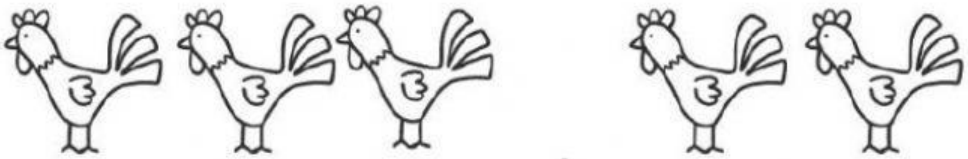

Count each set of objects on each line and write it.
Add them and write the sum in the box

\+ =

_____ _____ _____

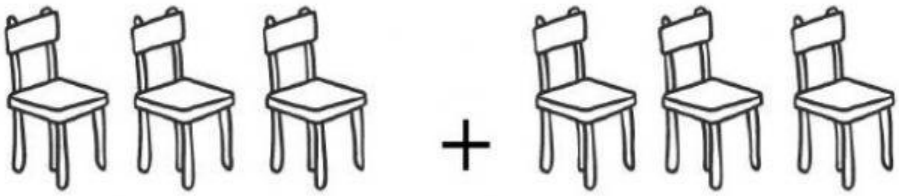

\+ =

_____ _____ _____

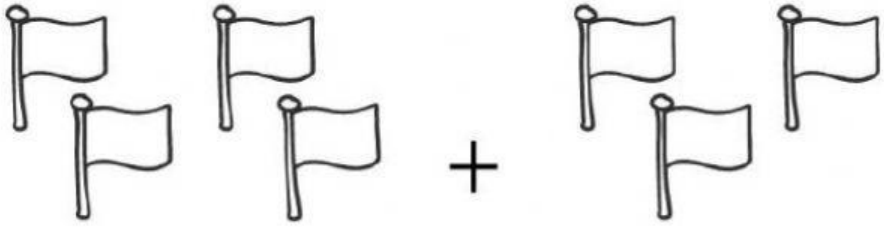

\+ =

_____ _____ _____

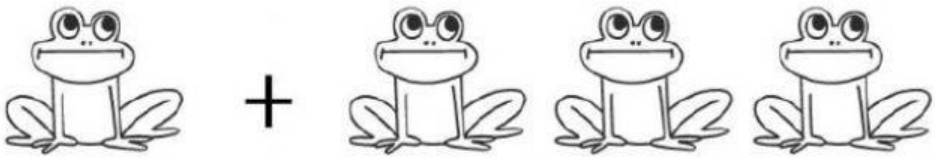

\+ =

_____ _____ _____

LIVEWORKSHEETS

Name: _____

Adding

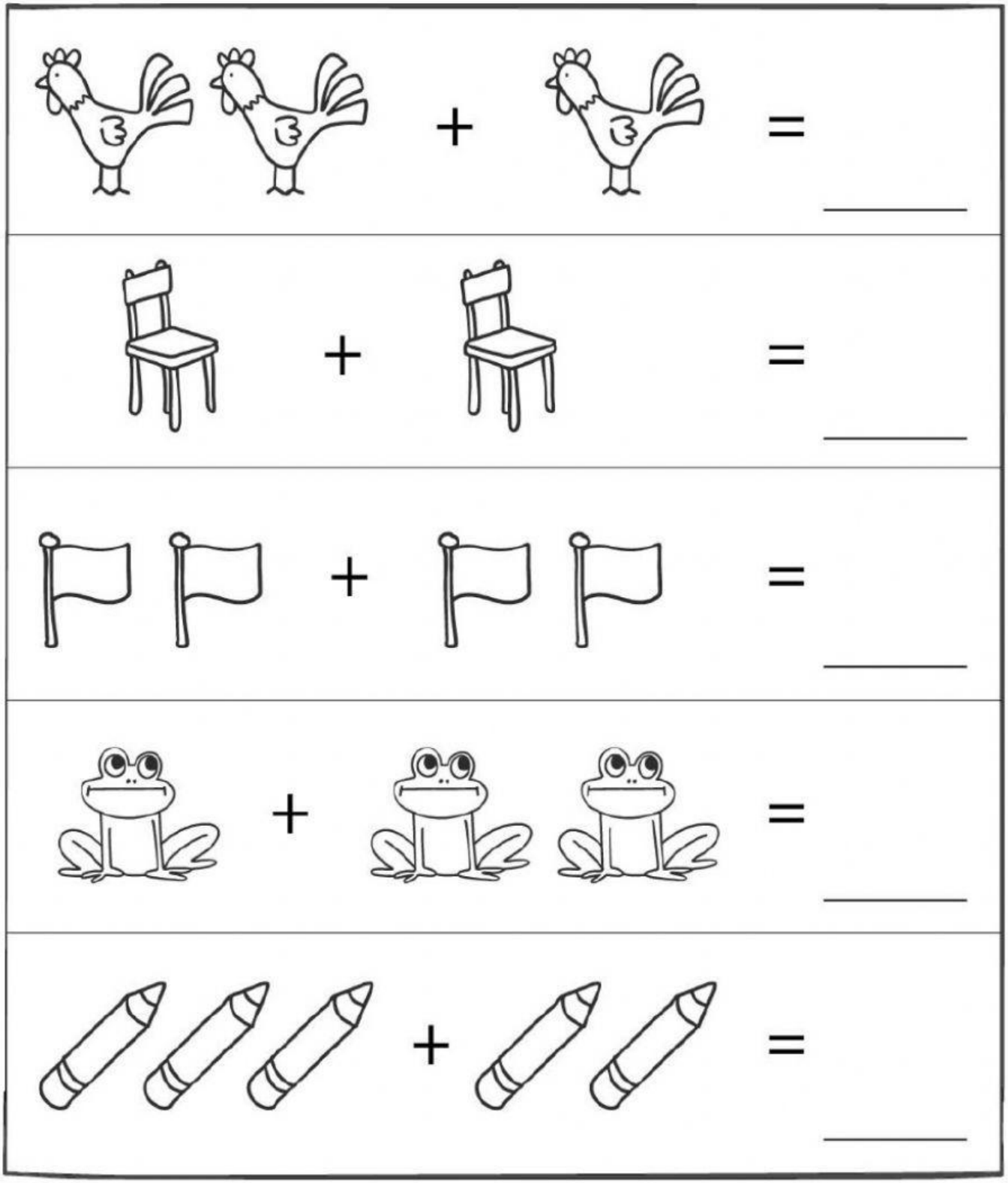

Count the two sets of objects on each line.
Write the sum (total number of objects) on the line.

LIVEWORKSHEETS