Year 1

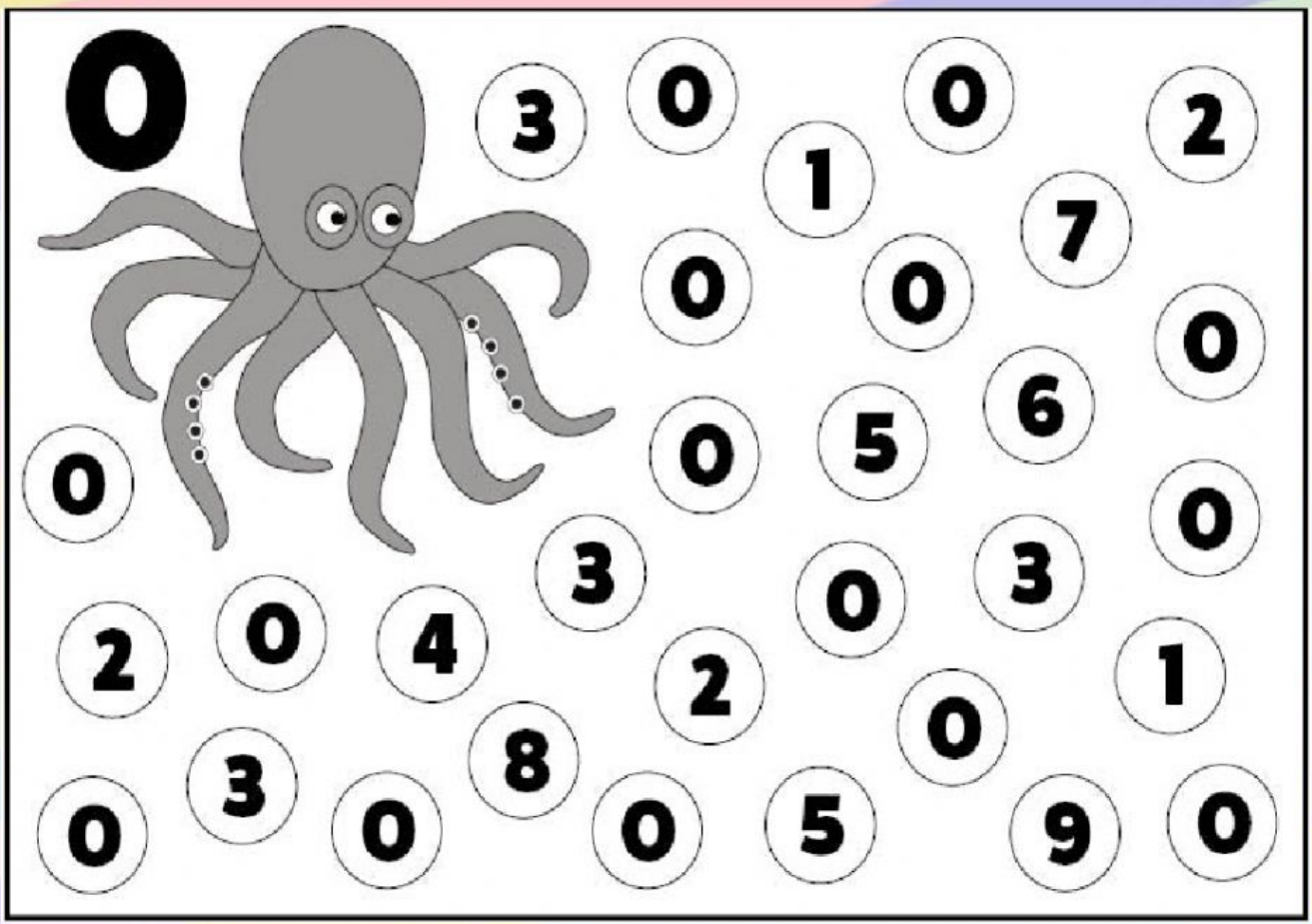

Watch the video

Let's find the number zero

RS/12122

LIVEWORKSHEETS

Learning the Concept of Zero

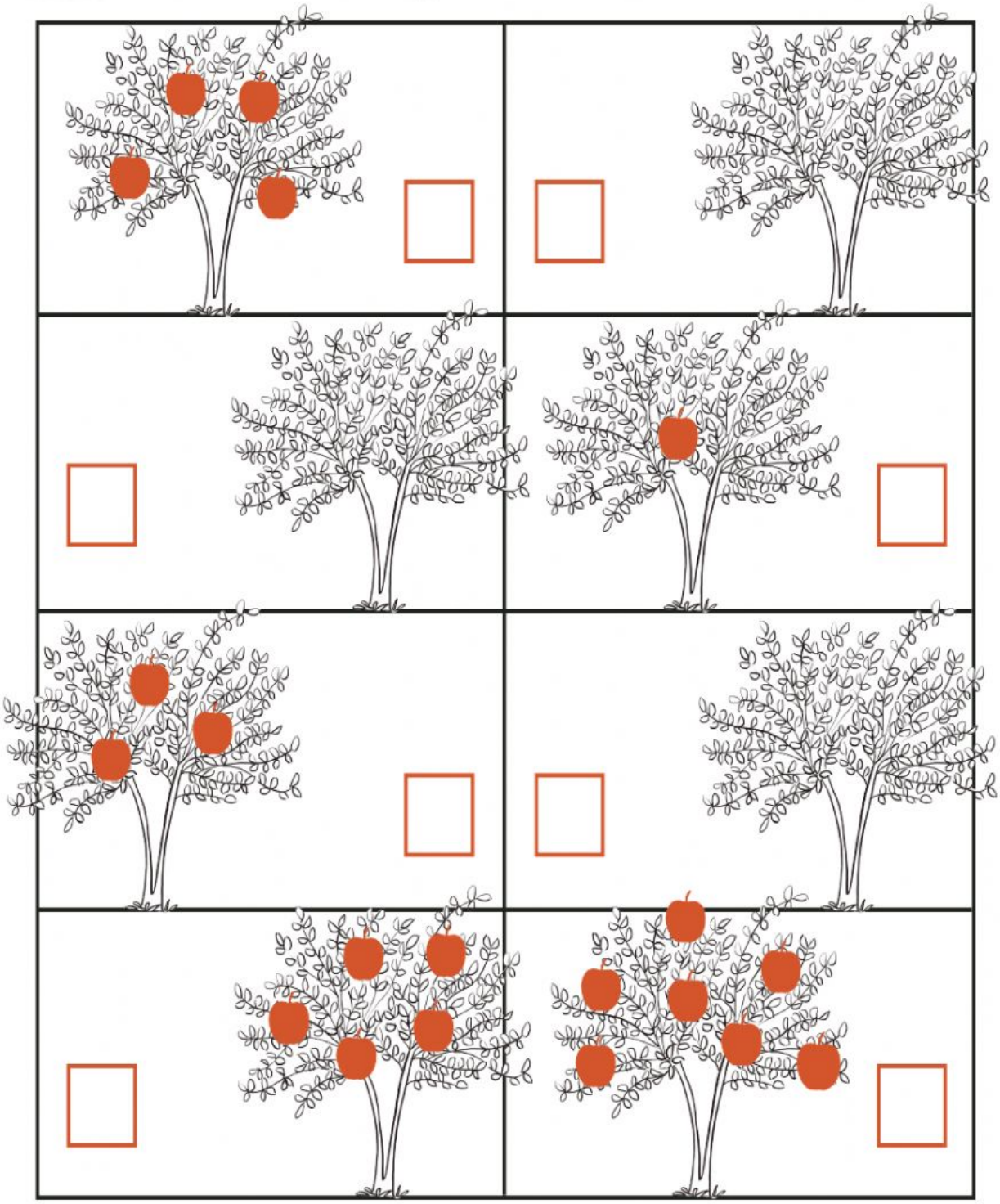

Directions: How many apples are on each tree? Write the number in the box. Select the trees that have 0 apples.

Education.com

Find worksheets, games, lessons & more at education.com/resources

© 2007 - 2022 Education.com

RS/12122

LIVEWORKSHEETS