SCRIVI LE COORDINATE DELLE FORME GEOMETRICHE PRESENTI IN TABELLA

	A	B	C	D	E	F	G
1	▲						
2						⬢	
3			⬠				
4							■
5				●			
6		□					
7					▲		

ESEMPIO

▲ = A , 1

⬠ =

■ =

□ =

⬢ =

▲ =

● =