INS VILADECAVALLS
Departament de Matemàtiques **1r ESO**

Nom i Cognoms: Data:

Curs i Grup:

TIPUS DE FRACCIONS

Completa la taula següent:

		Tipus de fracció	**Fracció**
1	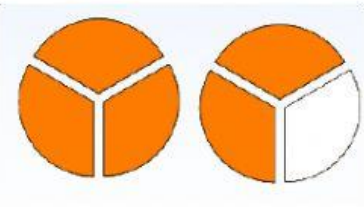	> 1	$\frac{5}{3}$
2	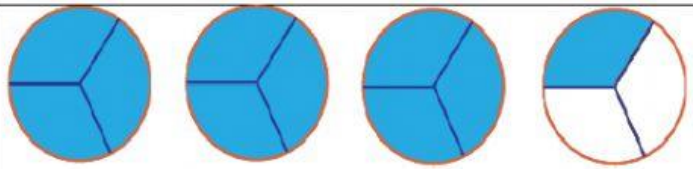	1	—
3	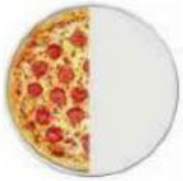	1	—
4	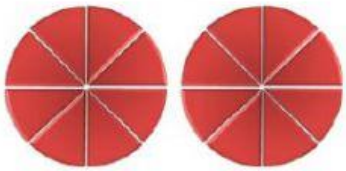	1	—
5	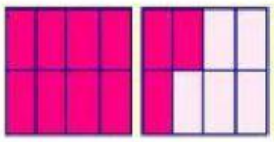	1	—
6	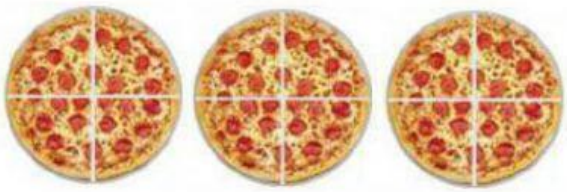	1	—

LIVEWORKSHEETS

		Tipus de fracció	Fracció
7	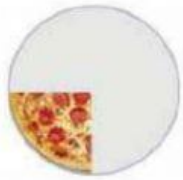	1	—
8	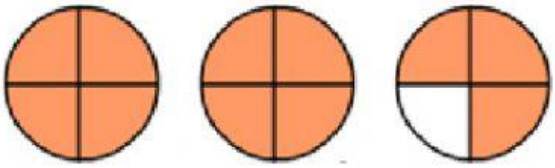	1	—
9	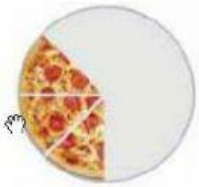	1	—
10	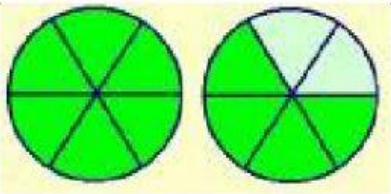	1	—
11	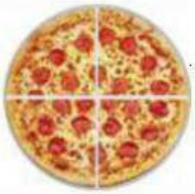	1	—
12	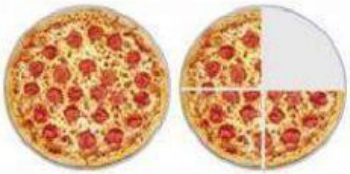	1	—

LIVEWORKSHEETS