3 How many 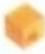 are there?

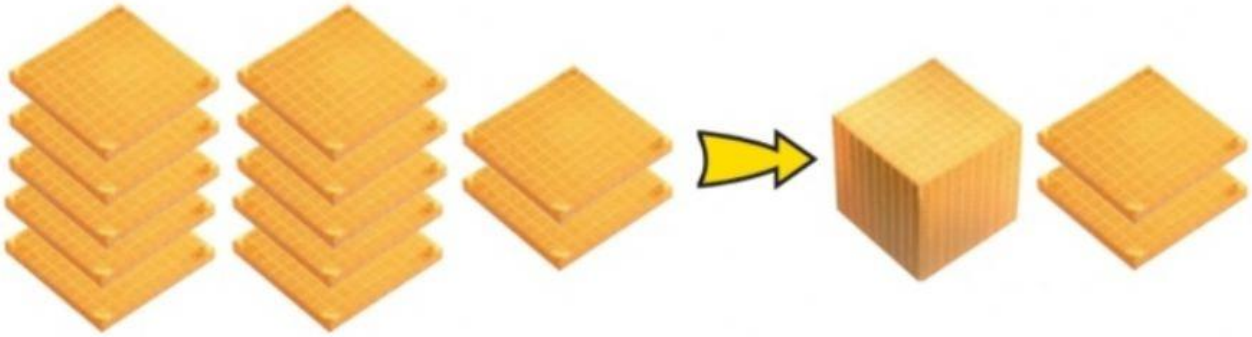

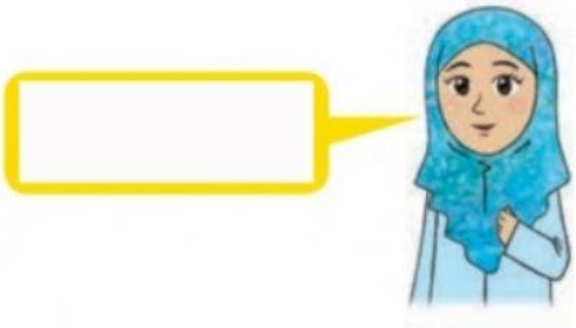

4 How many 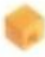 are there?

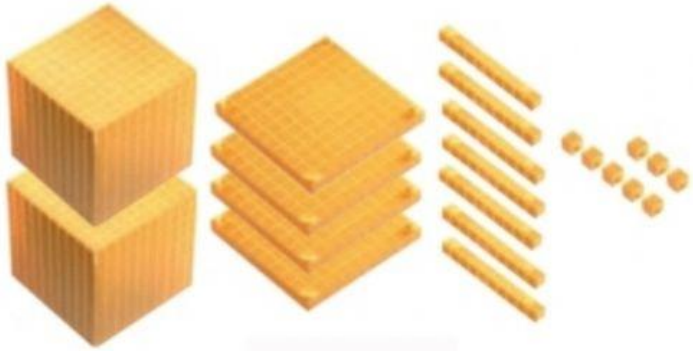

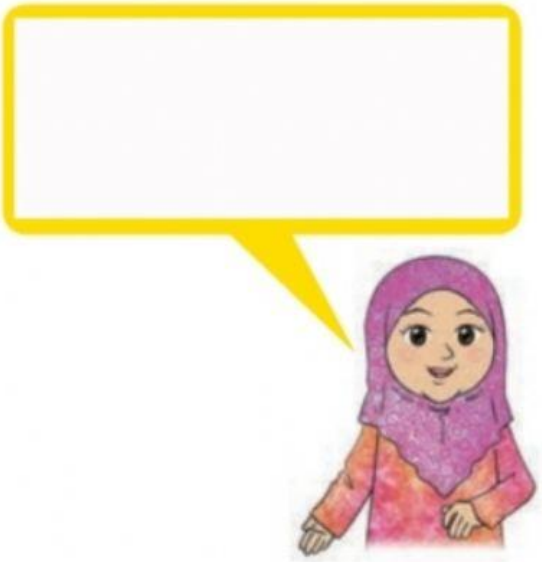

5 How many 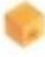 are there?

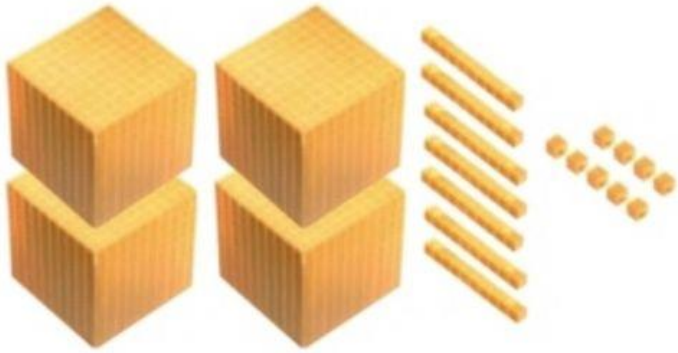

In words:

In numbers:

LIVEWORKSHEETS