TAREA

Nombre:

1.

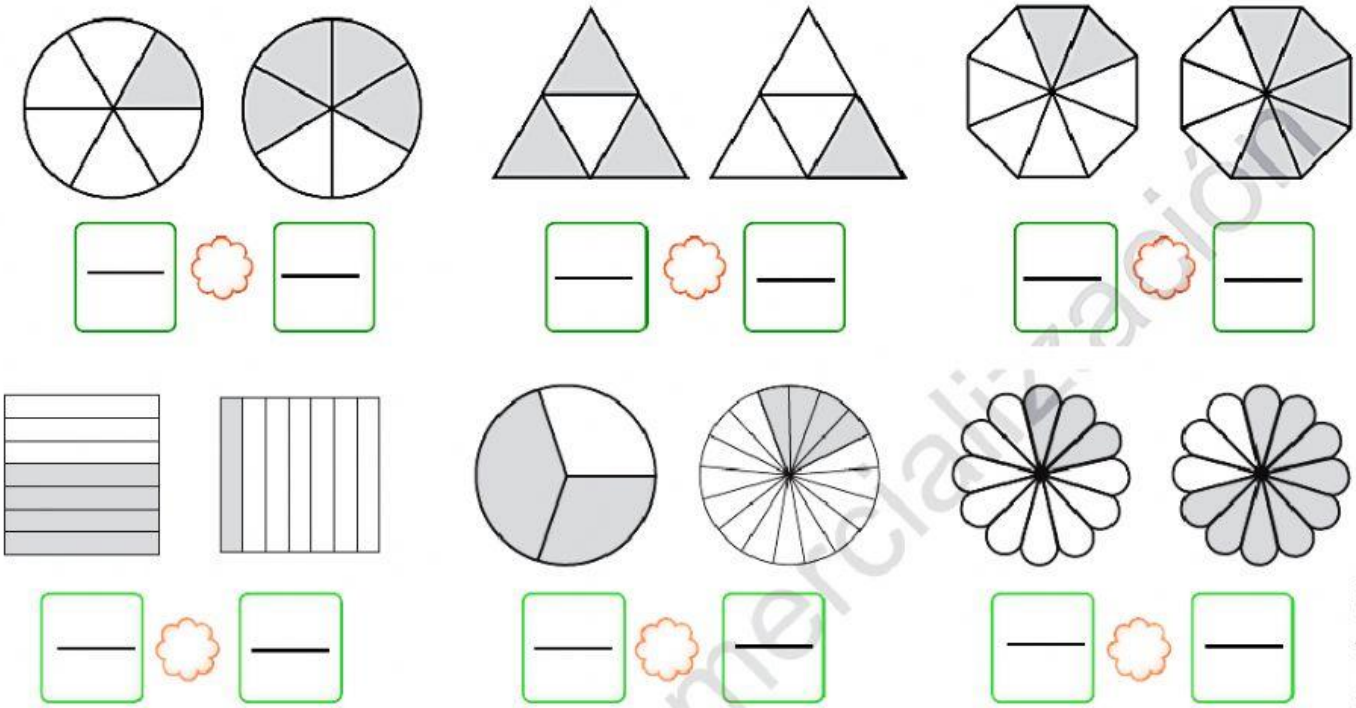

Escribe las fracciones representadas. Luego, coloca los signos >,< o =, según corresponda.

2. Determinar cuál de los siguientes signos le corresponde a cada ejercicio: >,< o =.

$\frac{15}{23}$ ❀ $\frac{81}{6}$ $\frac{91}{100}$ ❀ $\frac{99}{100}$ $\frac{71}{99}$ ❀ $\frac{101}{5}$

$1\frac{3}{5}$ ❀ $1\frac{1}{3}$ $\frac{12}{5}$ ❀ $\frac{11}{7}$

LIVEWORKSHEETS

3. Ordena de mayor a menor cada grupo de fracciones.

a) $\frac{2}{3}, \frac{8}{3}, \frac{19}{3}, \frac{5}{3}, \frac{1}{3}, \frac{31}{3}, \frac{7}{3}$

— > — > — > — > — > — > —

b) $\frac{3}{9}, \frac{1}{9}, \frac{14}{9}, \frac{5}{9}, \frac{7}{9}, \frac{11}{9}, \frac{37}{9}$

— > — > — > — > — > — > —

LIVEWORKSHEETS