Fossils

Q1:

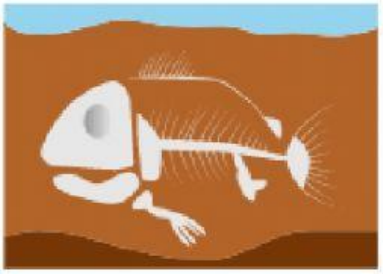

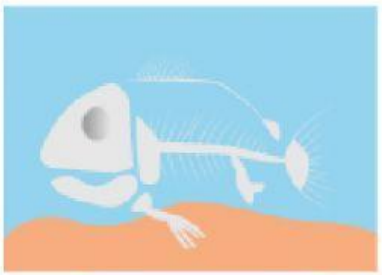

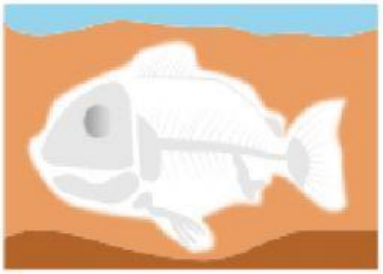

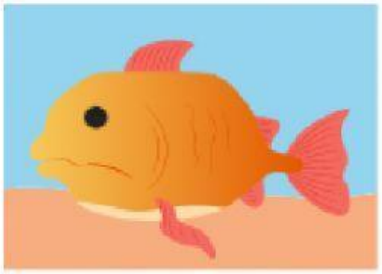

Put the following pictures in the correct order:

1 2 3 4

Q2:

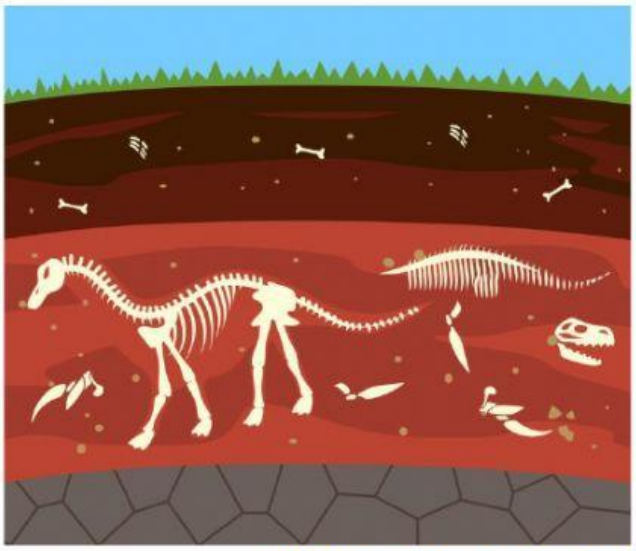

Label the oldest and the newest layers.

LIVEWORKSHEETS