ELAPSED TIME

Grade 5

Work out the elapsed time between the times on the two clocks.

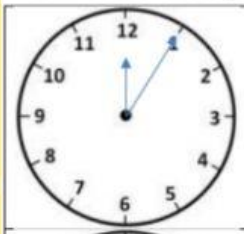
TO
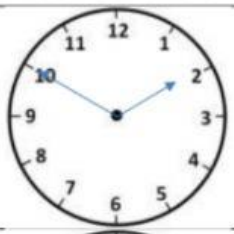
___ hours ____ minutes

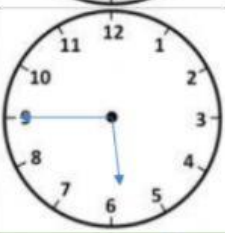
TO
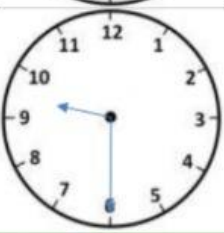
___ hours ____ minutes

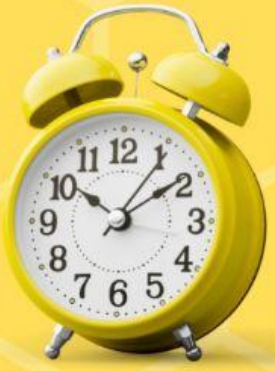

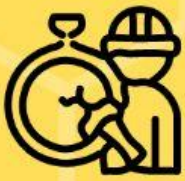

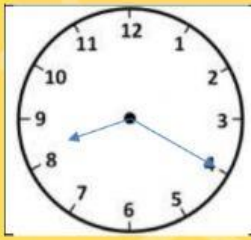
TO
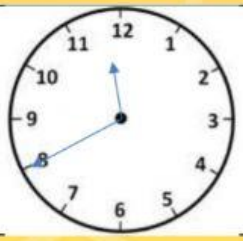
___ hours ____ minutes

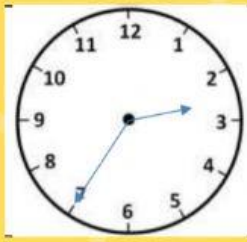
TO
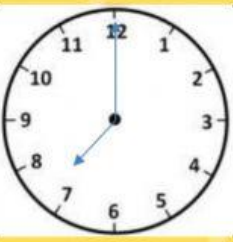
___ hours ____ minutes

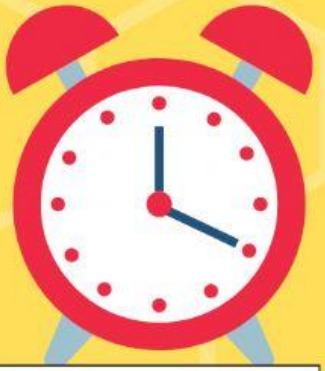

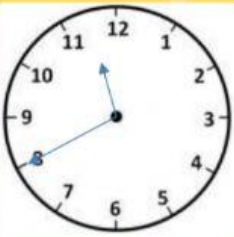
TO
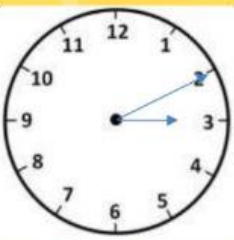
___ hours ____ minutes

AccacadeMY
-It's a place to ace-

GOOD TIMES

LIVEWORKSHEETS