Who is the impostor?

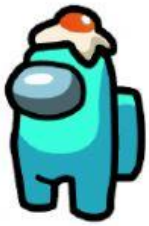		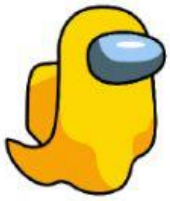		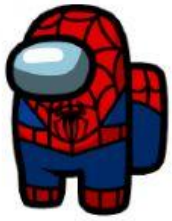
10	**-**	**3**	**=**	**7**

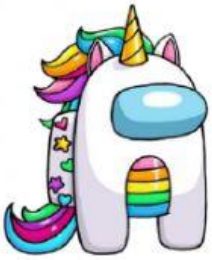		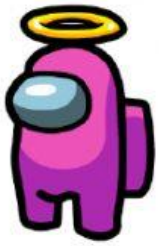		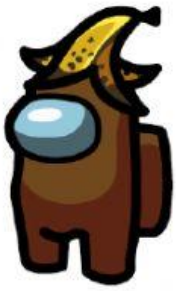
5	**+**	4	=	9

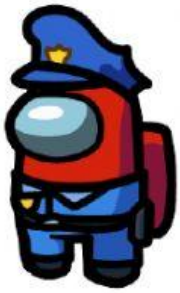		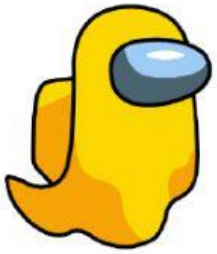		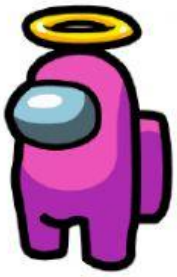
7	**-**	**3**	**=**	**4**

LIVEWORKSHEETS

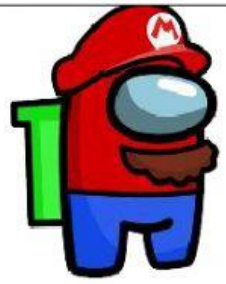		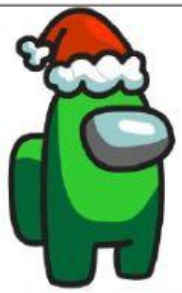		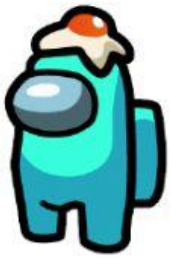
9	+	1	=	10

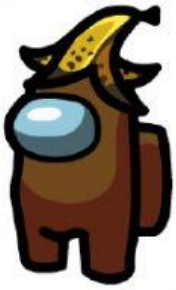		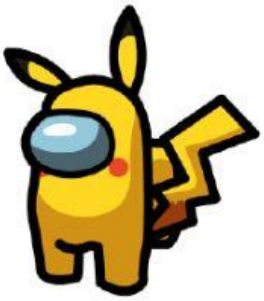		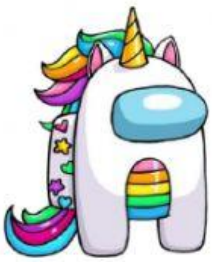
6	-	3	=	3

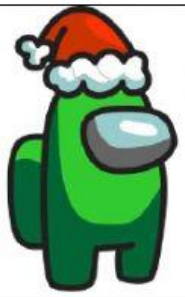		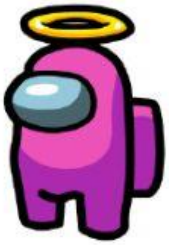		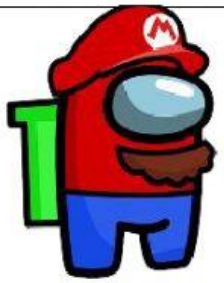
5	+	4	=	9

LIVEWORKSHEETS