Escribe la fracción, el porcentaje y el número decimal.

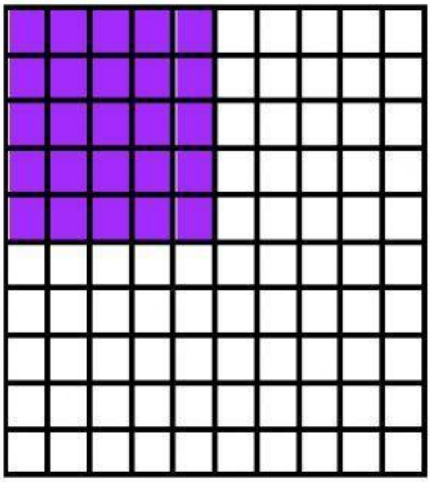

$\frac{\quad}{100} =$ $\qquad \% = 0{,}25$

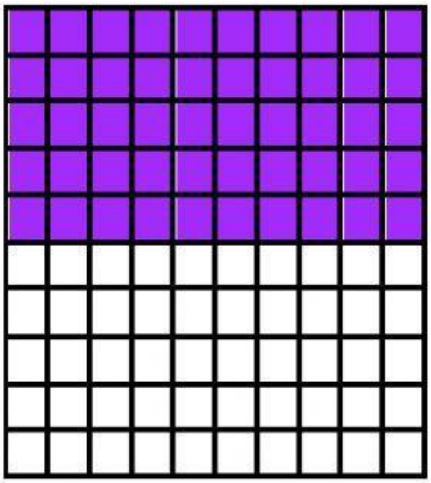

$\frac{\quad}{100} =$ $\qquad \% =$

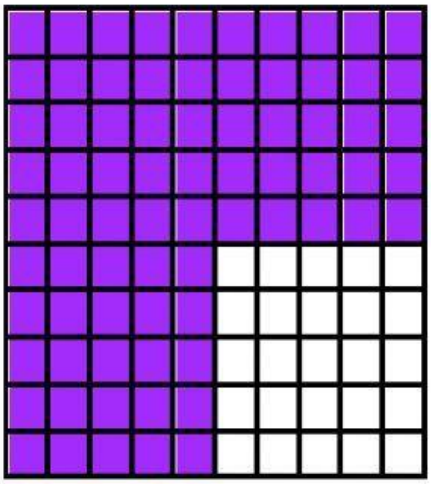

$\frac{\quad}{100} =$ $\qquad \% =$