Name _____

Horizontal Addition

Count the shapes in each box. Print the answer under the line.

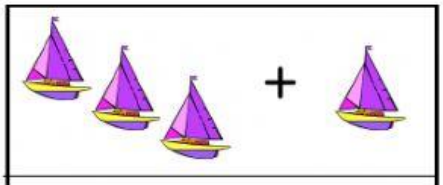

3 + 1 = ____

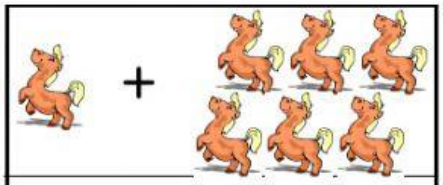

1 + 6 = ____

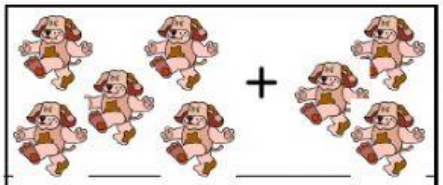

5 + 3 = ____

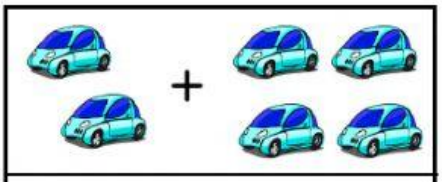

2 + 4 = ____

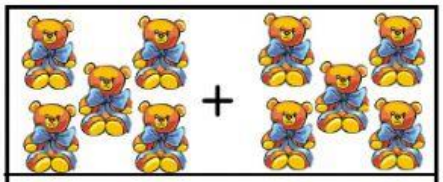

5 + 5 = ____

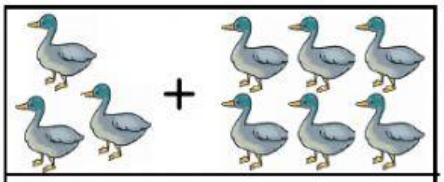

3 + 6 = ____

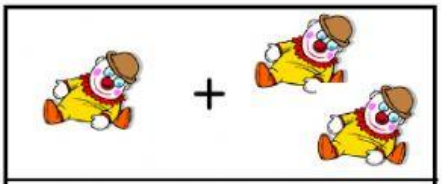

1 + 2 = ____

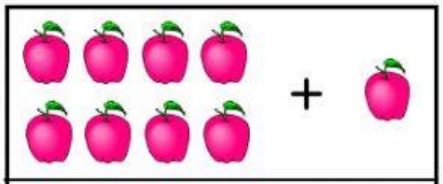

8 + 1 = ____

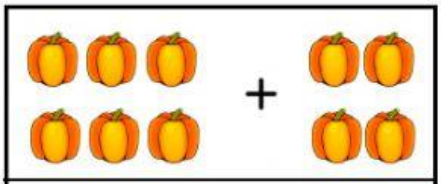

6 + 4 = ____

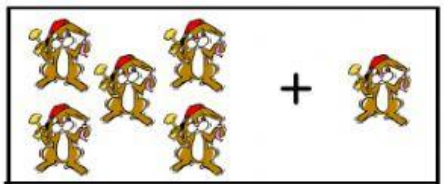

5 + 1 = ____

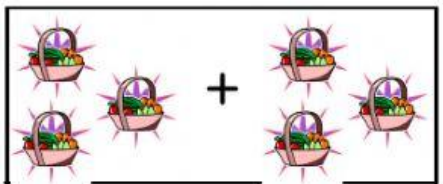

3 + 3 = ____

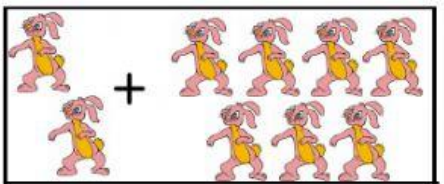

2 + 7 = ____

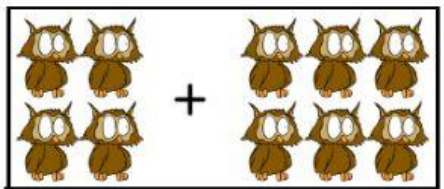

4 + 6 = ____

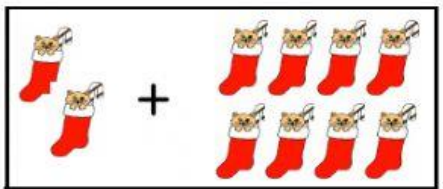

2 + 8 = ____

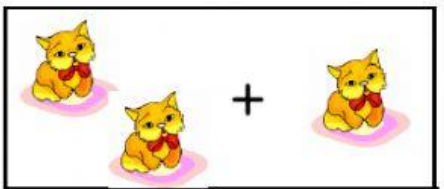

2 + 1 = ____

Copyright© 2014 SchoolExpress

LIVEWORKSHEETS