Menghitung Jumlah Hewan

Hitunglah jumlah hewan yang ada di bawah ini dengan tepat!

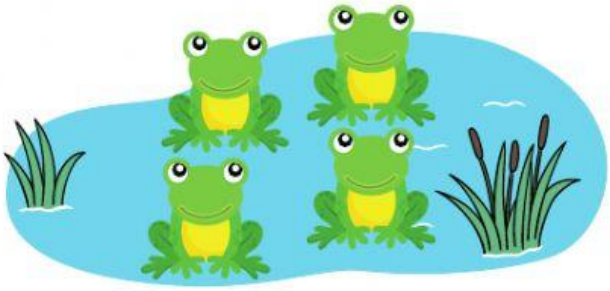

1 3 4

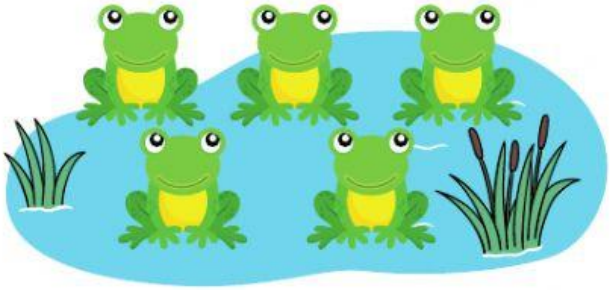

2 5 4

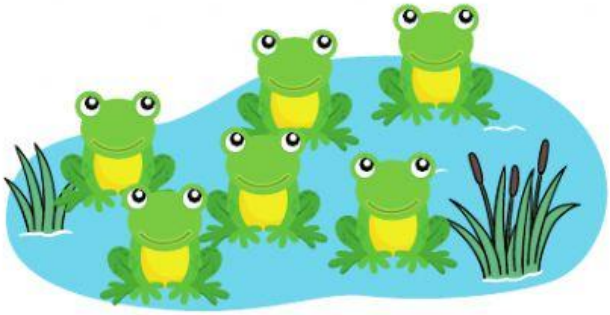

6 5 3

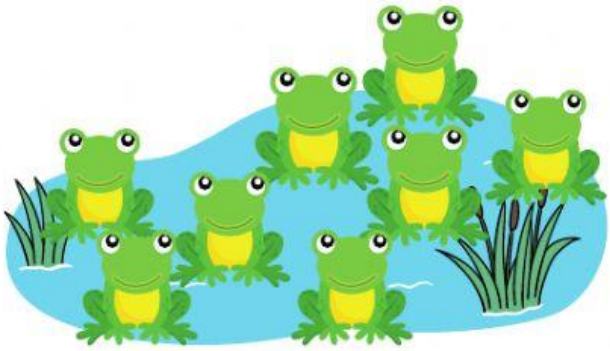

7 6 8

LIVEWORKSHEETS

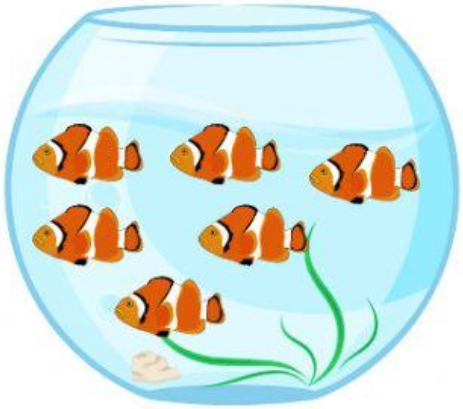

6 3 2

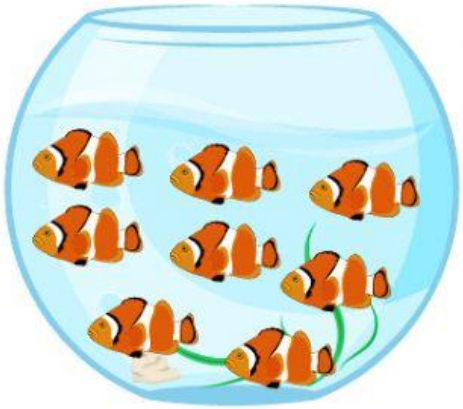

8 7 4

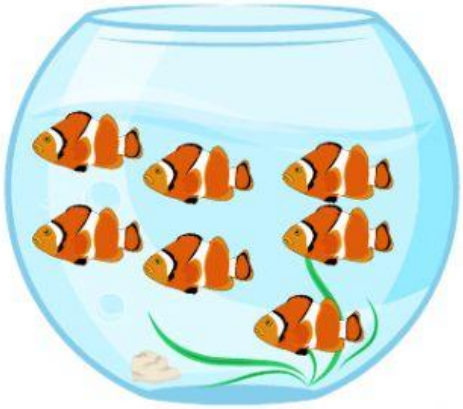

6 5 7

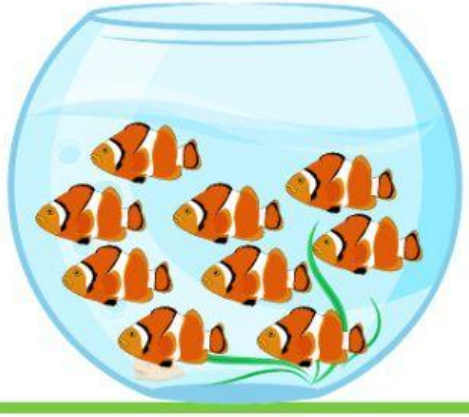

9 4 8

LIVEWORKSHEETS

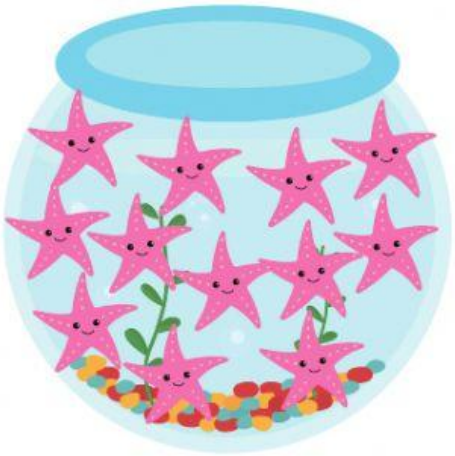

11 10 12

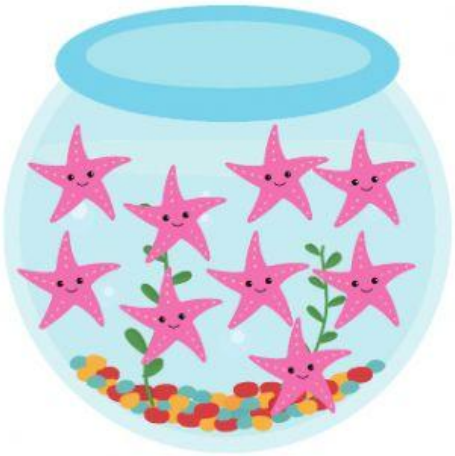

9 11 8

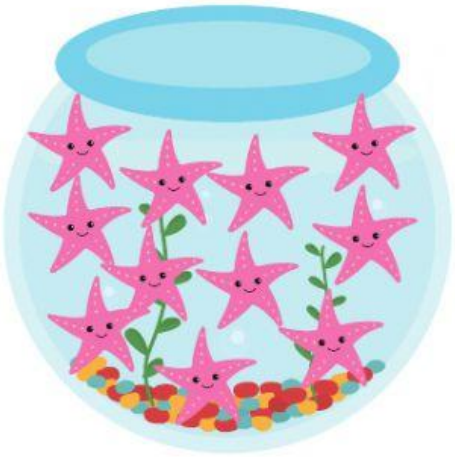

12 9 11

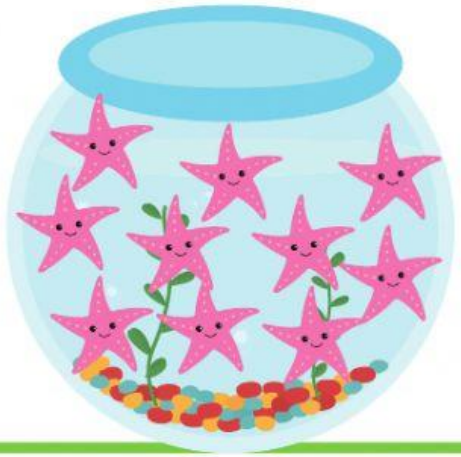

10 9 11

LIVEWORKSHEETS