Good Seed Christian Bilingual School
Math Exam I Partial 3rd Part
1st Grade

Name: _____ Date: Nov. 24· 20210
30 points.

I. Listen to the audio and choose the correct answer.

h

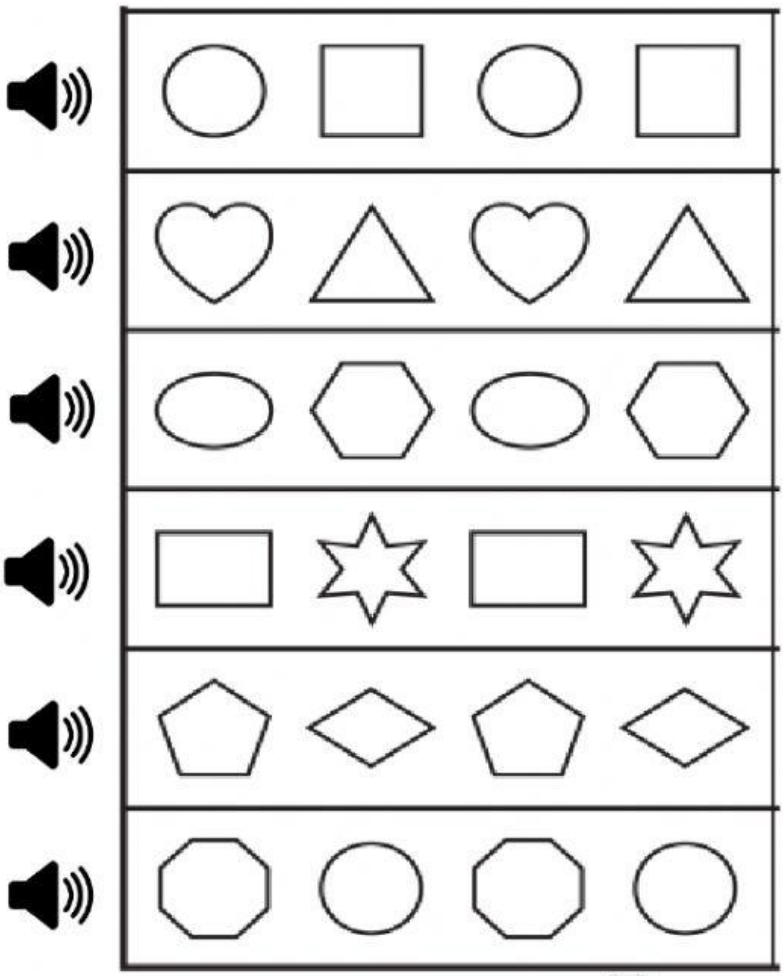

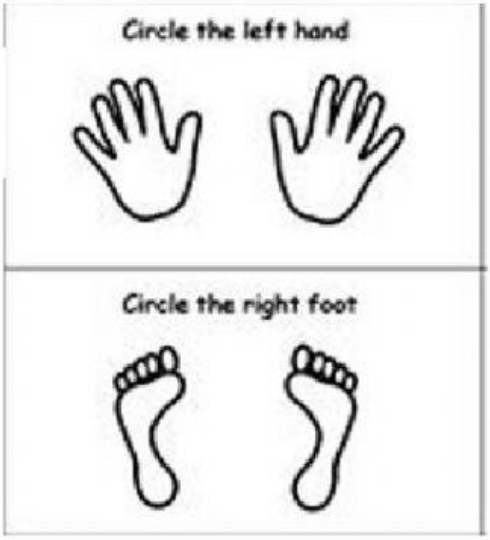

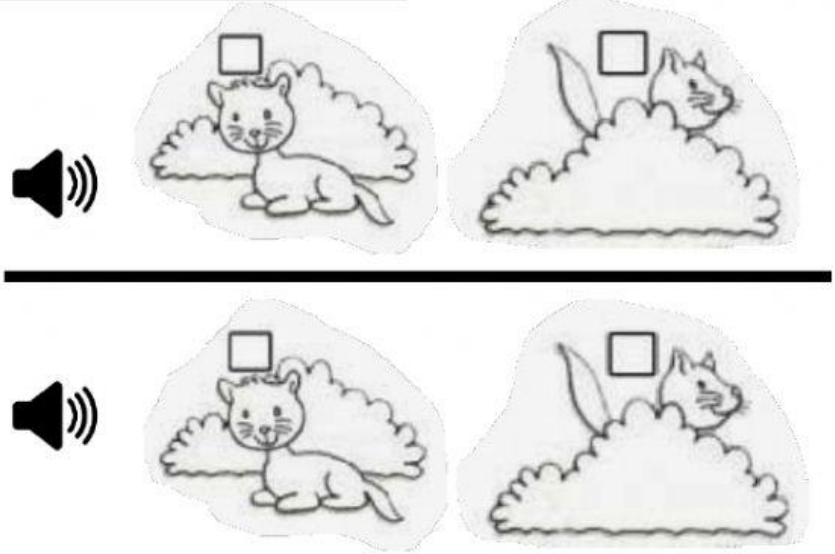

LIVEWORKSHEETS