¿CUÁNTOS HAY?

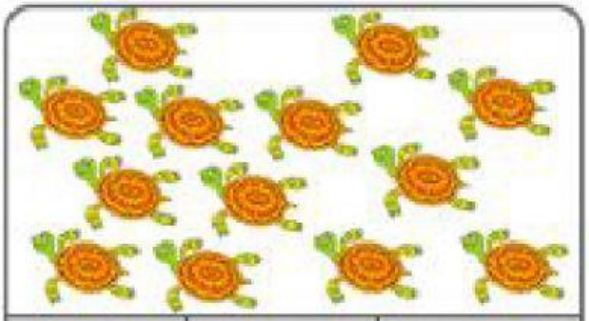

13	14	15

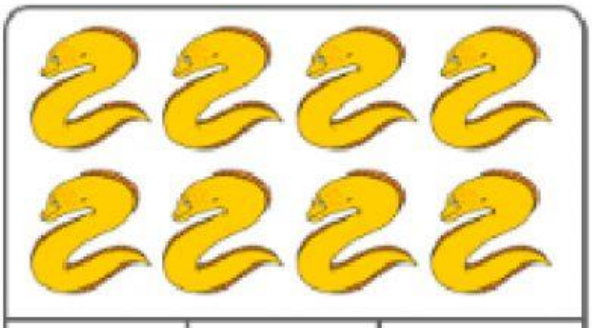

8	4	6

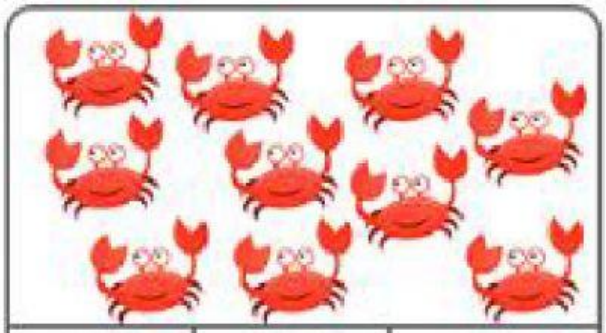

10	11	9

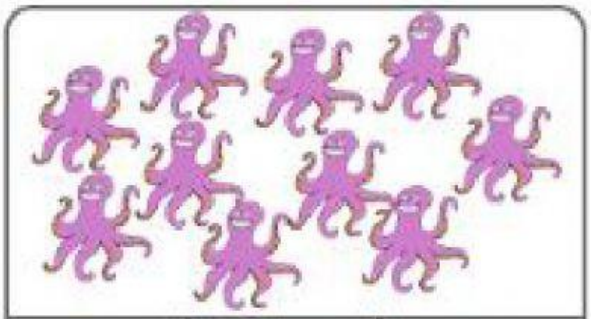

12	10	8

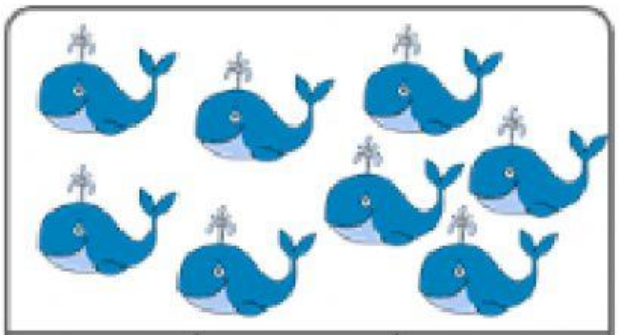

9	10	8

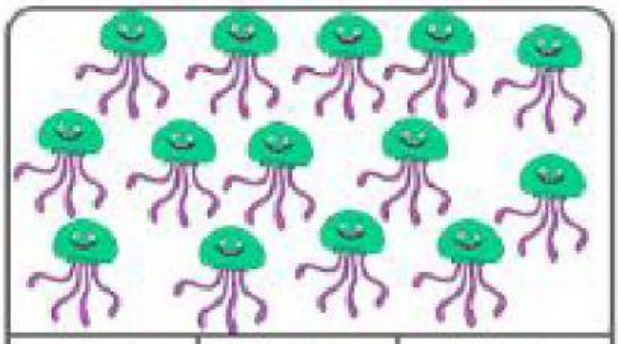

12	16	14

LIVEWORKSHEETS