Wat Khien Khet School
(MEP Prathom 1)
Math Homework (Length)

Name: _____ Number: _____

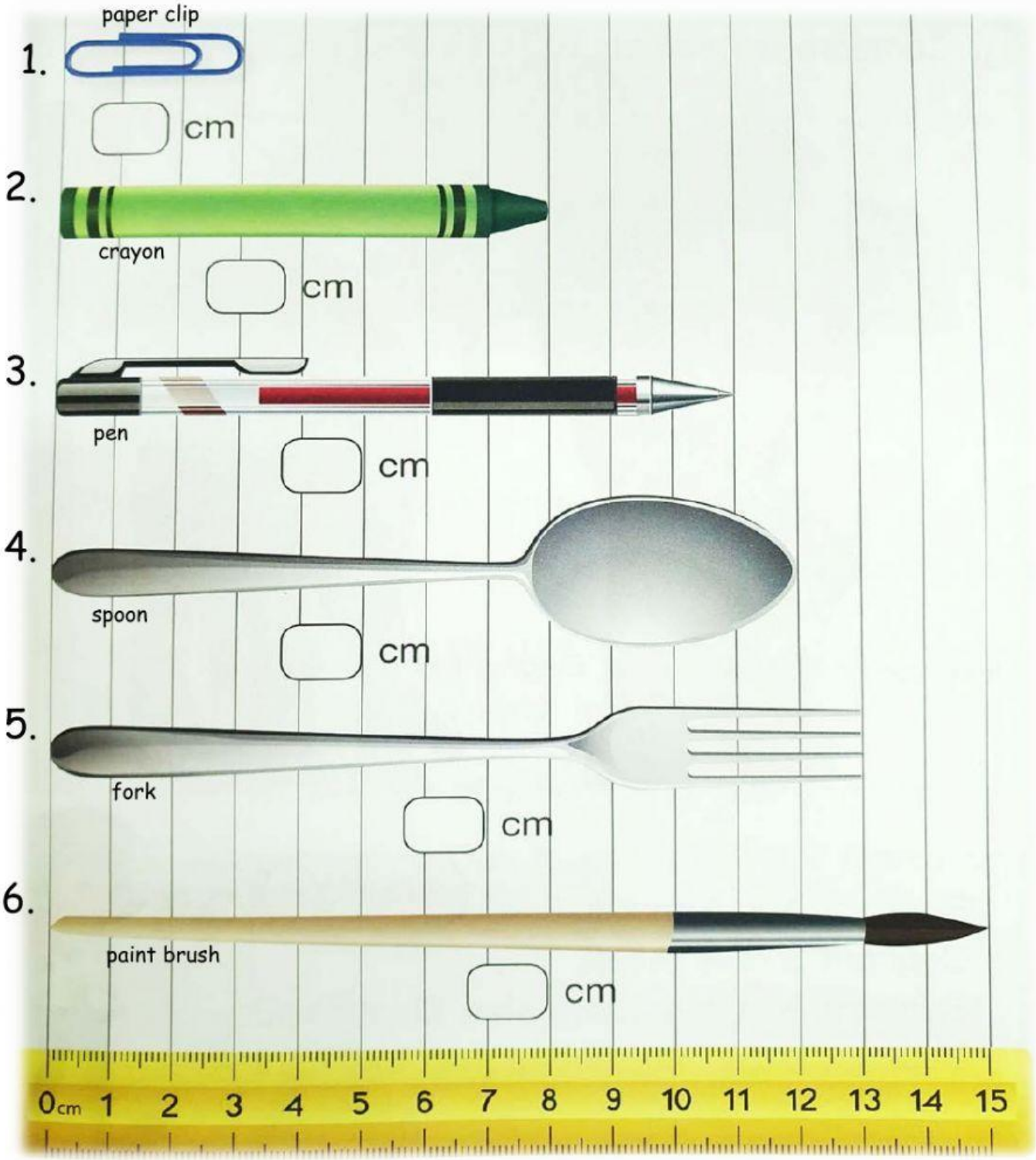

A. Direction: Write the length of each objects.

LIVEWORKSHEETS

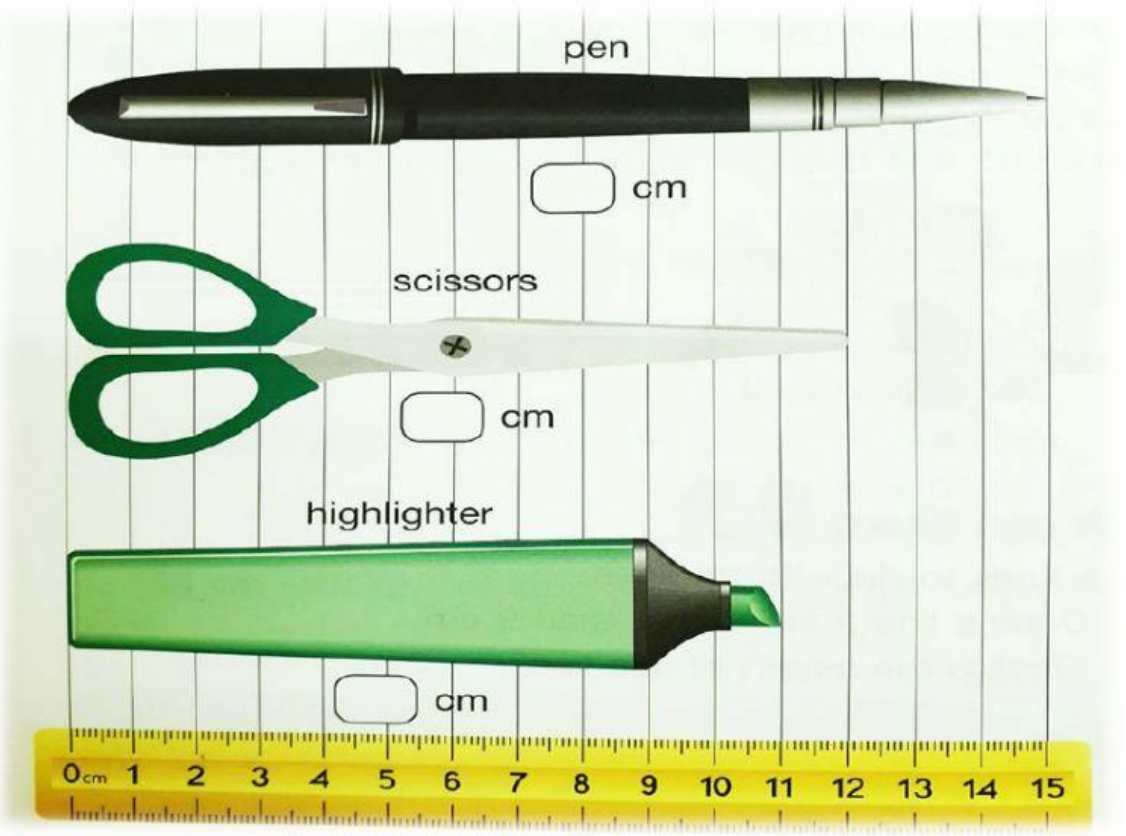

B. Direction: Write the length of each object and answer the following question below.

(a) Which object is the ***longest***?

= _____

(b) Which object is the ***shortest***?

= _____

(c) Pen is **(longer , shorter)** than the highlighter.

(d) The length of scissors is _____ **cm.**

(e) The length of pen is _____ **cm.**

(f) The scissors is _____ **cm** *shorter* than the pen. 15 cm - 12cm = **3cm** ☺

LIVEWORKSHEETS

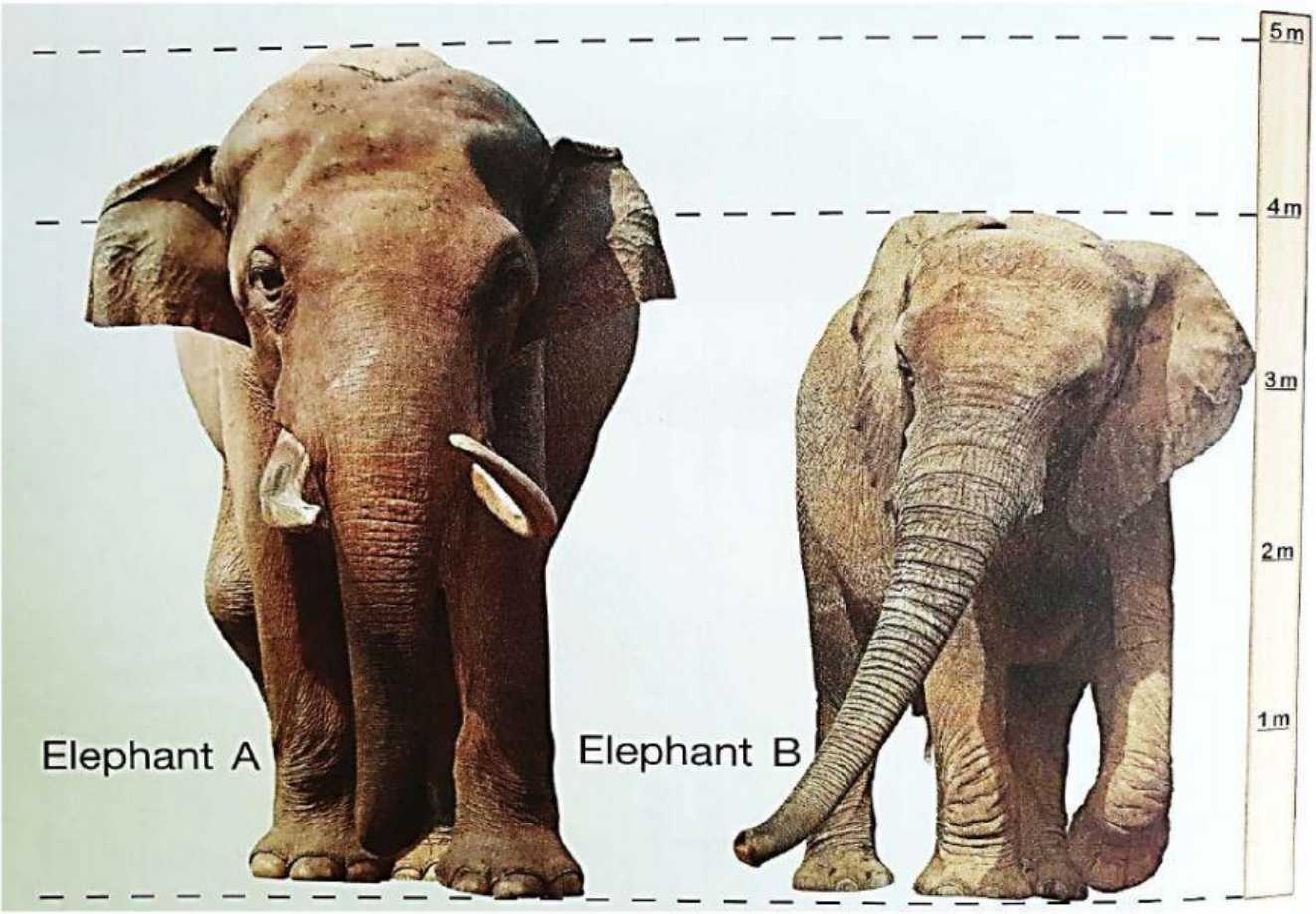

C. **Direction: Compare the heights of the elephants.**

13. Elephant A is _____ **m** tall.

14. Elephant B is _____ **m** tall.

15. Elephant A is 1m **(taller , shorter)** *than* Elephant B.

16. Elephant B is 1m **(taller , shorter)** *than* Elephant A.

LIVEWORKSHEETS