University of Hyderabad Campus School

Class – 3 : Mathematics

Chapter- 9 **Topic: How many times?**

Name of the Student: **Class & Section:**

I) Look at the picture and answer :

1) 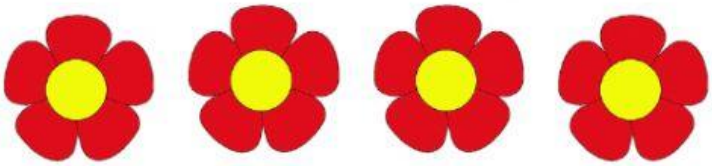

Number of flowers = 4

Number of petals in each flower = 5

Total number of petals = 5+5+5+5

= 4 times 5

= 4 x 5 = 20

2) 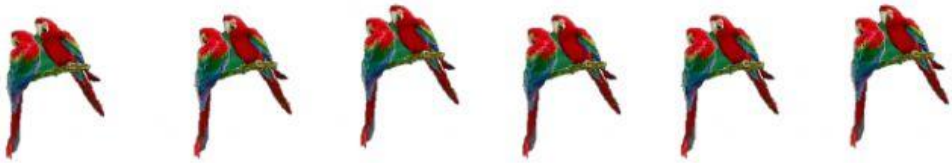

Number of birds on each branch =

Number of branches =

Total number of birds =

3) 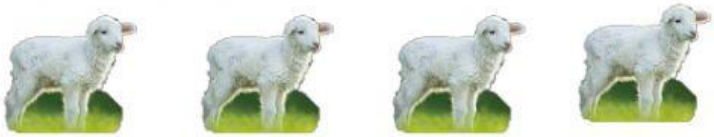

Number of goats =

Number of legs for each goat =

Total number of legs=

LIVEWORKSHEETS

II) Match the following:

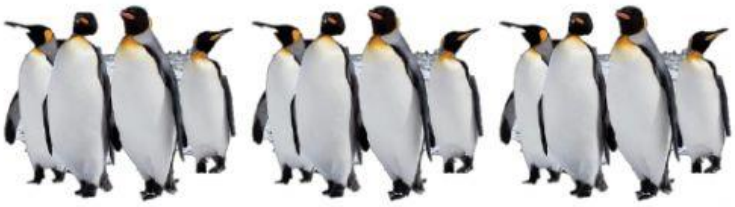

3 x 10 = 30

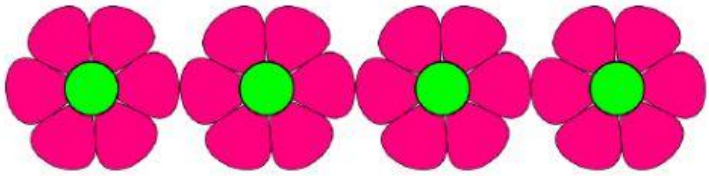

2 x 9 = 18

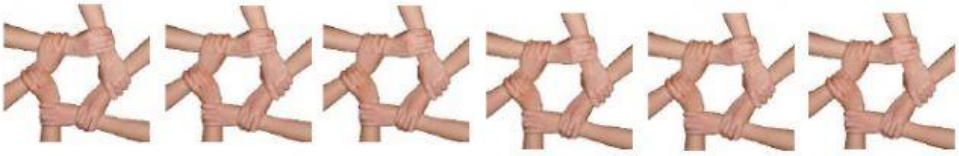

5 x 8 = 40

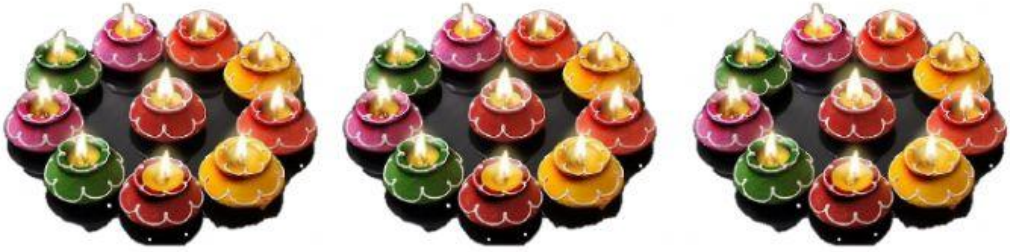

3x 4 = 12

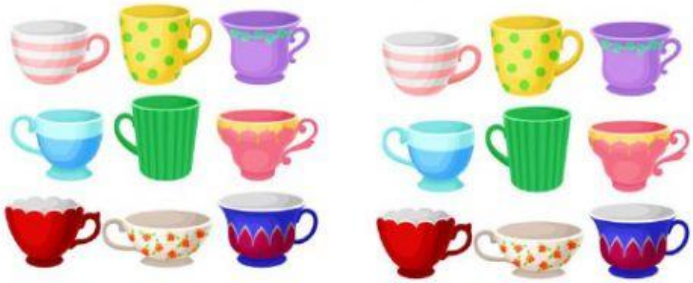

4 x 6 = 24

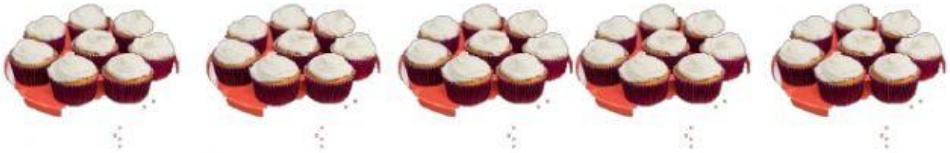

6 x 6 = 36

LIVEWORKSHEETS

III) Fill the missing numbers. (See the example)

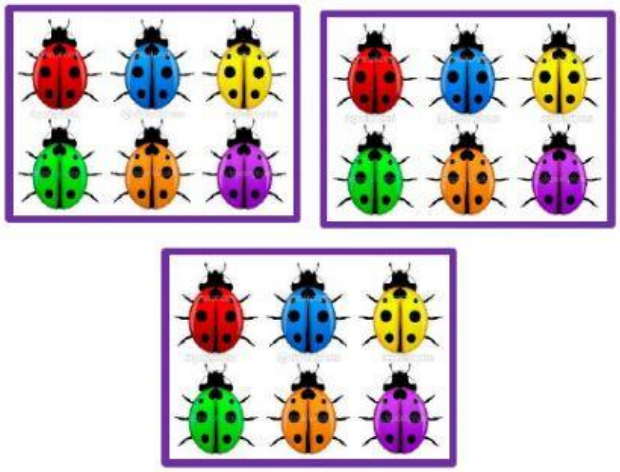

6 + 6 + 6 = 18

3 x 6 = 18

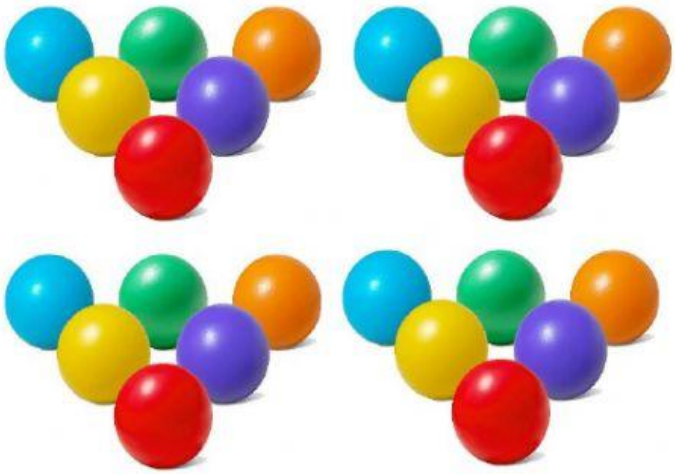

+ + + =

x =

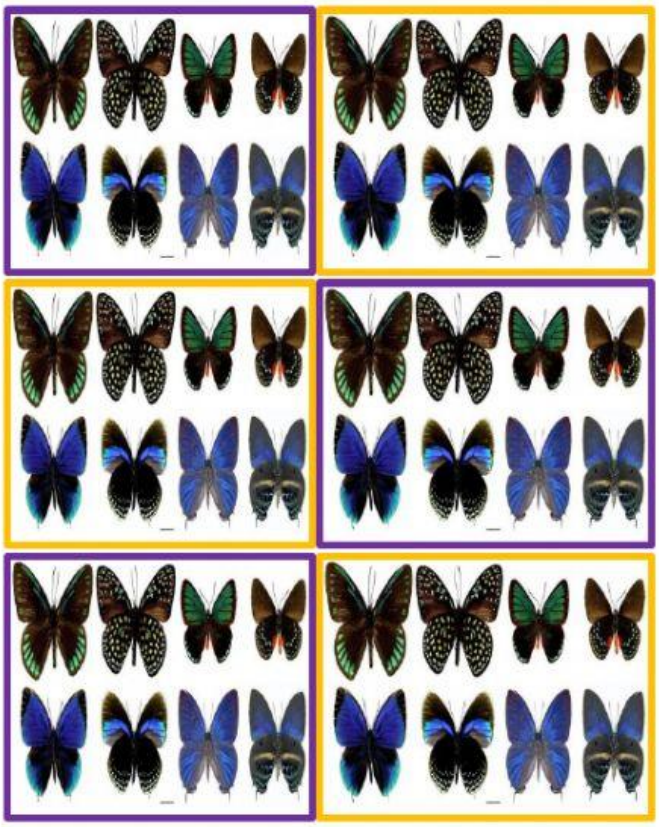

+ + + + + =

x =

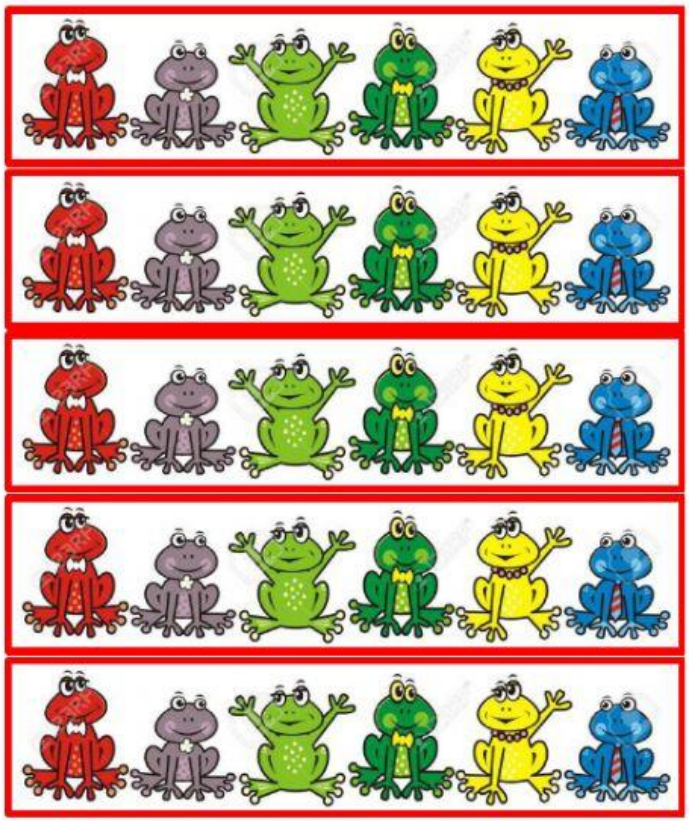

+ + + + + =

x =

LIVEWORKSHEETS