Count Money – Notes and Coins

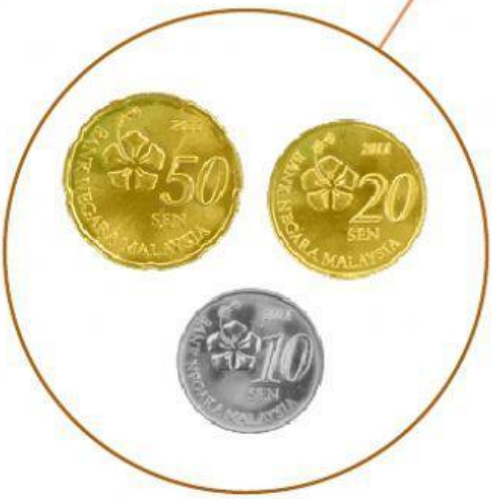

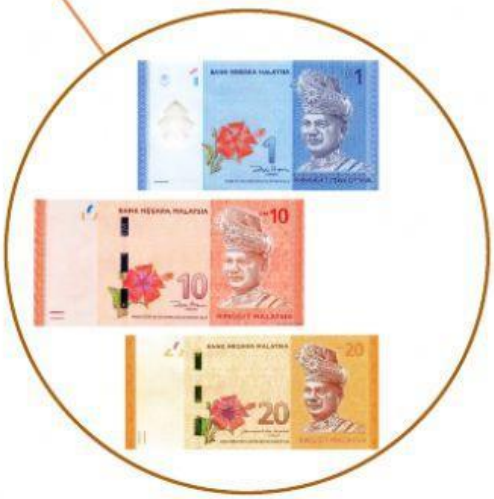

1(a) Complete the part-whole models.

RM _____

LIVEWORKSHEETS

Count Money – Notes and Coins

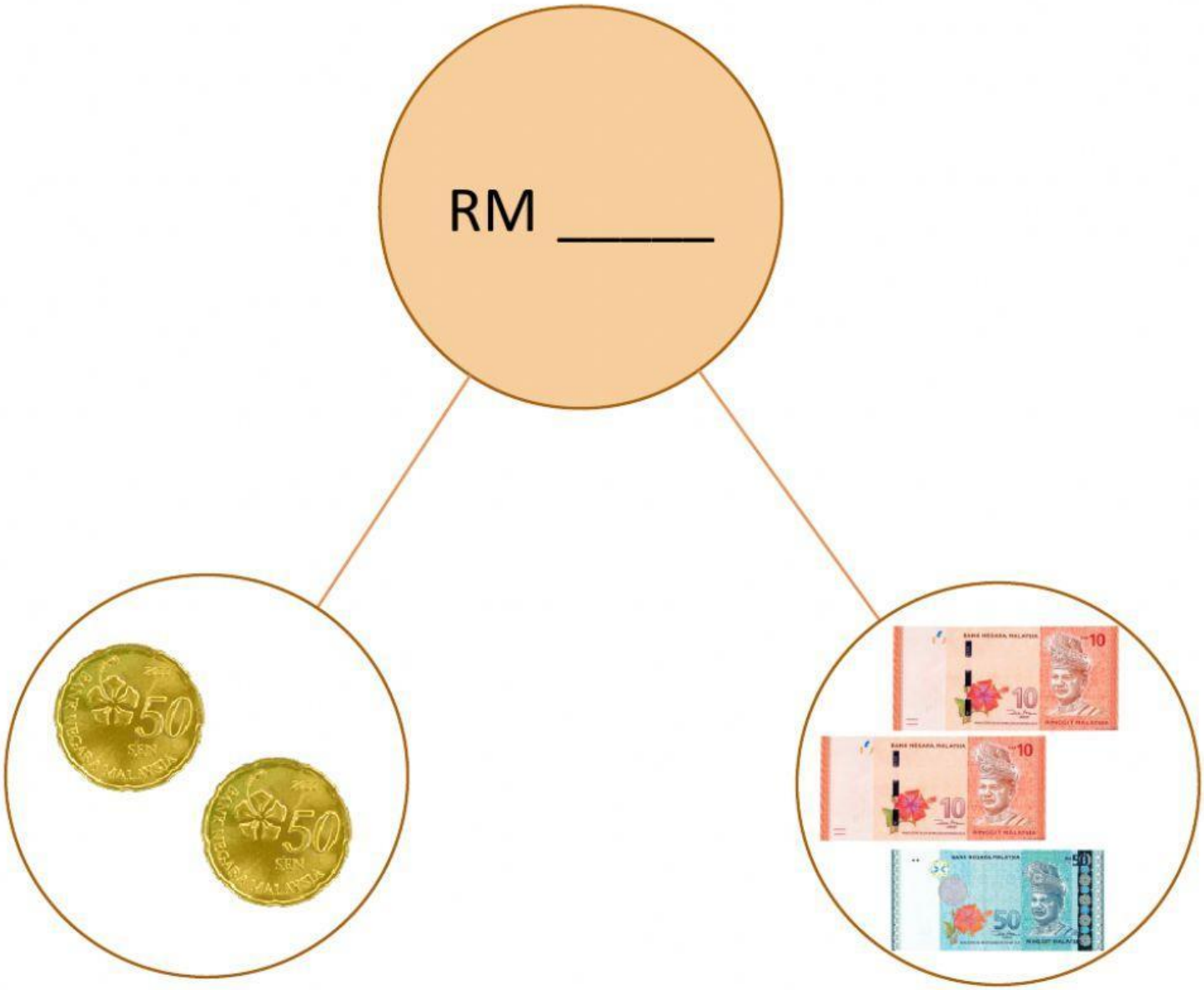

1(b) Complete the part-whole models.

LIVEWORKSHEETS

Count Money – Notes and Coins

2.

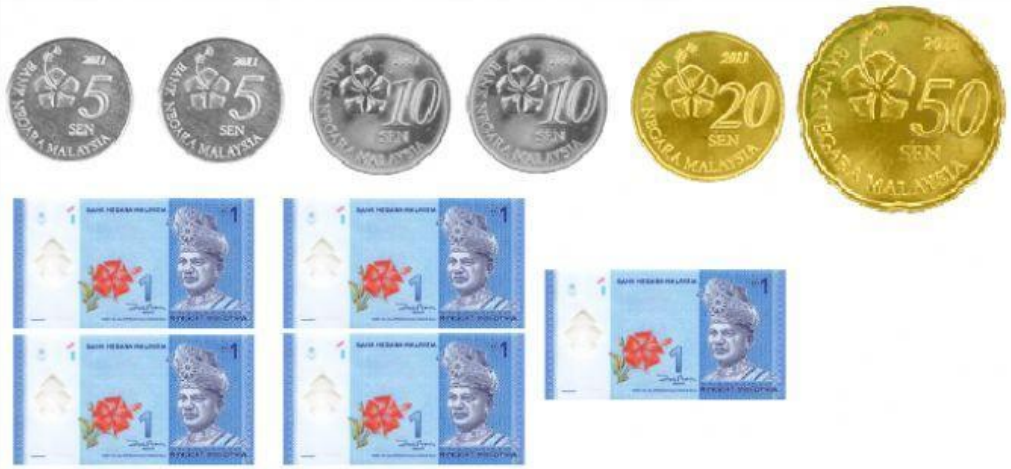

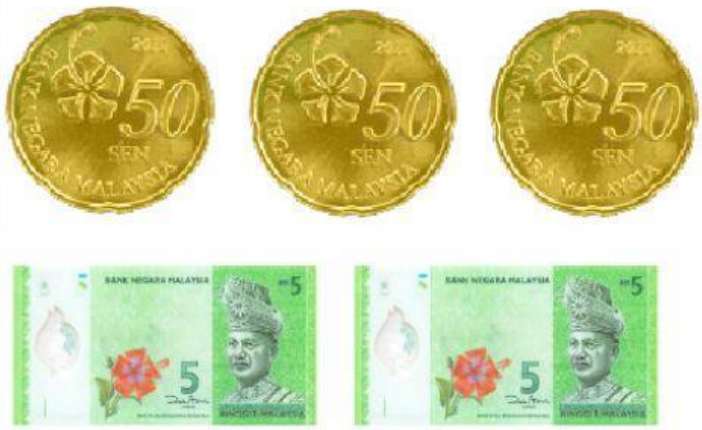

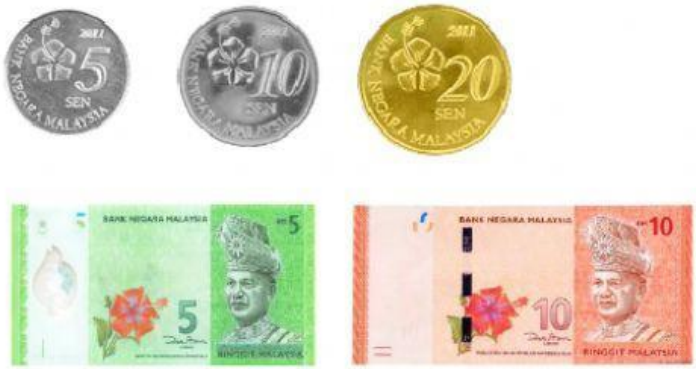

How much money is there altogether?

LIVEWORKSHEETS

Count Money – Notes and Coins

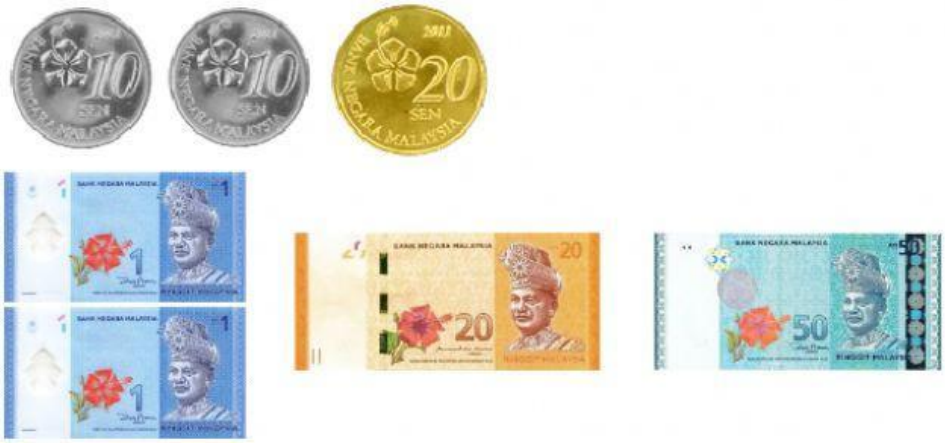

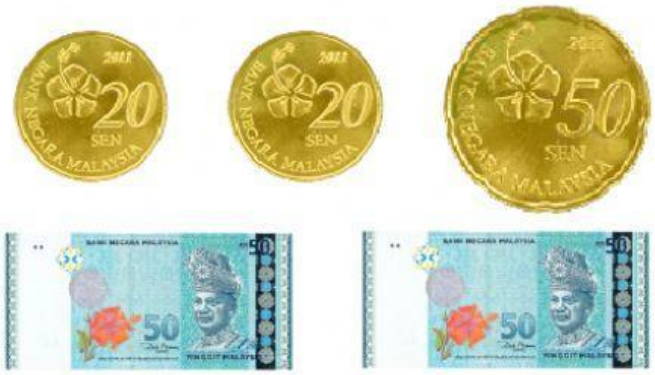

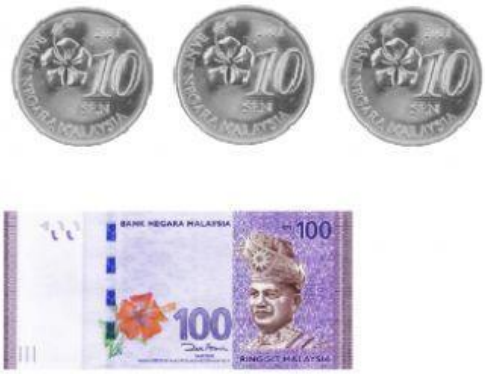

LIVEWORKSHEETS

Count Money – Notes and Coins

3. Complete the additions.

20 cents + 20 cents + 10 cents + 10 cents	RM _____
50 cents + 50 cents + 20 cents + 10 cents	RM _____
RM 5 + RM 5 + RM 1 + 50 cents	RM _____
RM 20 + RM 10 + 20 cents + 20 cents	RM _____
RM 50 + RM 20 + RM 20 + 50 cents + 10 cents + 10 cents	RM _____
RM 50 + RM 10 + RM 1 + 20 cents + 20 cents	RM _____
RM 20 + RM 20 + RM 5 + 50 cents + 20 cents	RM _____

LIVEWORKSHEETS

Count Money – Notes and Coins

4.

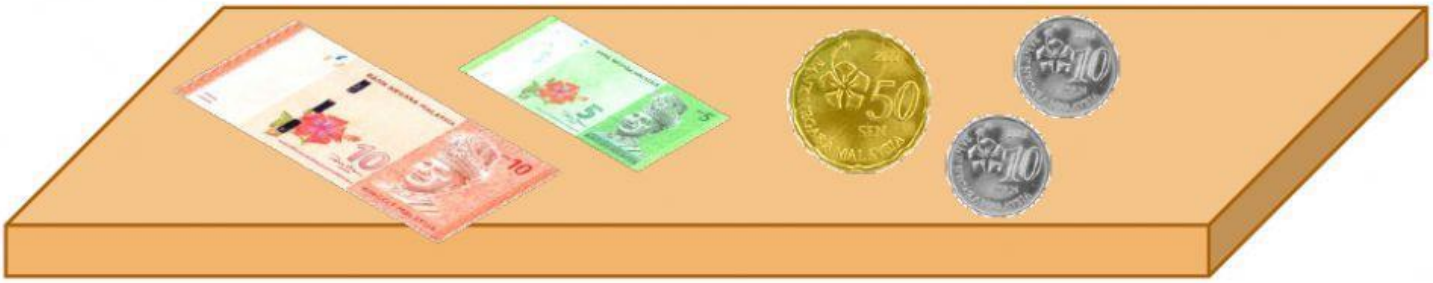

Tom has RM 27 and 80 cents.
   He put the money on the table, but some falls on the floor.

(a) How much money falls on the floor?

LIVEWORKSHEETS