**Запишете с дроб каква част от фигурата е оцветена в синьо:**

| | | | |
|---|---|---|---|
| 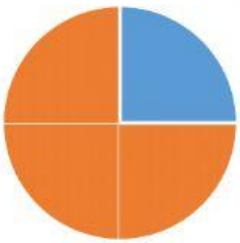 ___ | 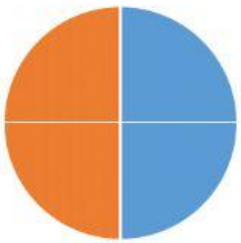 ___ | 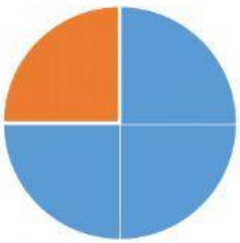 ___ | 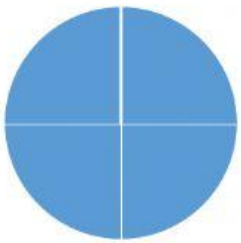 ___ |
| 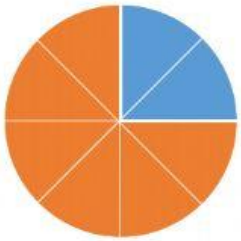 ___ | 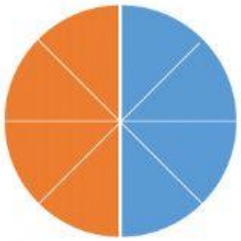 ___ | 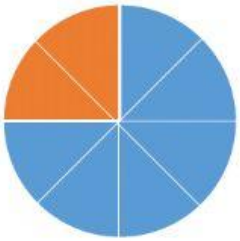 ___ | 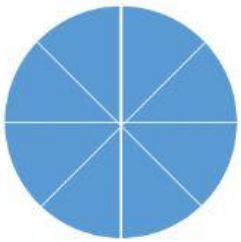 ___ |

LIVEWORKSHEETS