NAME: _____

Lines and Angles

Join the terms on the left, with the diagrams on the right.

Line	1		A	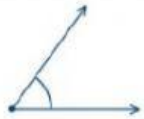
Right angle	2		B	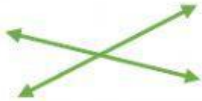
Intersecting lines	3		C	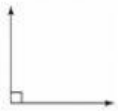
Acute angle	4		D	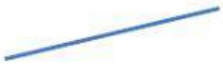
Parallel lines	5		E	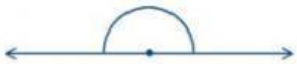
Obtuse angle	6		F	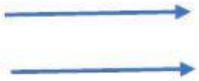
Line segment	7		G	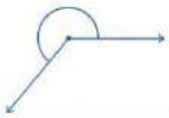
Straight angle	8		H	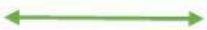
Perpendicular lines	9		I	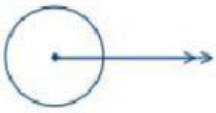
Reflex angle	10		J	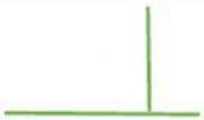
Ray	11		K	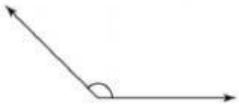
Full rotation	12		L	

LIVEWORKSHEETS