Number
Tens and Ones

Look at the abacus and complete the following activity.

(1)

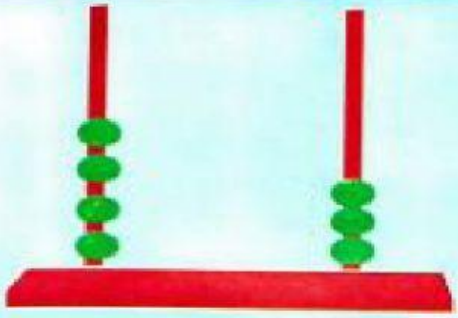

☐ tens ☐ ones

☐ tens and ☐ ones = 43

(2)

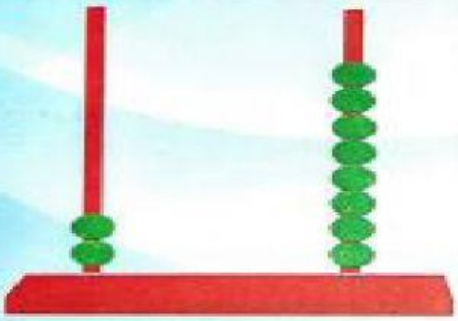

☐ tens ☐ ones

☐ tens and ☐ ones = ☐

(3)

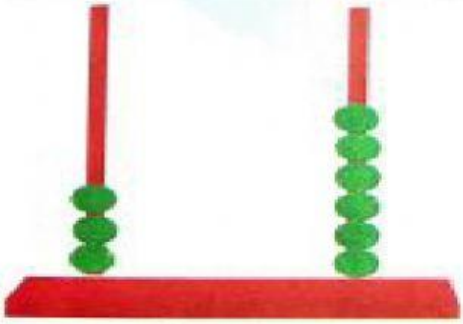

☐ tens ☐ ones

☐ tens and ☐ ones = ☐

(4)

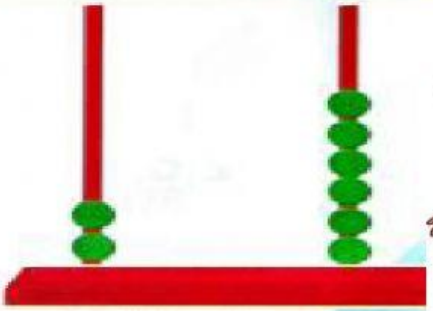

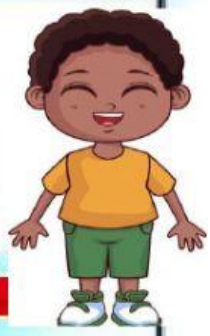

☐ tens ☐ ones

☐ tens and ☐ ones = ☐

(5)

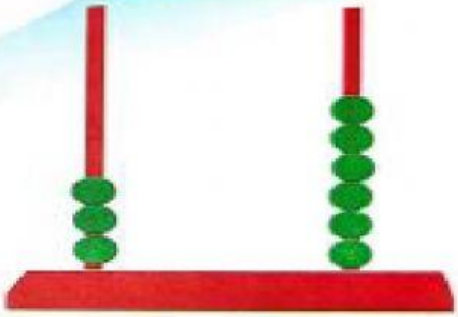

☐ tens ☐ ones

☐ tens and ☐ ones = ☐

(6)

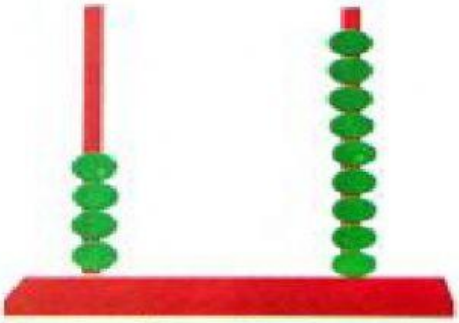

☐ tens ☐ ones

☐ tens and ☐ ones = ☐

LIVEWORKSHEETS