Mathematics

Estimation of Length

Name:_____

Grade:_____

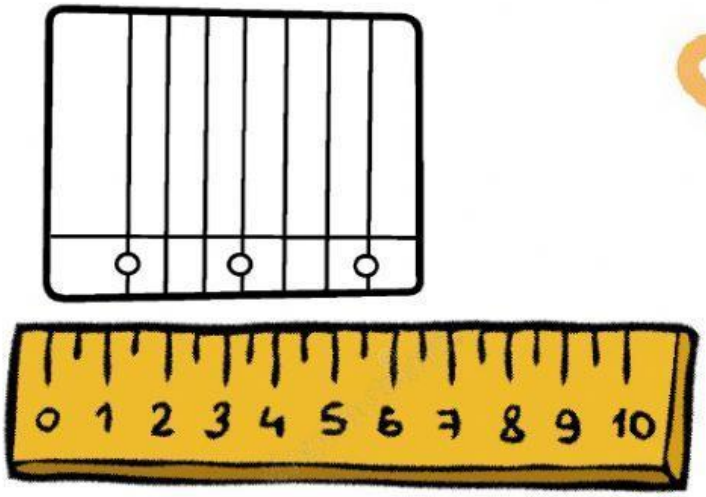

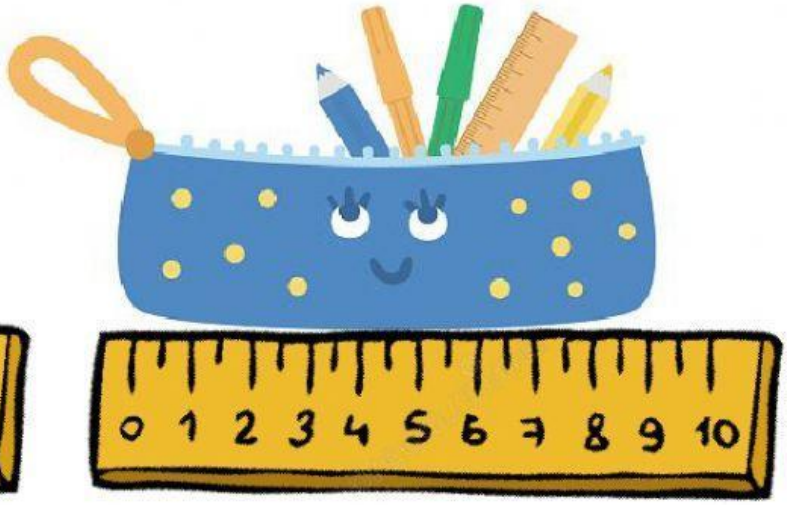

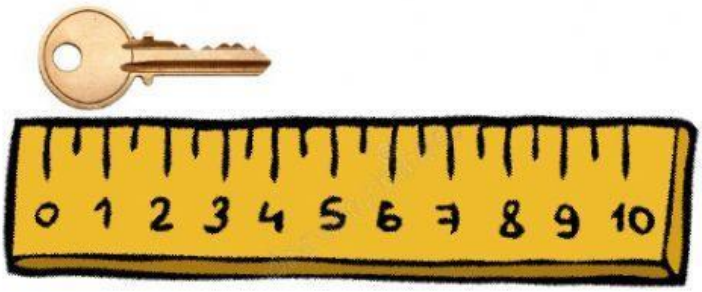

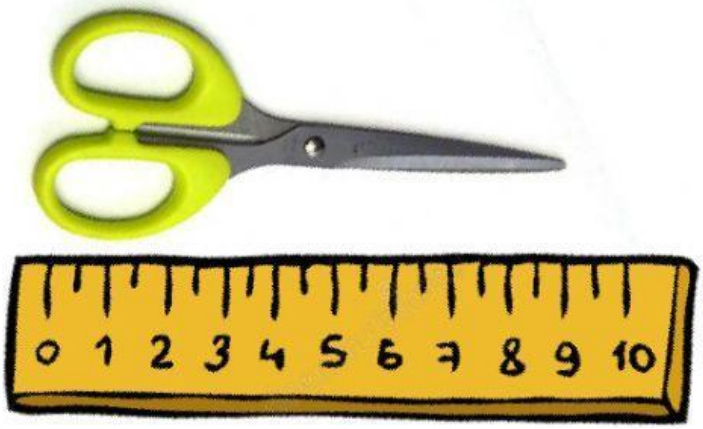

Choose the correct length of the following object.

_____

_____

_____

_____

LIVEWORKSHEETS