Mathematics

1)

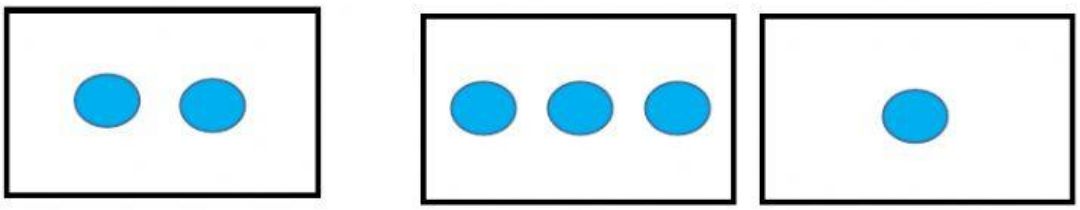

Which box shows three marbles?

2) Choose the numeral three.

2	1	3

3) Match the words to the numerals.

one	2
two	3
three	1

LIVEWORKSHEETS