Elaborado por Merchi Barrios, Pt
Dpto. de Orientación

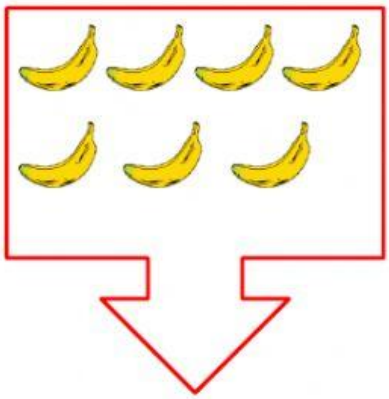

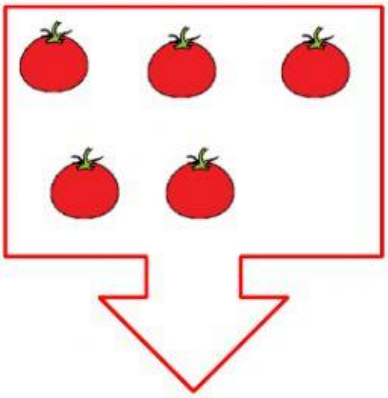

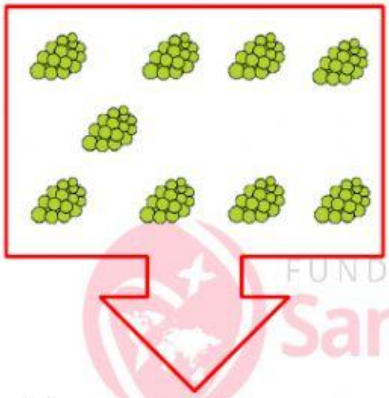

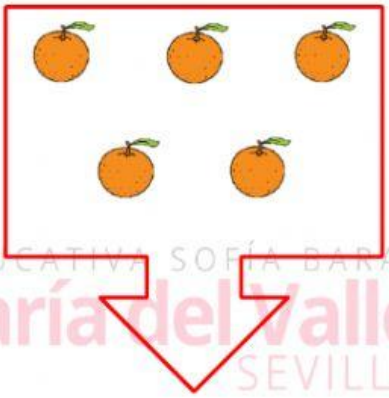

Cuenta y escribe el número:

FUNDACIÓN EDUCATIVA SOFÍA BARAT
Santa María del Valle
SEVILLA

Marca la correcta:

Hay MÁS:

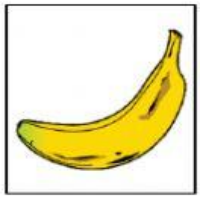

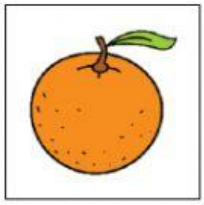

Hay MENOS:

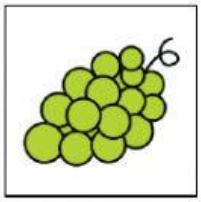

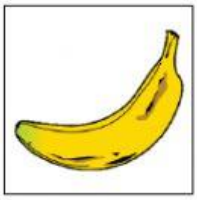

Autor pictogramas: Sergio Palao **Procedencia:** ARASAAC (http://arasaac.org) **Licencia:** CC (BY-NC-SA) **Propiedad:** Gobierno de Aragón

Elaborado por Merchi Barrios, Pt
Dpto. de Orientación

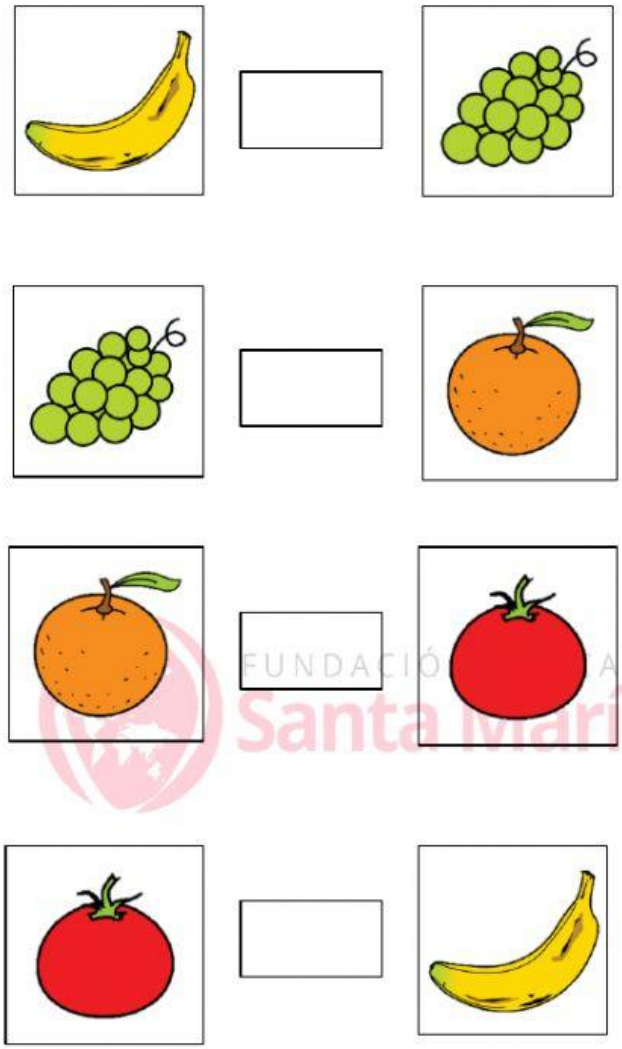

Completa con >,< o =

FUNDACIÓN EDUCATIVA SOFÍA BARAT
Santa María del Valle
SEVILLA

Autor pictogramas: Sergio Palao **Procedencia:** ARASAAC (http://arasaac.org) **Licencia:** CC (BY-NC-SA) **Propiedad:** Gobierno de Aragón