Mathematics Year 1

Shapes

Name :

3-D SHAPES

Activity 1

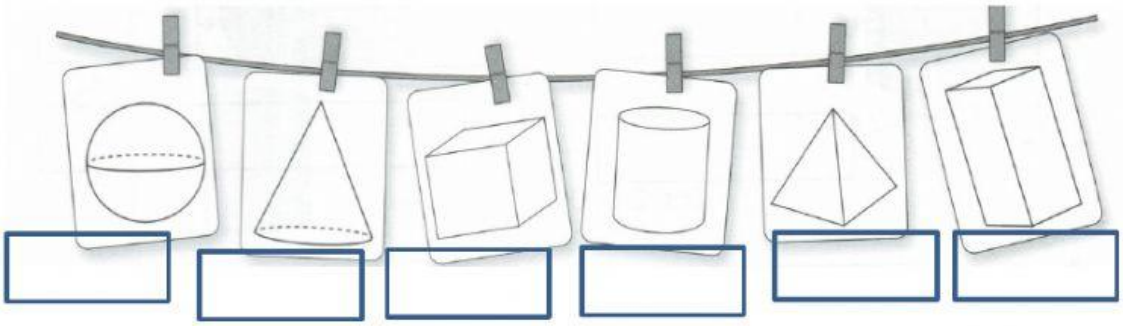

1 Drag and drop.

Cube	Cuboid	Pyramid	Cylinder	Cone	Sphere

LIVEWORKSHEETS

Label the picture with the correct words.

straight edge | vertex | curved face | flat face

a

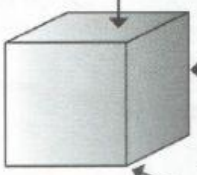

b

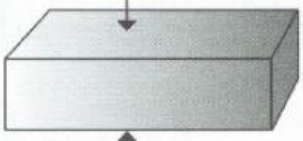

c

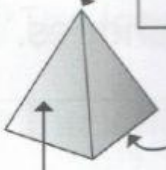

d

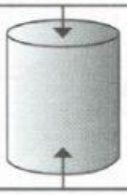

e

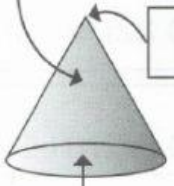

f

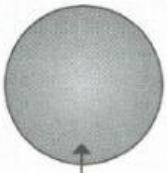

LIVEWORKSHEETS

Activity 2

Fill in the blanks.

a 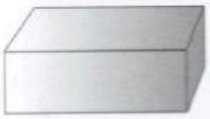

_____ has _____ edges and _____ flat faces.

b 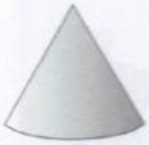

_____ has _____ curved face and _____ vertex.

c 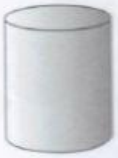

_____ has _____ curved face and _____ flat faces.

d 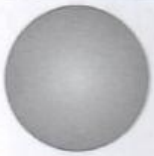

_____ has _____ curved face.

e 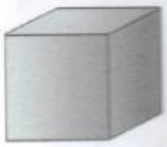

This is a _____. It has _____ edges and _____ vertices. All its faces are the same _____.

f 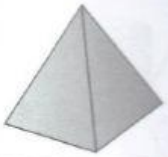

_____ has _____ edges and _____ flat faces.

LIVEWORKSHEETS