Colegio Rebeca Fernández
Programa de integración escolar.

Fracciones de número mixto

Instrucciones: Une cada número mixto con su representación.

A) 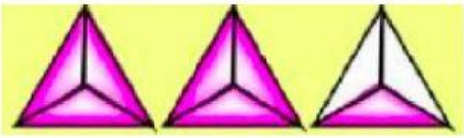

$4\frac{2}{3}$

B) 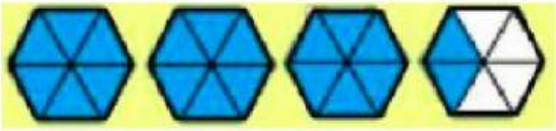

$2\frac{1}{3}$

C) 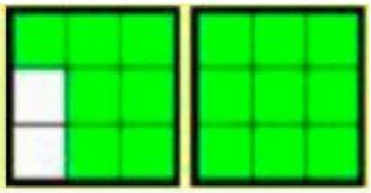

$5\frac{1}{2}$

D) 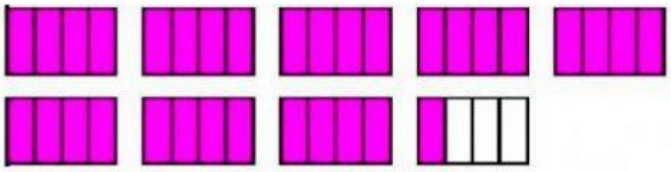

$3\frac{2}{6}$

E) 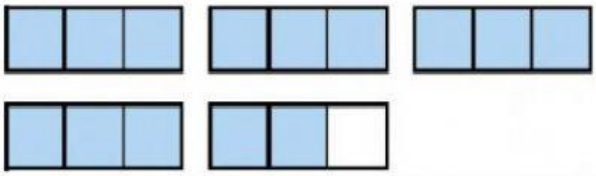

$8\frac{1}{4}$

F) 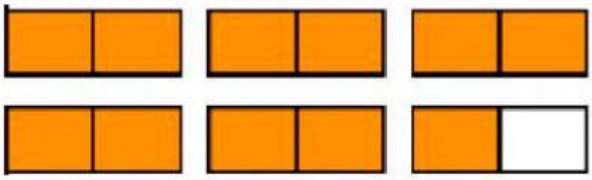

$1\frac{7}{9}$

LIVEWORKSHEETS