MATH-KINDER
MASTERY TEST

COLORS

Can you tell the colors of each picture? Click the correct color.

duck	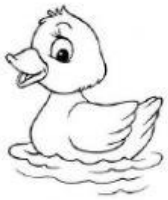	green	yellow	blue
carrot	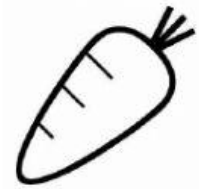	pink	brown	orange
a piece of log	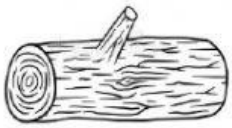	brown	purple	yellow
stormy cloud	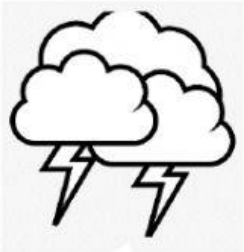	black	white	GRAY
rose	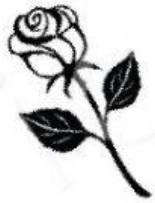	red	blue	orange
bittergourd	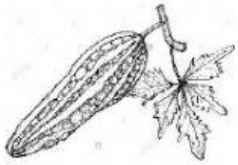	white	green	brown
whale	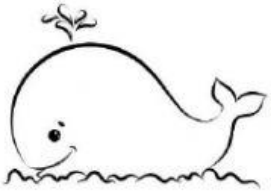	blue	black	pink
eggplant	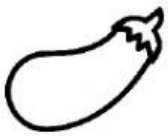	orange	GRAY	purple

LIVEWORKSHEETS

SHAPES AND SIZES

Click what is asked for.

1.

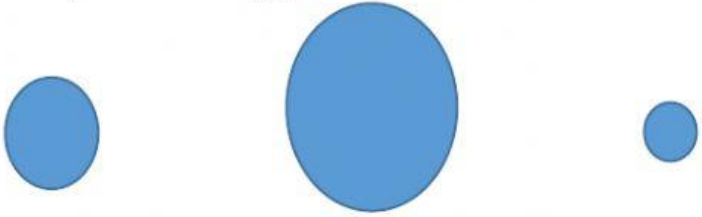

Which shape is the biggest?

2.

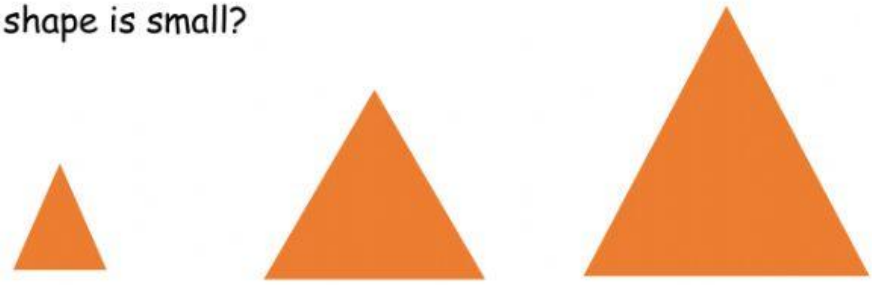

Which shape is small?

3.

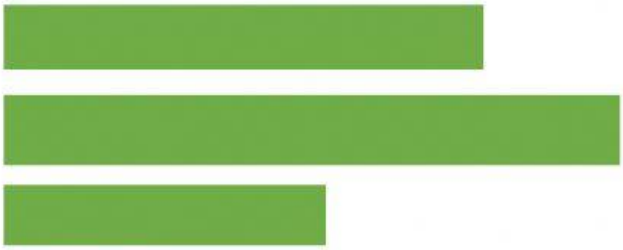

Which shape is longer?

4.

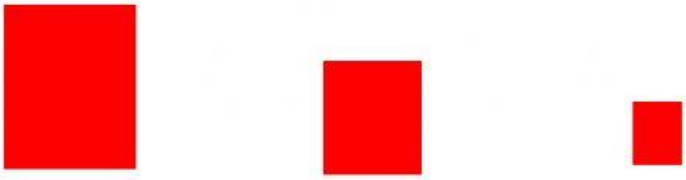

Which shape is the shortest?

5.

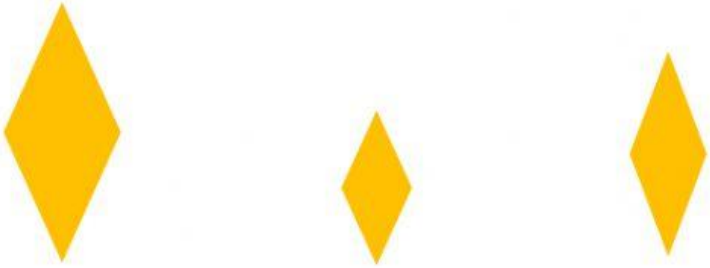

Which shape is tall?

LIVEWORKSHEETS

6.

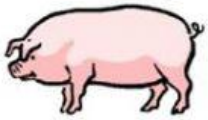

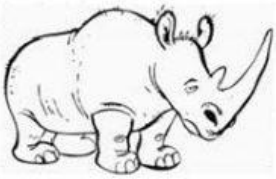

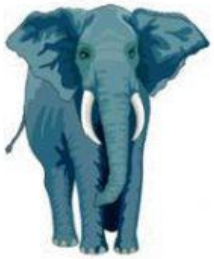

Which animal is big?

7.

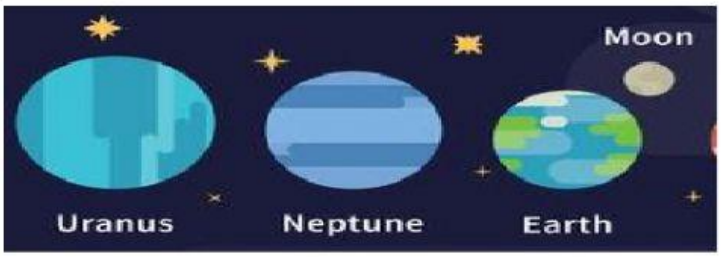

Which planet is the smallest?

8.

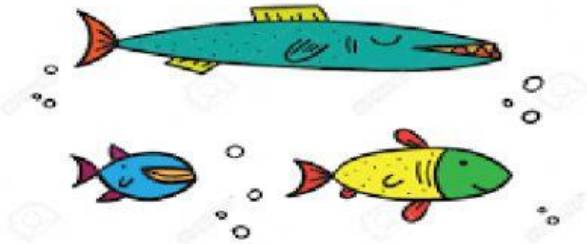

Which fish is the longest?

9.

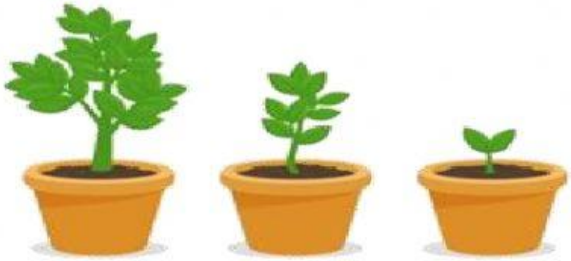

Which plant is the shorter?

10.

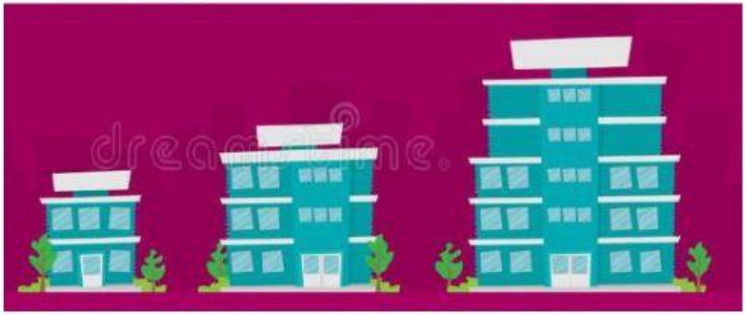

Which building is the tallest?

LIVEWORKSHEETS

POSITIONS

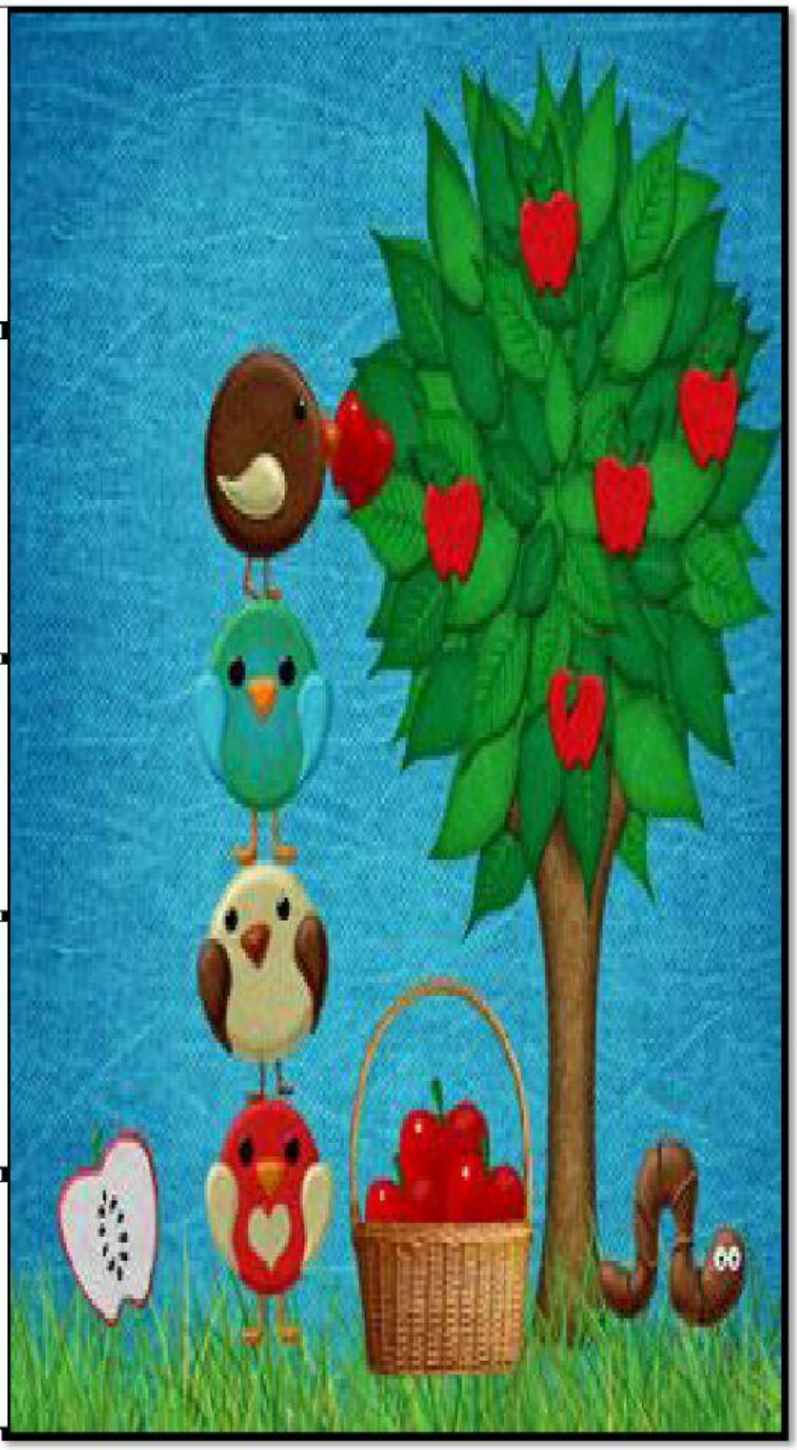

Following directions.

1. Click the animal on the left side of the apple tree.

2. Click the object on the right side of the apple tree.

3. Click the apples inside the basket.

4. Click the apple outside the basket.

5. Click the bird under the three birds.

LIVEWORKSHEETS

What's the position of the butterfly? Click the correct answer.

6. 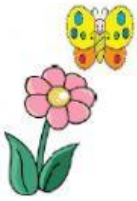

over

under

7. 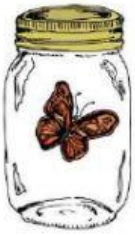

outside

inside

8. 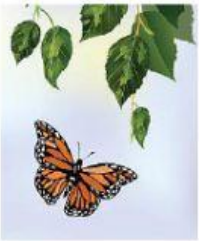

high

low

9. 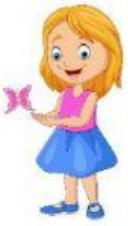

left

right

10. 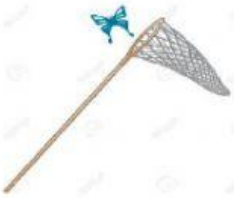

outside

inside

PATTERNS

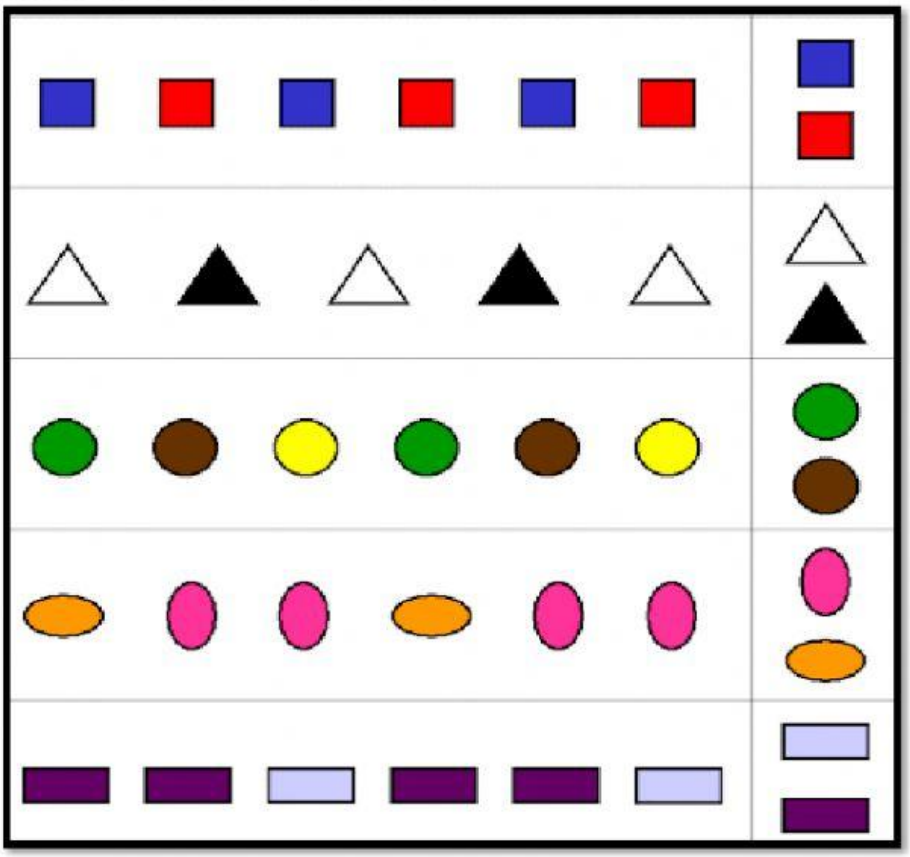

Click what's next in the pattern.

LIVEWORKSHEETS

Recognizing Patterns

What comes next? Click the correct answer.

1. 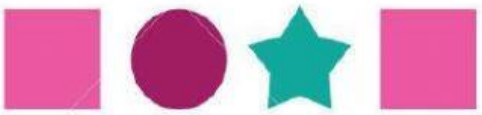 -------- 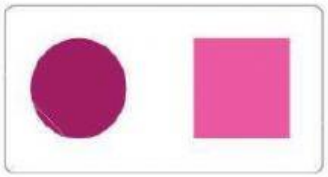

2. 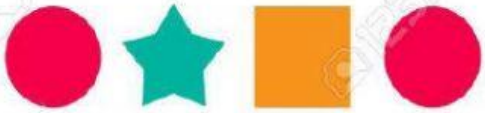 -------- 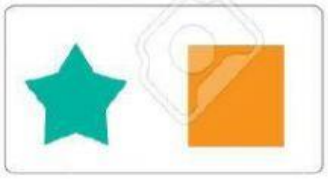

3. 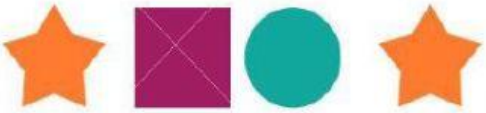 -------- 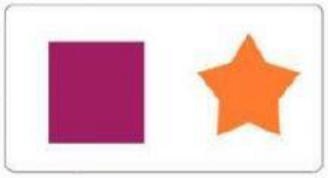

4. 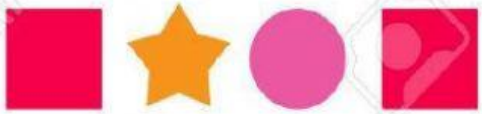 -------- 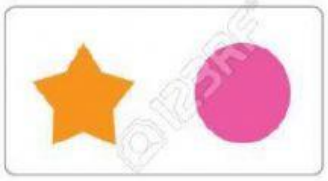

5. 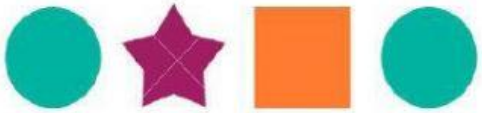 -------- 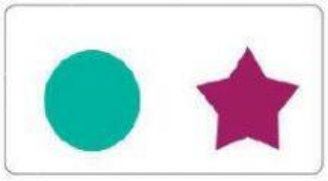

6. 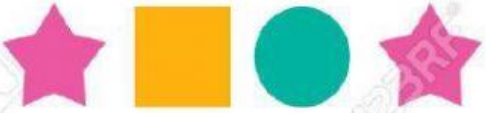 -------- 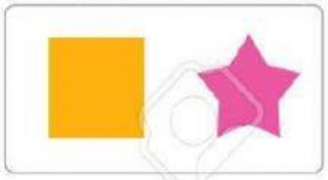

LIVEWORKSHEETS

SETS

Which set is MORE? Click your answer.

1.

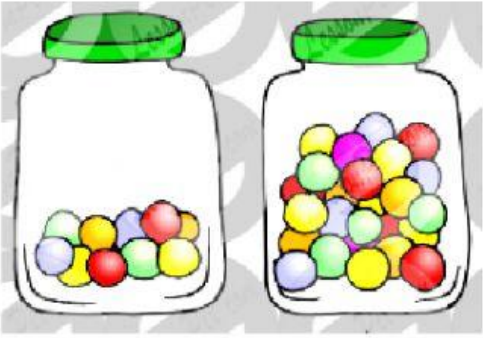

2.

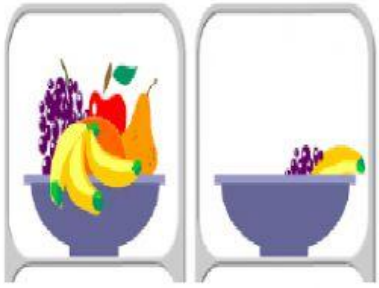

Which set is LESS? Click your answer.

3.

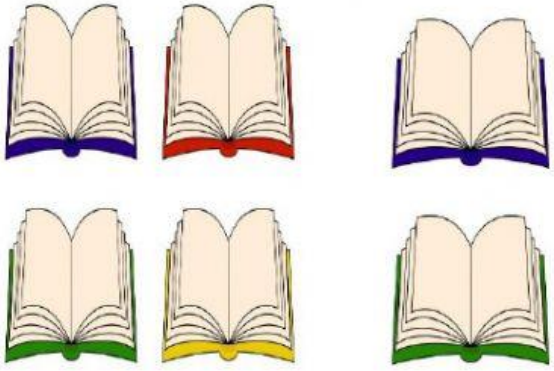

4.

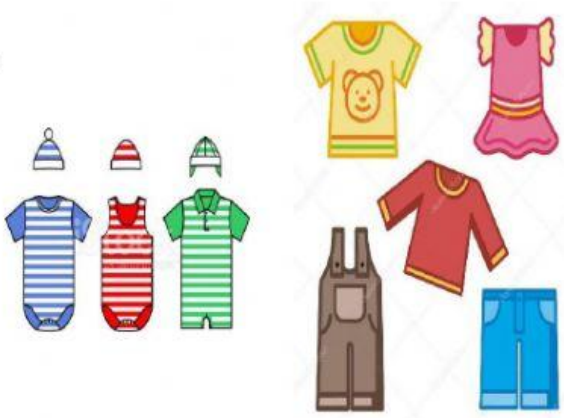

5.

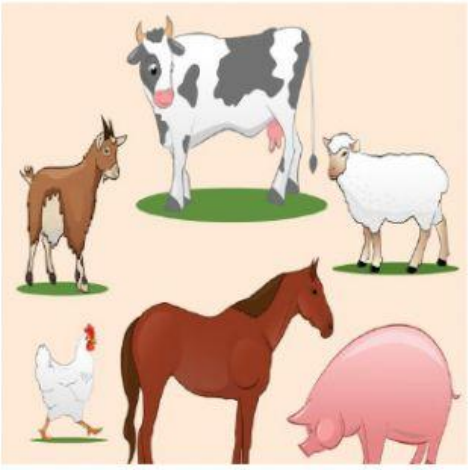

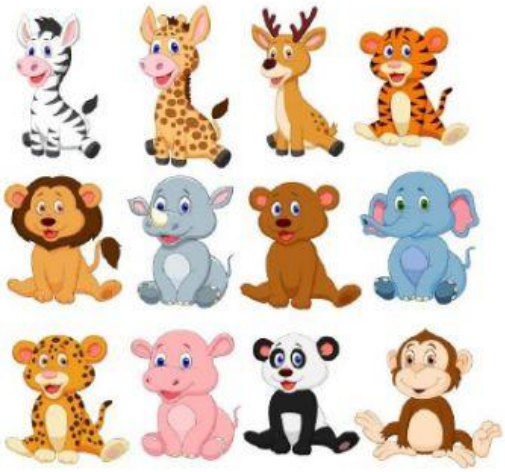

LIVEWORKSHEETS

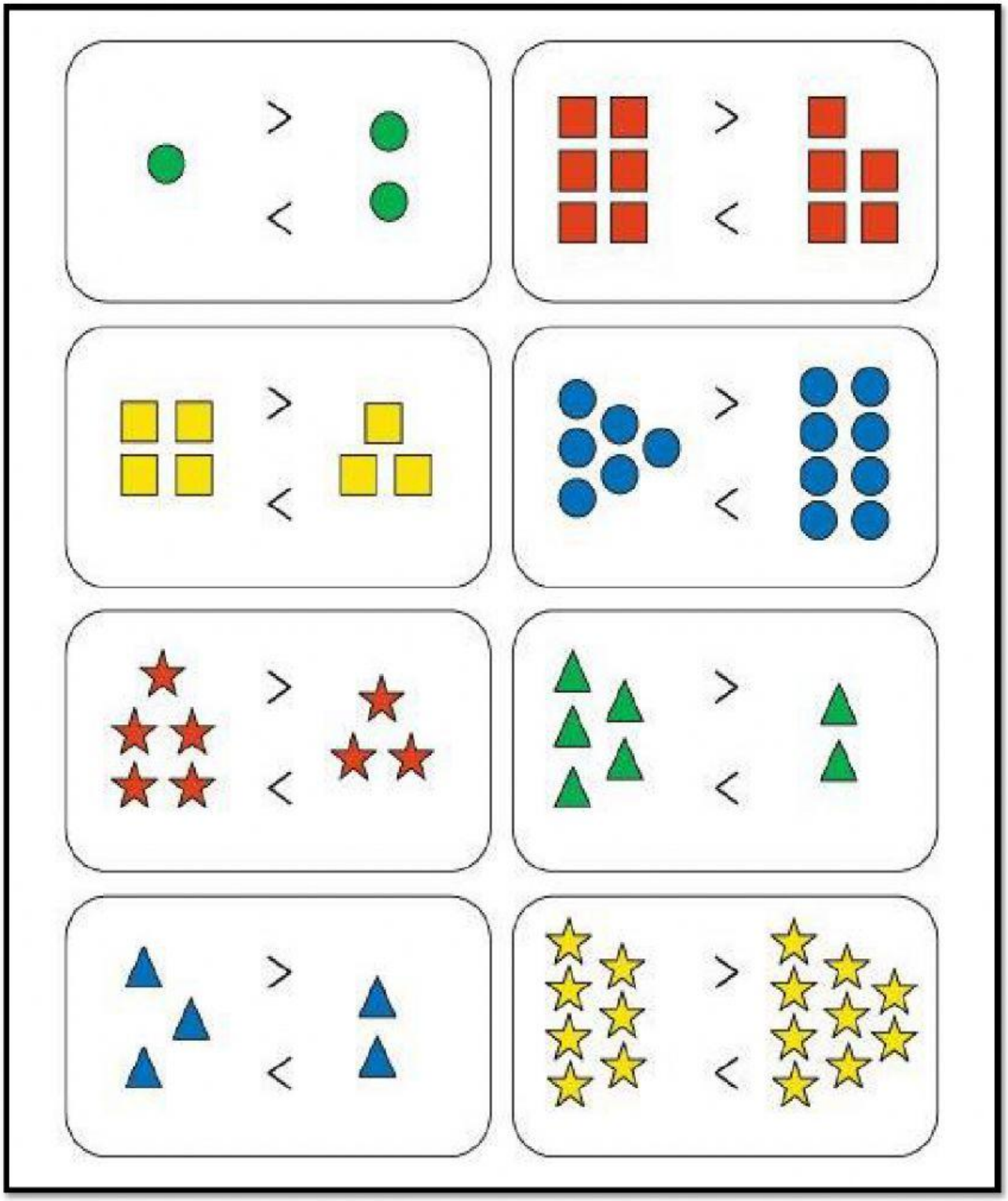

Click the correct symbol.

LIVEWORKSHEETS

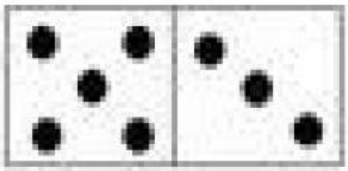	= ≠	8
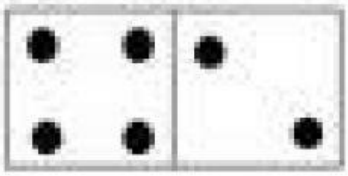	= ≠	6
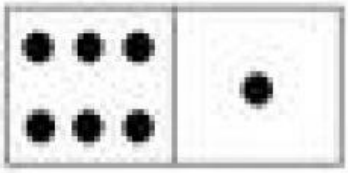	= ≠	9
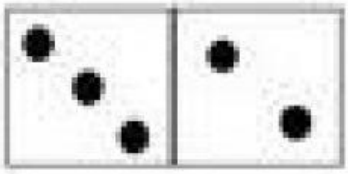	= ≠	5
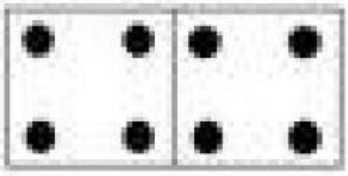	= ≠	7
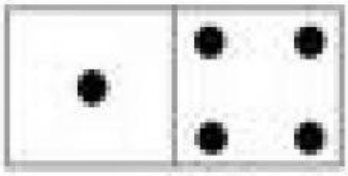	= ≠	4

LIVEWORKSHEETS