Date:

Solids and 3D Figures

EXERCISE 1: Drag and name the 3D

cuboid | sphere | cylinder | cube | cone

a)

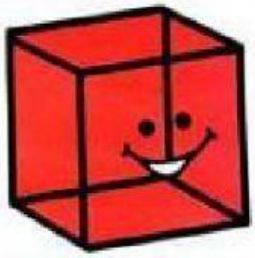

b)

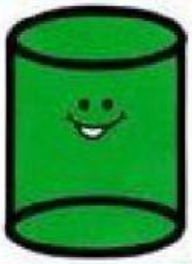

c)

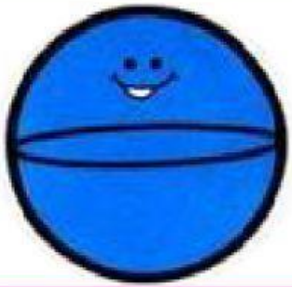

d)

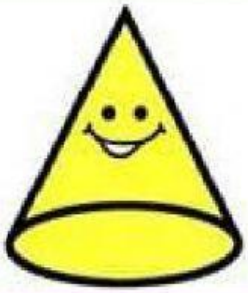

e)

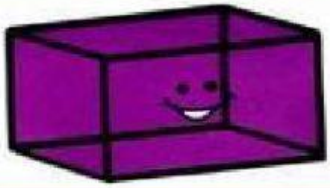

LIVEWORKSHEETS

EXERCISE 2:

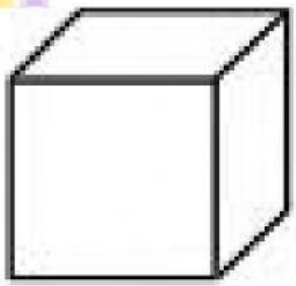

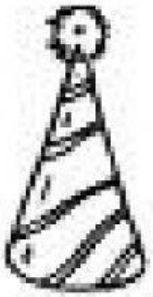

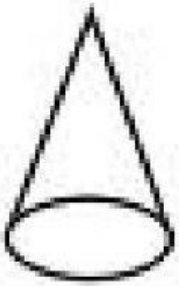

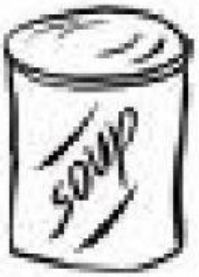

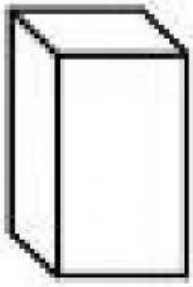

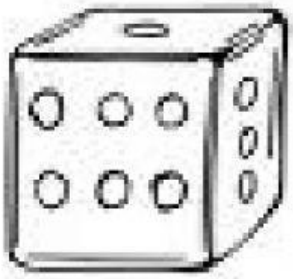

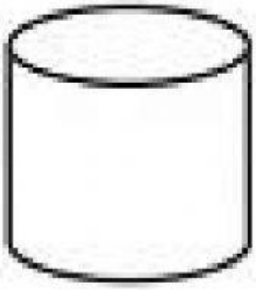

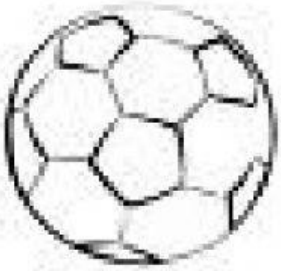

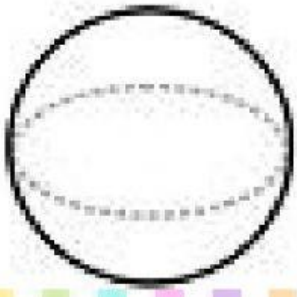

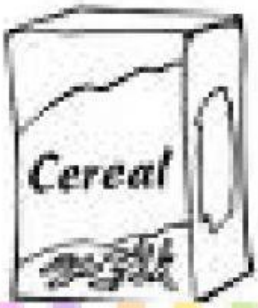

Match solid shape to the correct object.

LIVEWORKSHEETS