Comparing Money: Year 1

Name:_____

1.

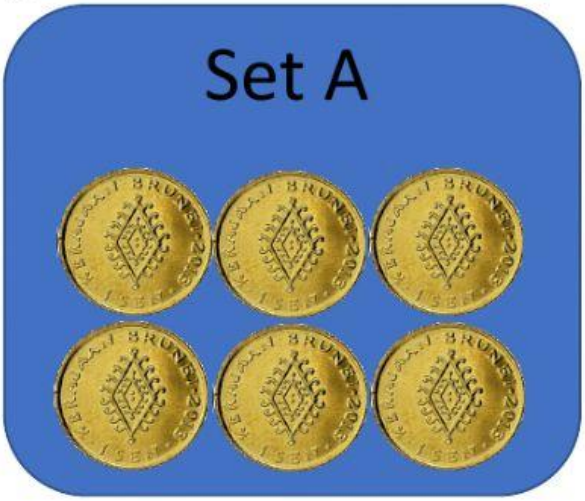

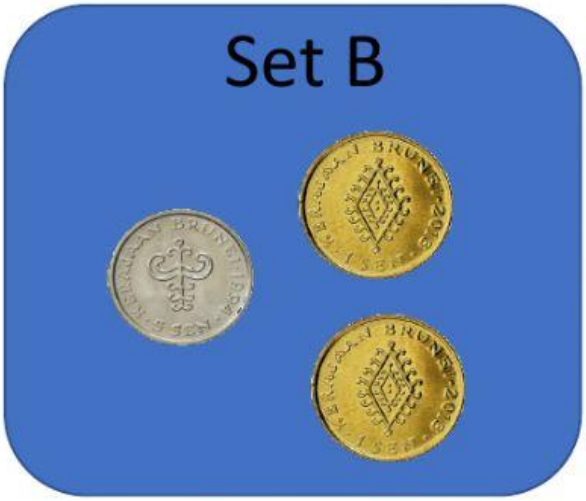

a)

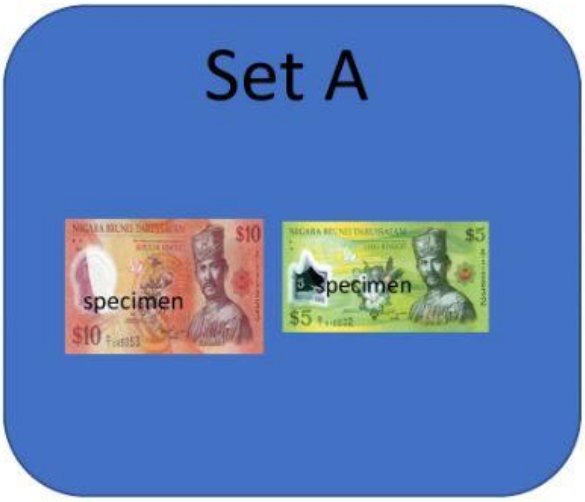

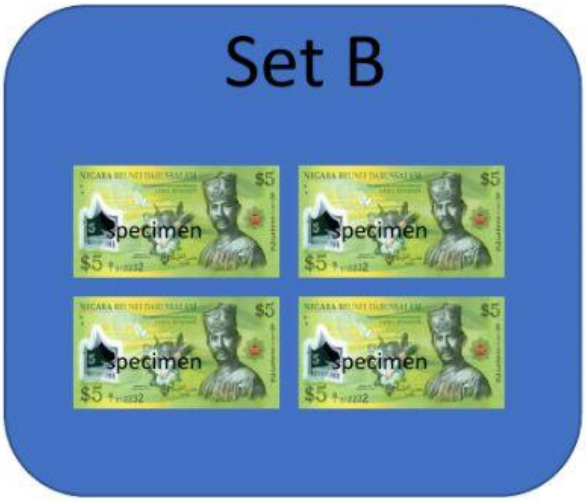

Which set shows more money?

b) Which set shows more money?

RHS/2021

LIVEWORKSHEETS

2.

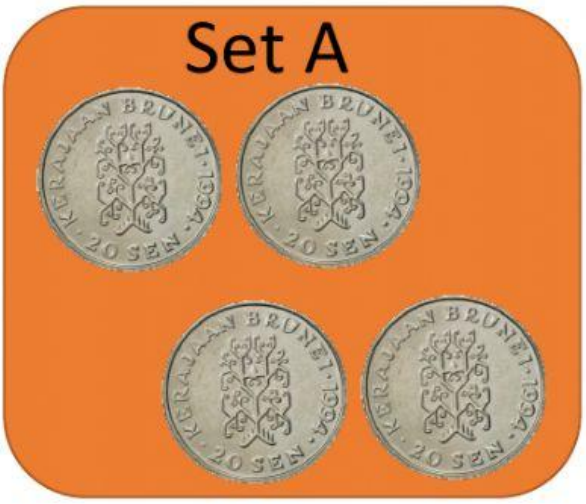

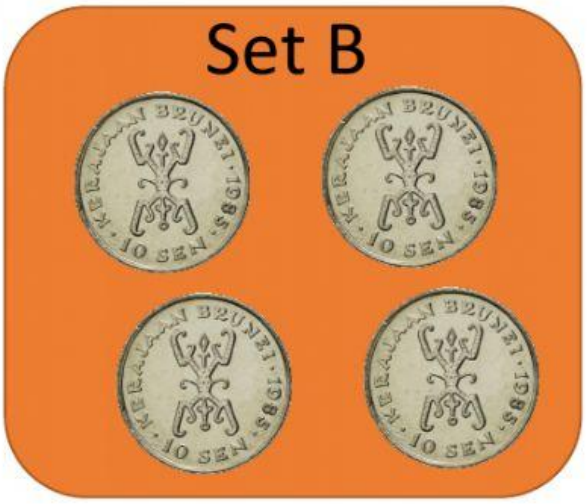

Compare the amount of money.

a)

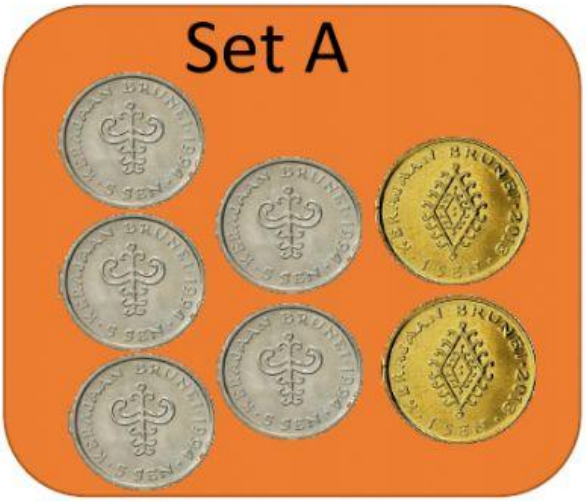

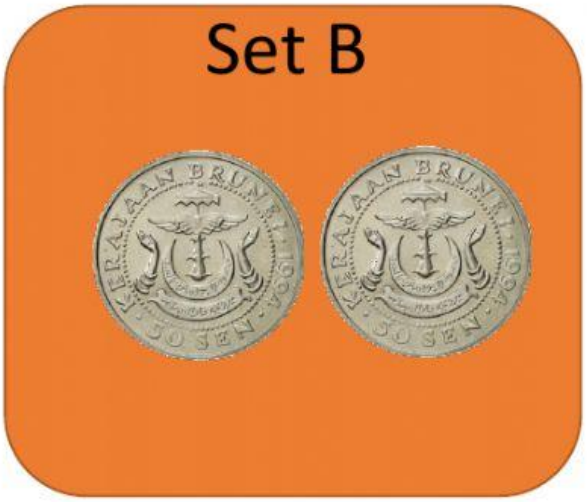

The amount in set _____ is smaller than the amount in set _____.

b)

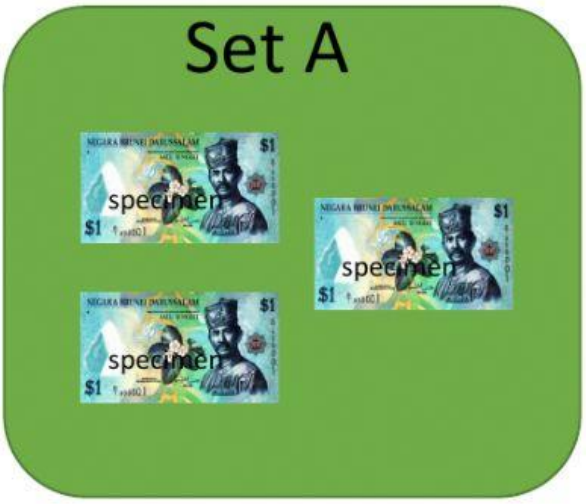

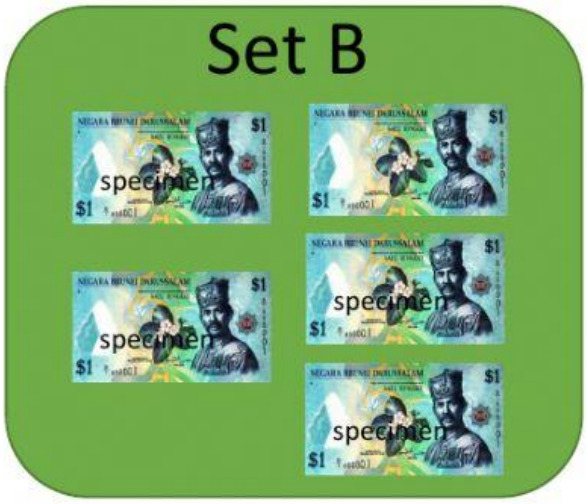

The amount in set _____ is greater than the amount in set _____.

LIVEWORKSHEETS

c)

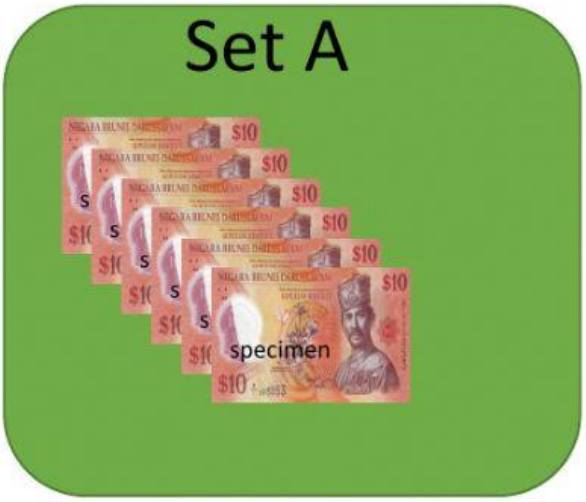

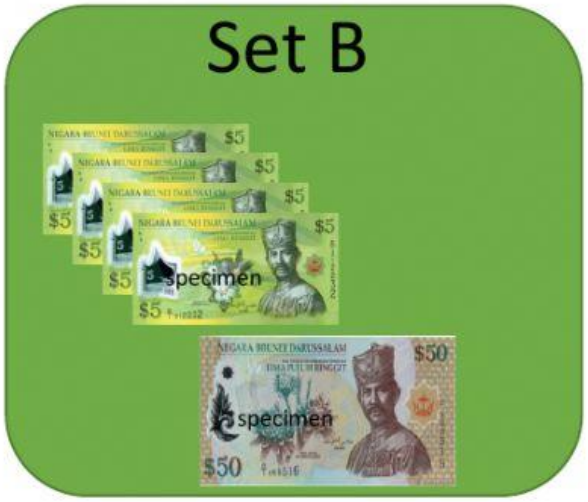

The amount in set _____ is smaller than the amount in set _____.

d) The amount in set _____ is greater than the amount in set _____.

RHS/2021

LIVEWORKSHEETS