Topic: Draw Shapes and Two-Dimensional Figures Date: _____

EXERCISE 1: Match the shapes with its name.

Shape's Name	shapes
square	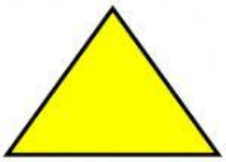
parallelogram	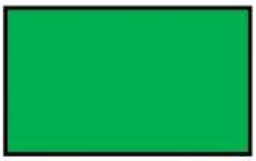
triangle	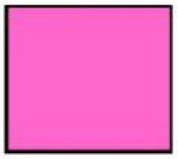
rectangle	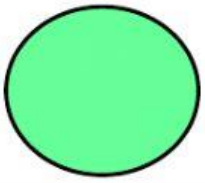
hexagon	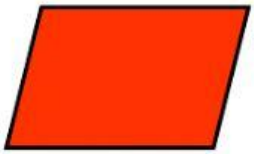
circle	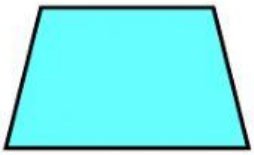
trapezium	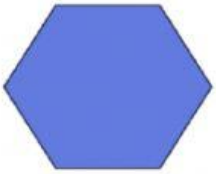

LIVEWORKSHEETS

EXERCISE 2: Click on the correct name for each shape below.

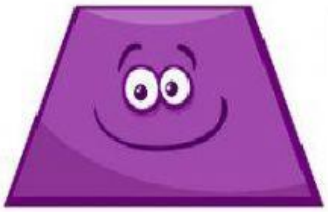

Trapezium

Circle

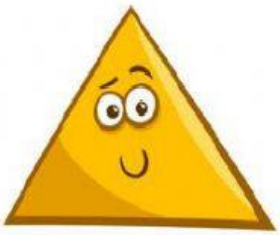

Triangle

Rectangle

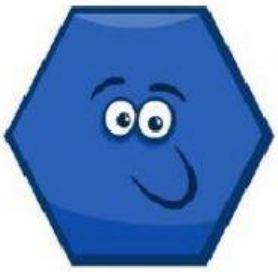

Square

Hexagon

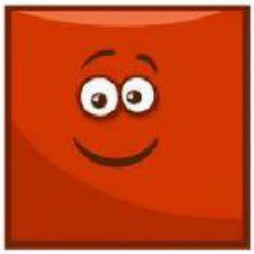

Trapezium

Square

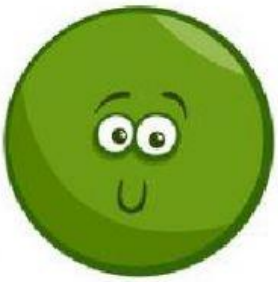

Circle

Triangle

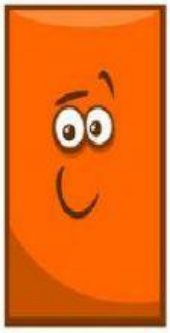

Rectangle

Parallelogram

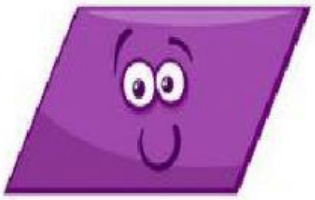

Square

Parallelogram

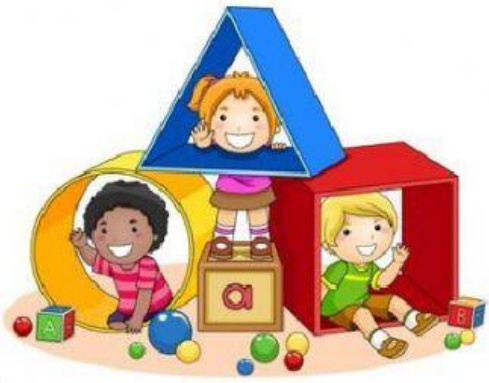

LIVEWORKSHEETS