Chapter 1:
Lesson 8: Slope

Slope measures steepness

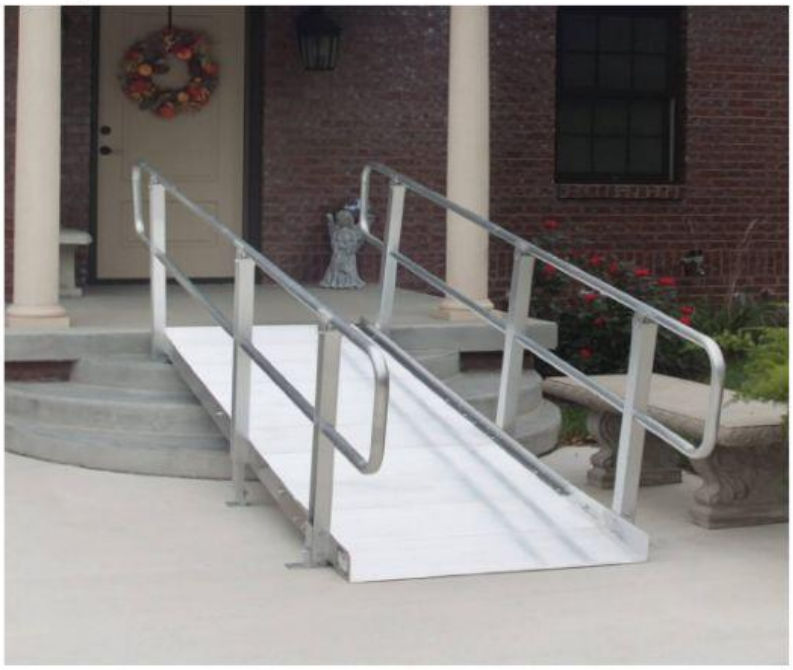

Ramp:

Escalator:

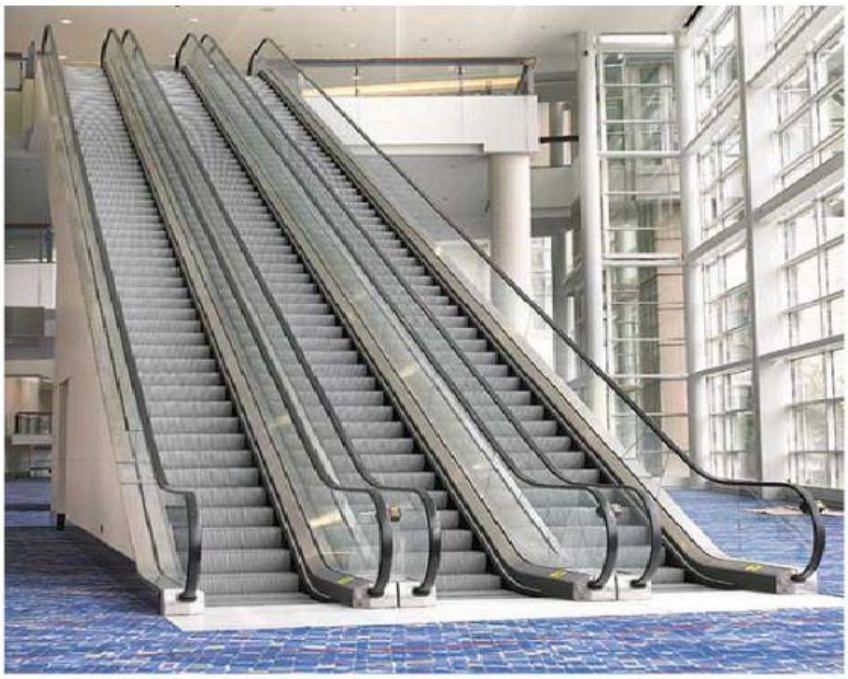

Find the slope:

LIVEWORKSHEETS

1.

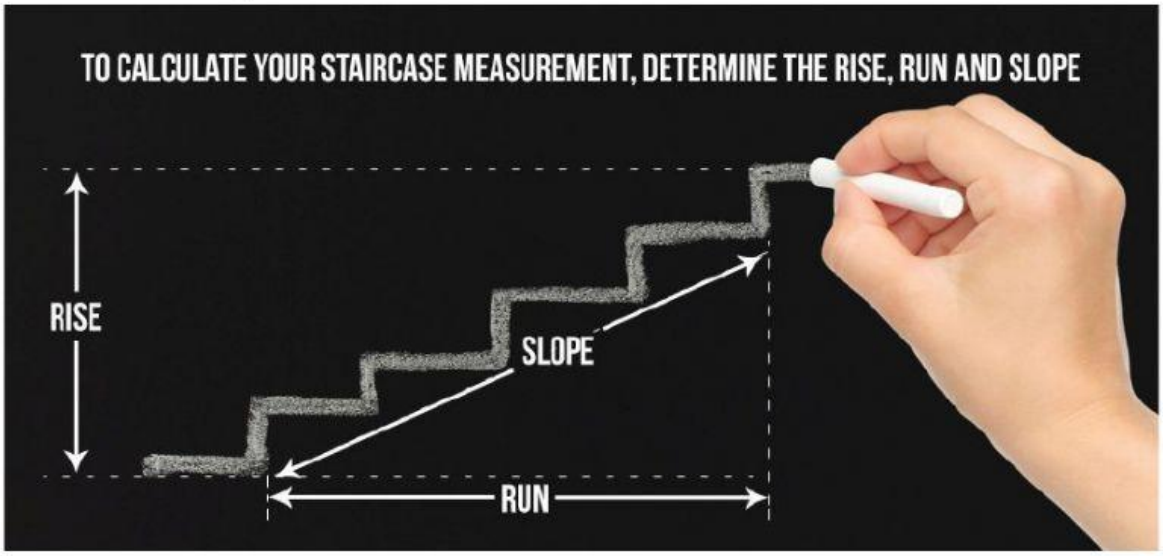

Stairs / Steps:

Rise = 24 feet
Run = 6 feet

Slope =

2.

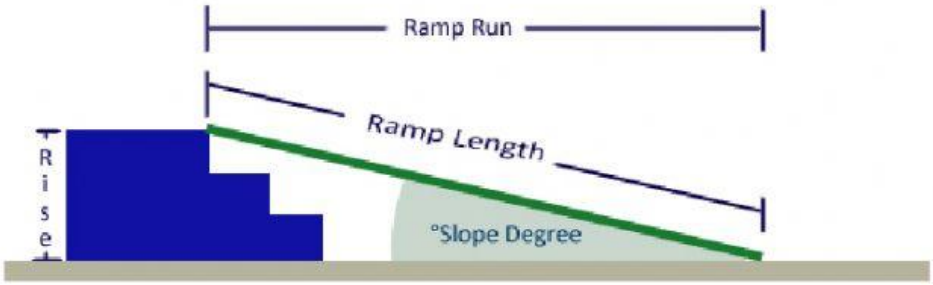

Ramp:

Find the slope of the ramp, if rise = 5 feet and run = 10 feet.

Slope = (Give the answer as a decimal)

3.

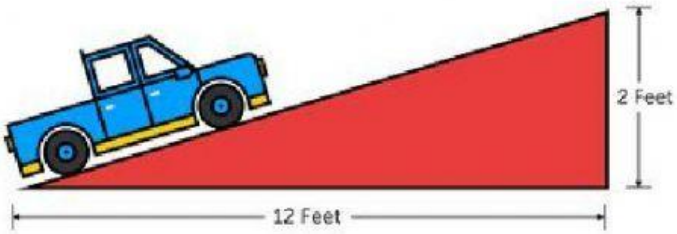

Ramp:

LIVEWORKSHEETS

Slope = **(Give the answer as a fraction)**

4.

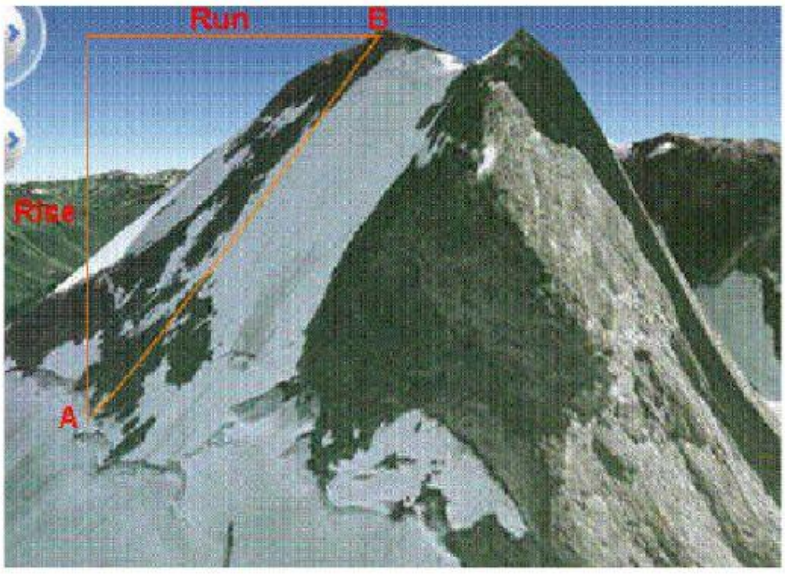

Mountain:

Find the slope of the mountain if the rise is 7500 m and the run is 250 m.

Slope =

LIVEWORKSHEETS