Name: _____ Section: _____

MEASURING MASS

Watch the following video then answer the questions that follow.

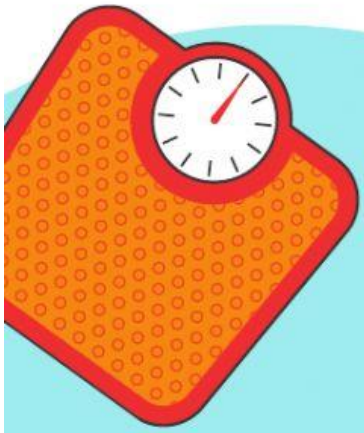

Mass is the measure of the amount of matter in an object.

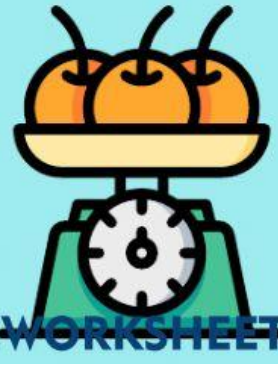

LIVEWORKSHEETS

Measuring Mass in Grams

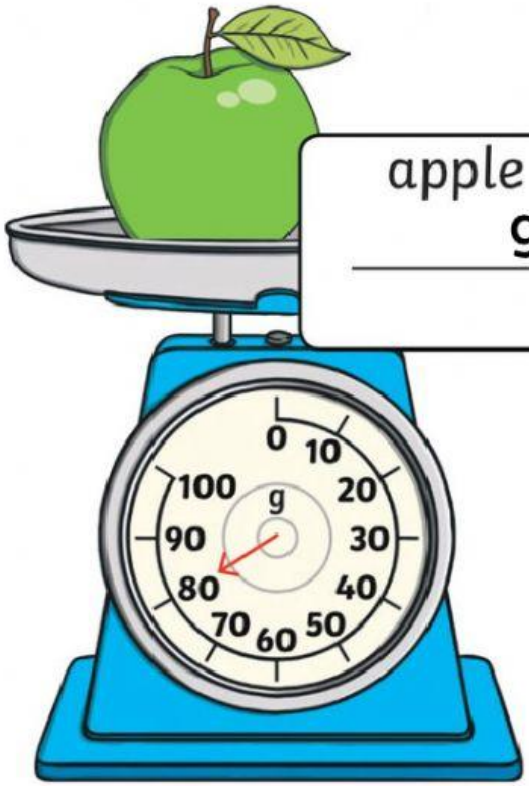

Write the mass of each piece of fruit.

apple

_____ g

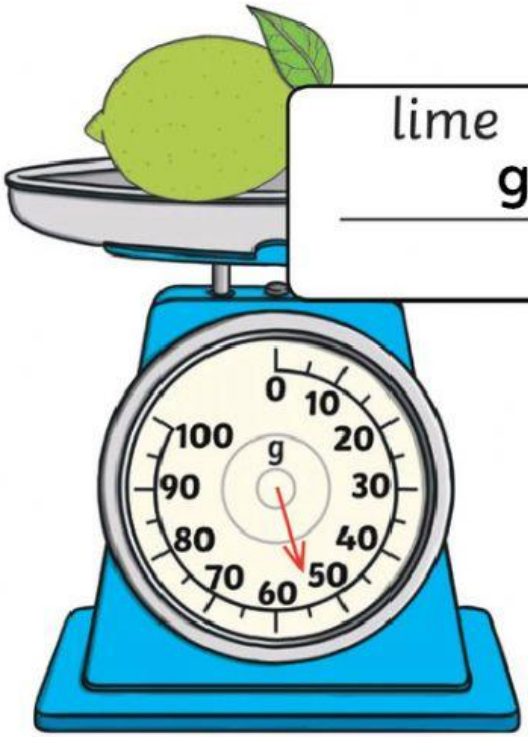

lime

_____ g

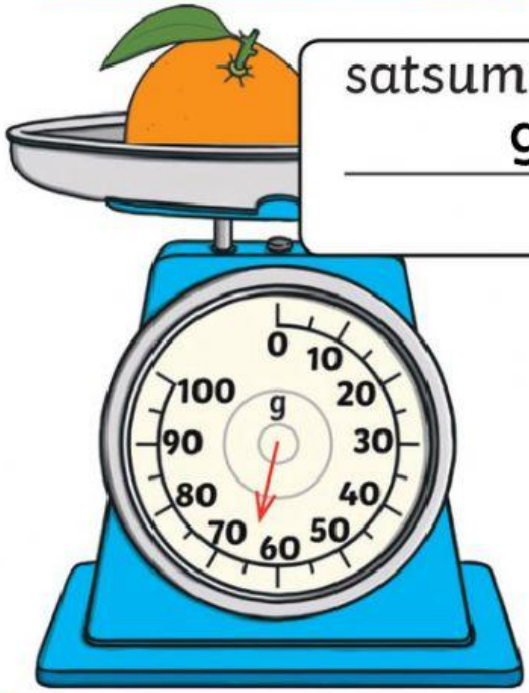

satsuma

_____ g

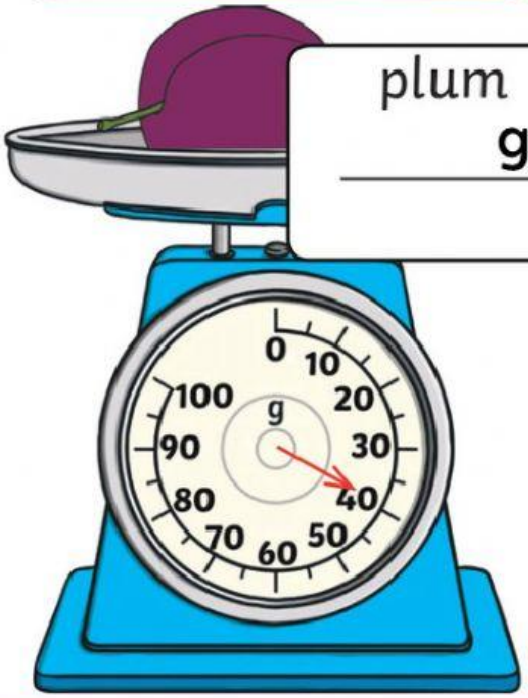

plum

_____ g

LIVEWORKSHEETS

Measuring Mass in Grams

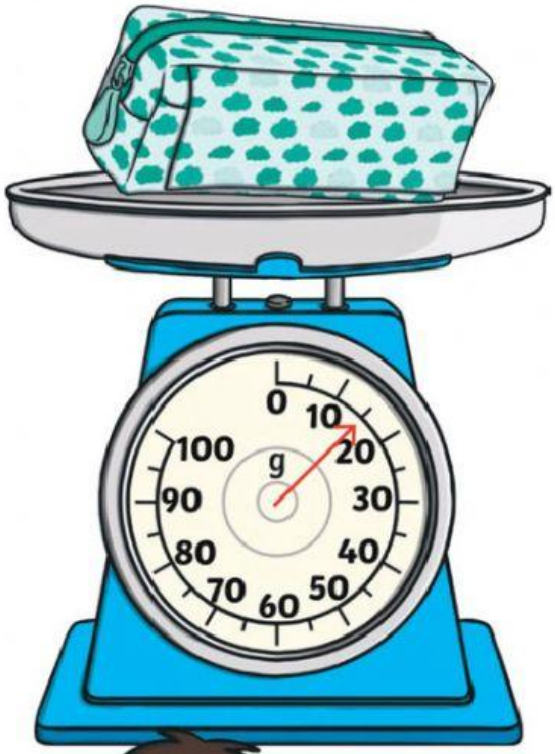

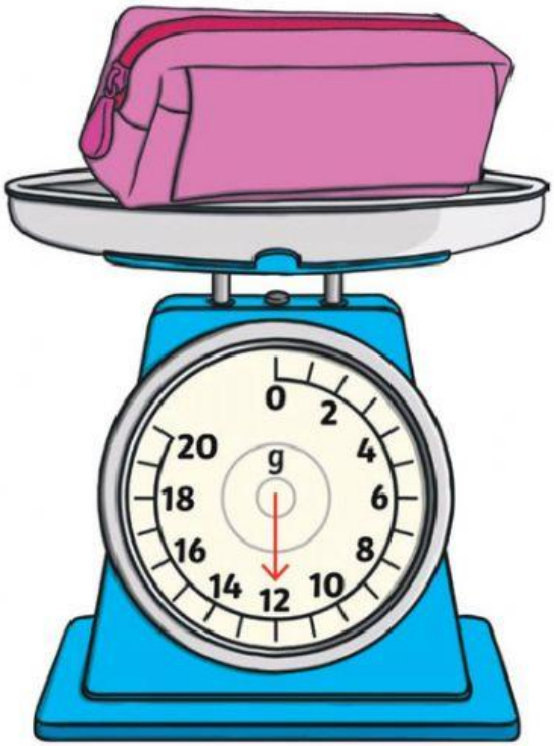

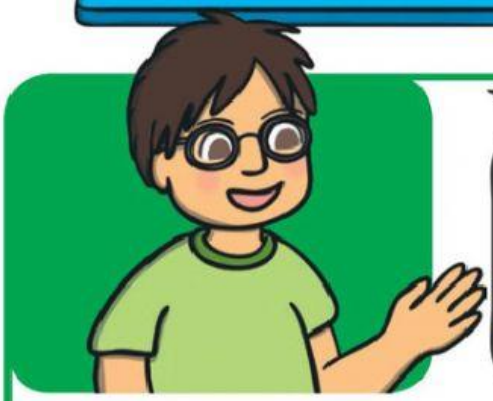

Adam is measuring the mass of two pencil cases.

The pink pencil case has a greater mass than the spotty pencil case.

Is he correct?

What is the difference in mass between the two pencil cases?

Click **FINISH** and send to **pang.lagrimas @gmail.com**

LIVEWORKSHEETS